Name: _____

Hopping Addition

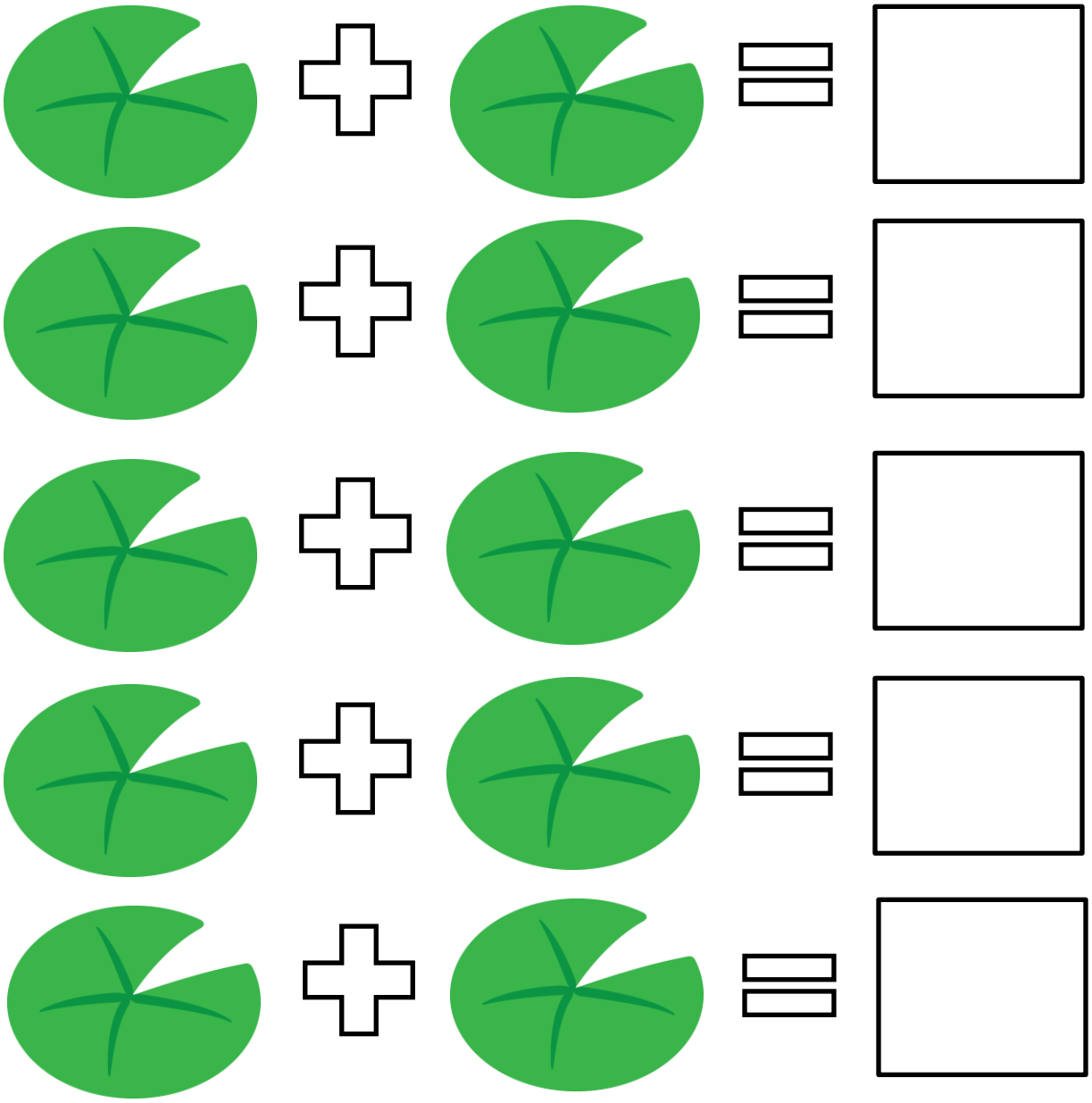

Directions: Roll two dice. Put a number on each lily pad to create an addition problem. Find the sum. When you have filled your lily pads, circle the largest sum.

Challenge: Create double digit numbers to practice addition with regrouping!