Name: _____ Sums to 5

Number Bond Practice

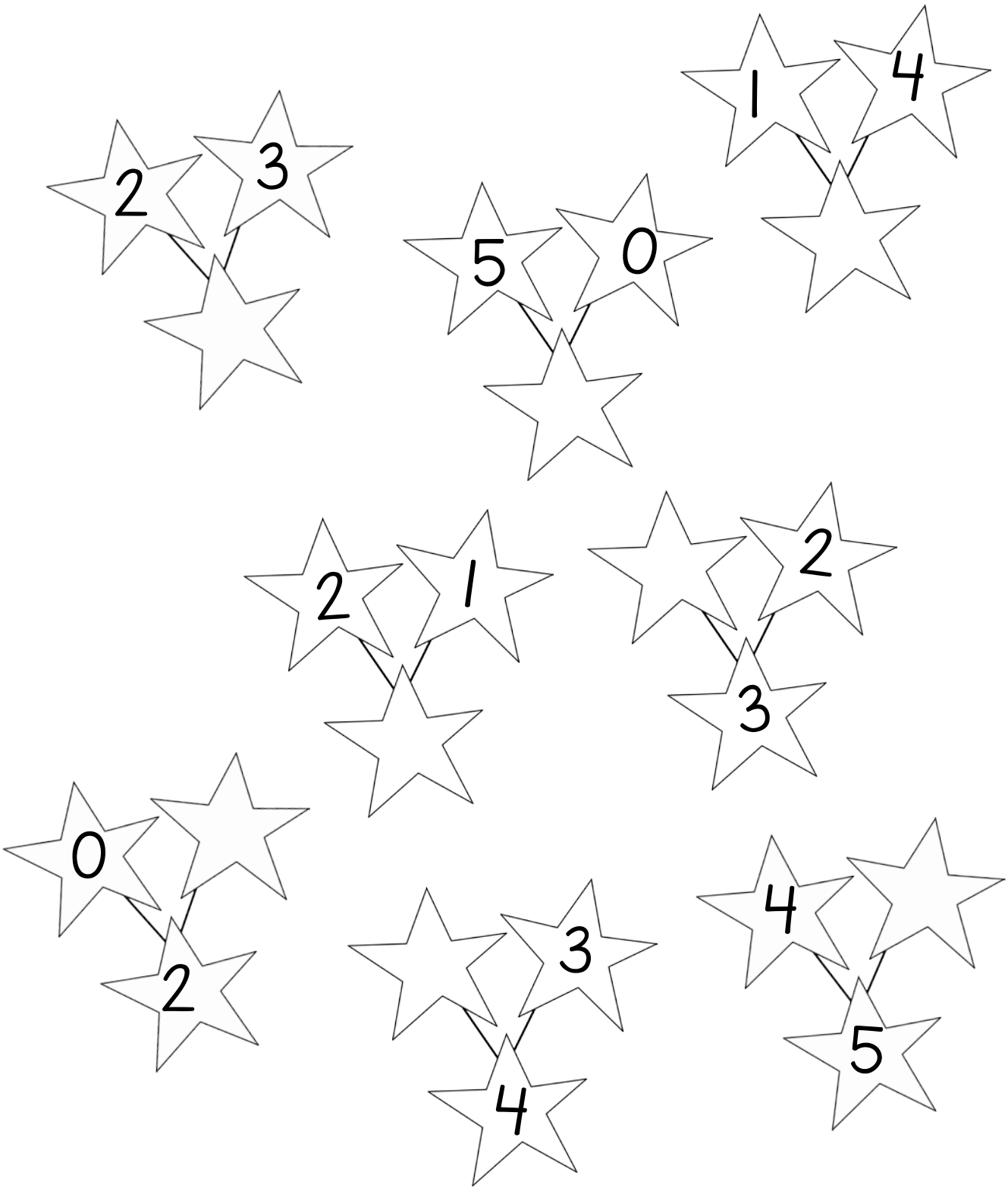

Directions: Fill in the missing numbers.

©www.thecurriculumcorner.com

Name: _____ Sums to 5

Number Bond Practice

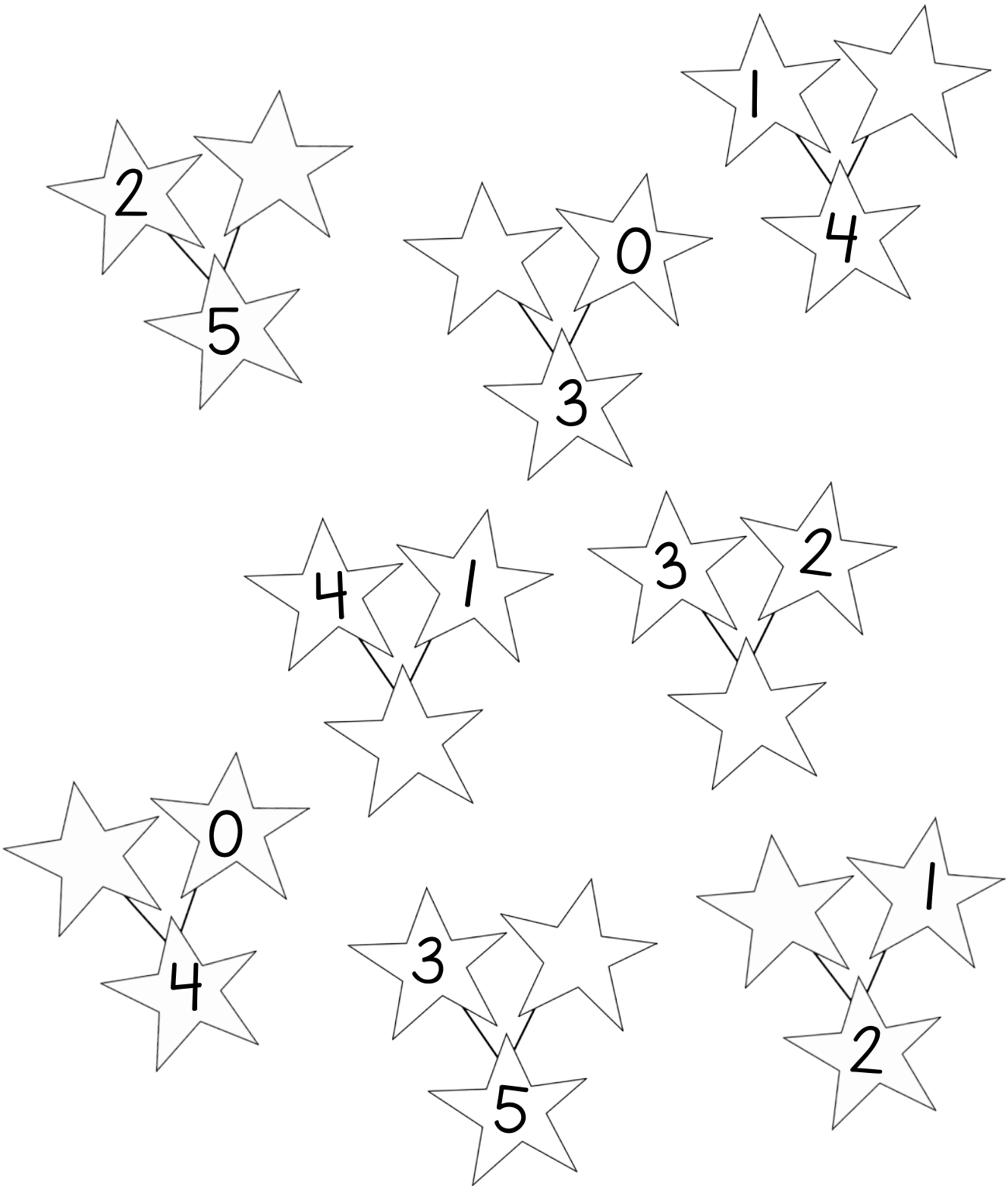

Directions: Fill in the missing numbers.

©www.thecurriculumcorner.com

Name: _____ Sums to 5

Number Bond Practice

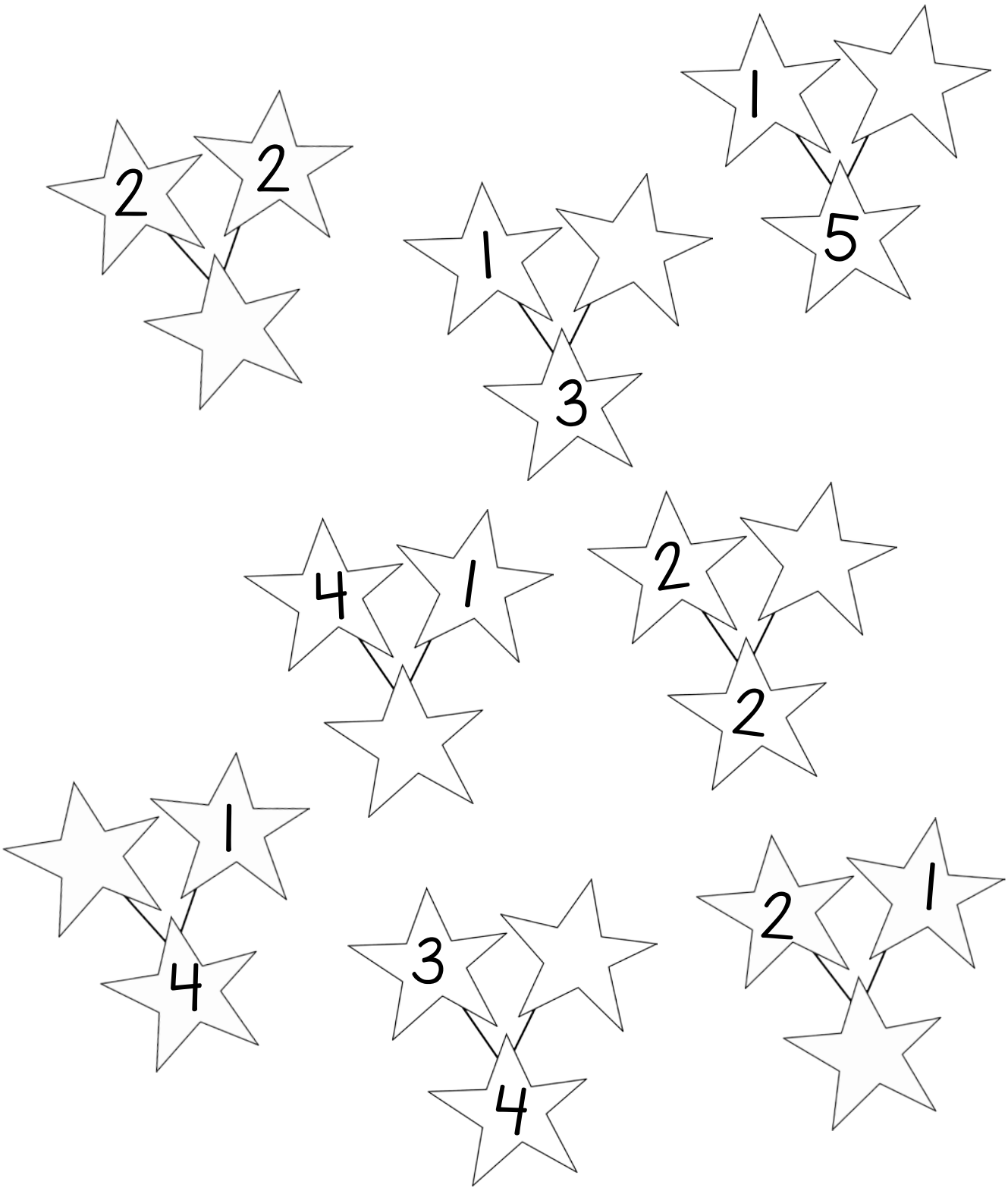

Directions: Fill in the missing numbers.

©www.thecurriculumcorner.com

Name: _____ Sums 5 to 10

Number Bond Practice

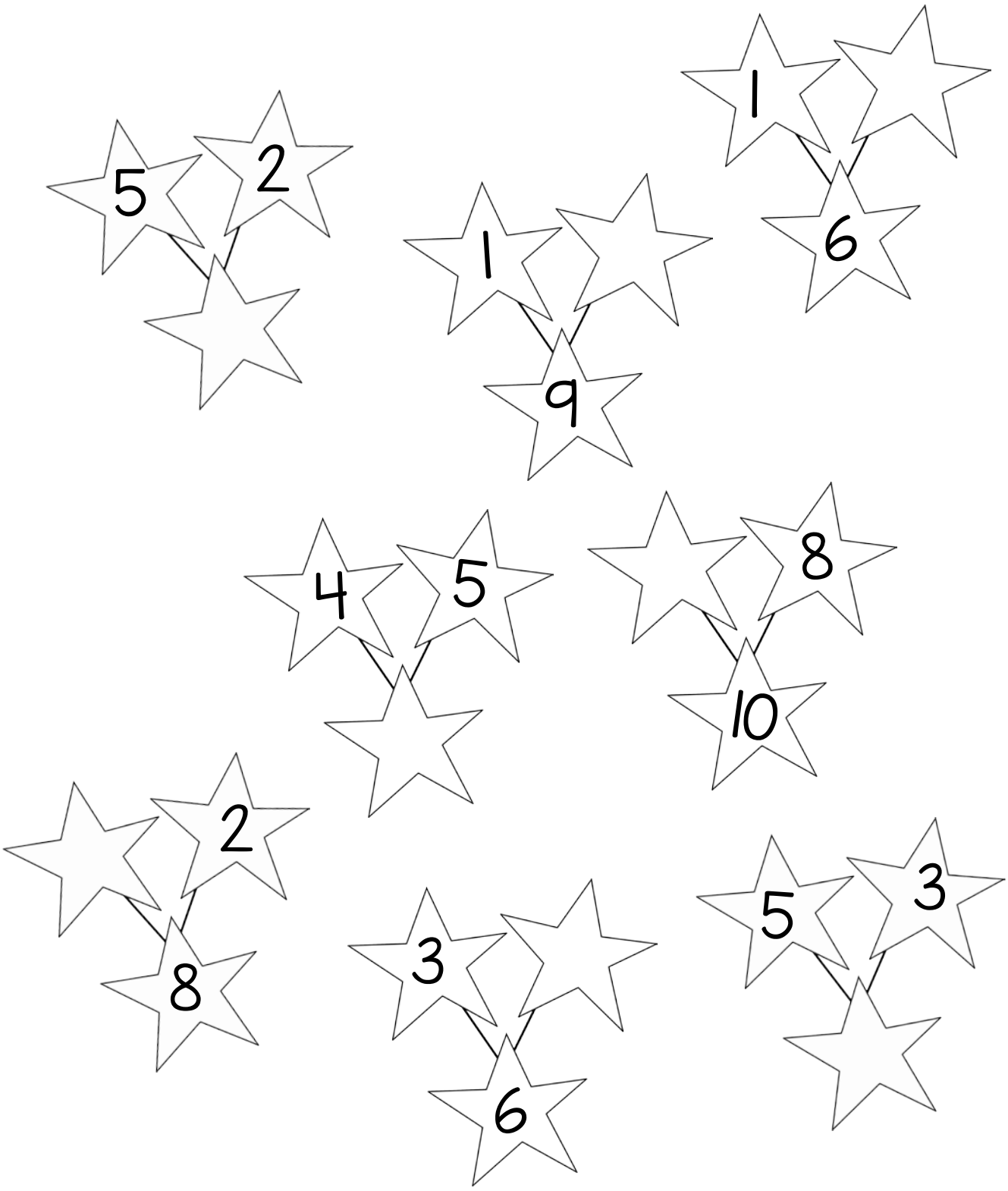

Directions: Fill in the missing numbers.

©www.thecurriculumcorner.com

Name: _____ Sums 5 to 10

Number Bond Practice

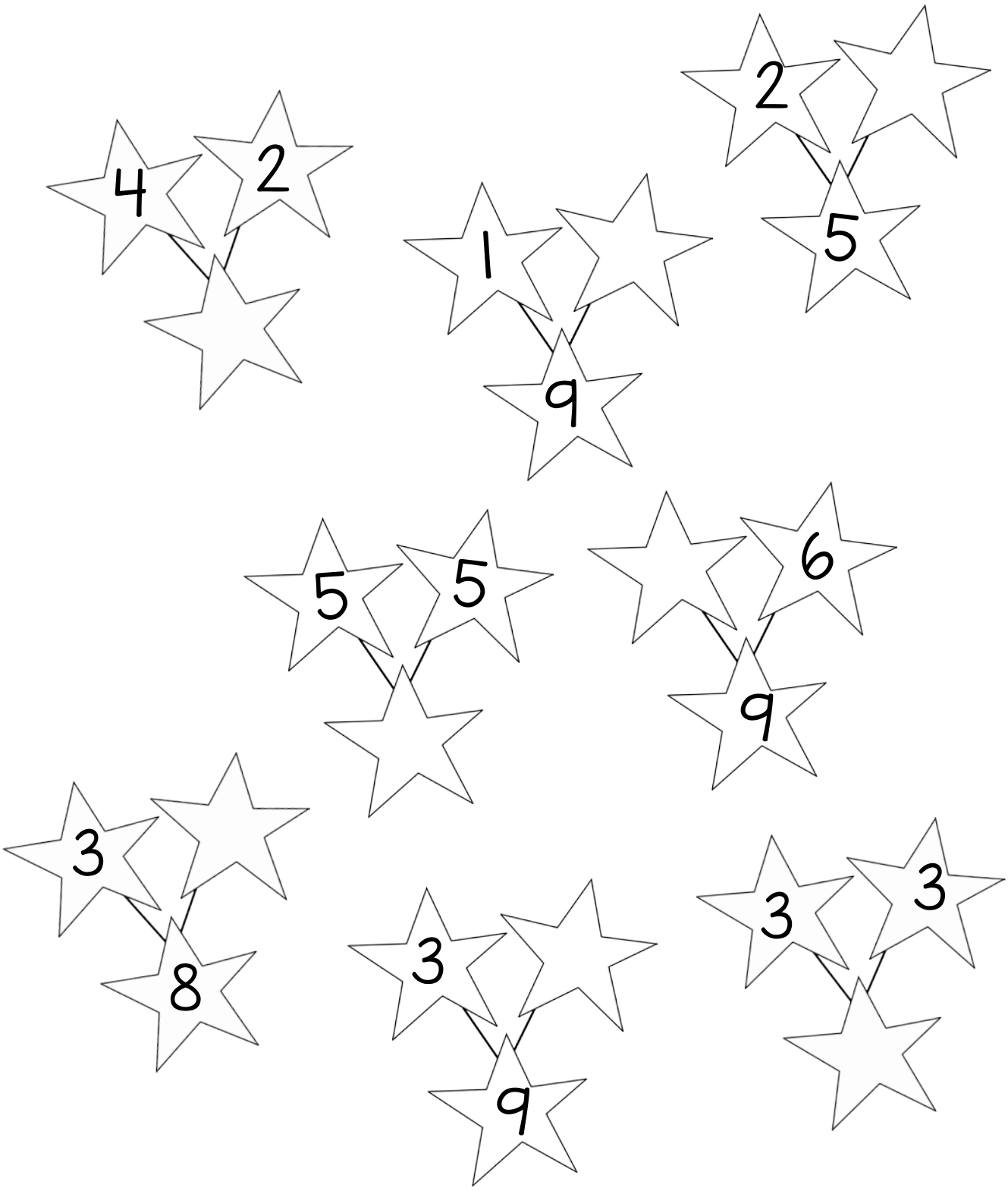

Directions: Fill in the missing numbers.

©www.thecurriculumcorner.com

Name: _____ Sums 5 to 10

Number Bond Practice

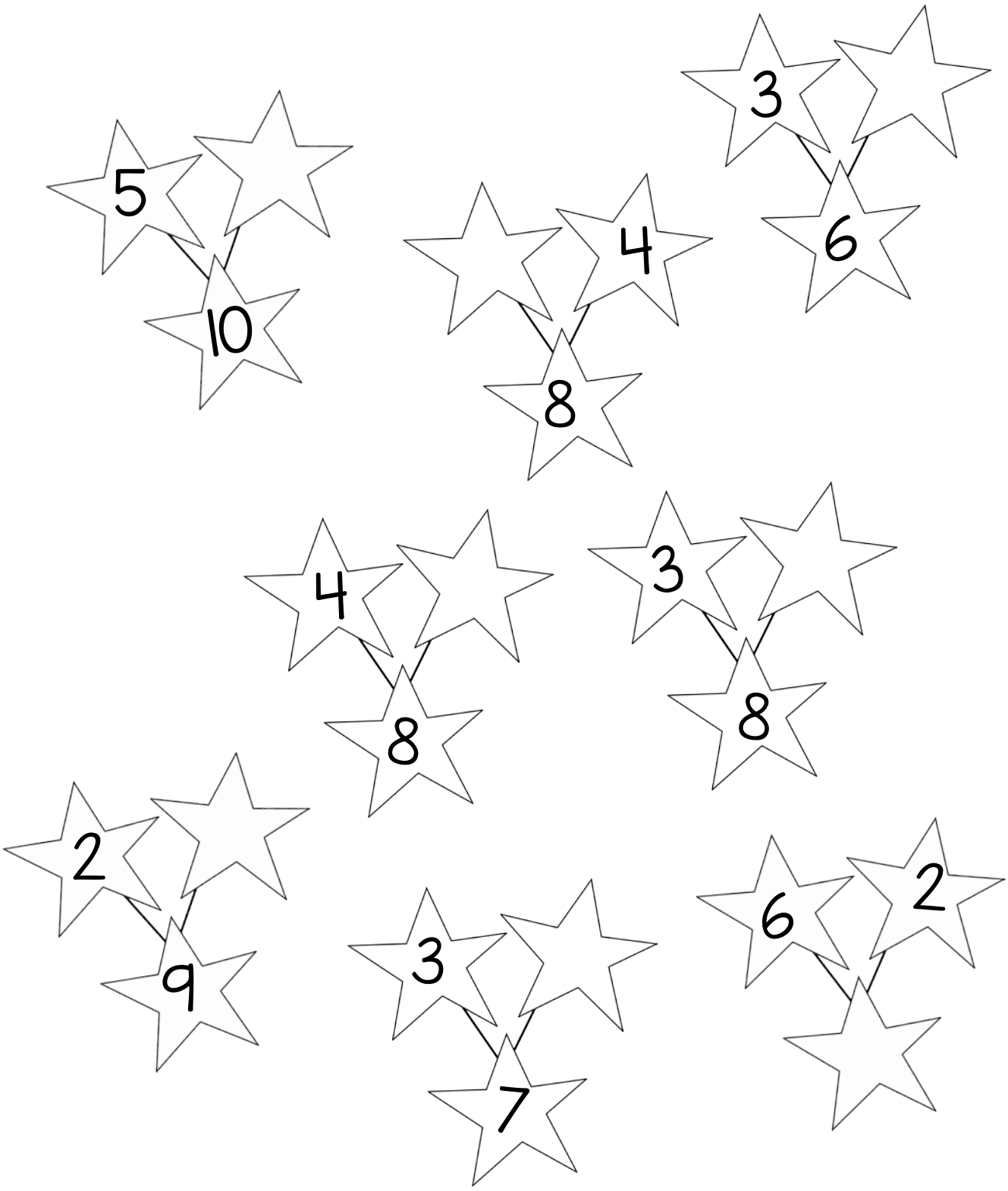

Directions: Fill in the missing numbers.

©www.thecurriculumcorner.com

Name: _____ Sums to 10

Number Bond Practice

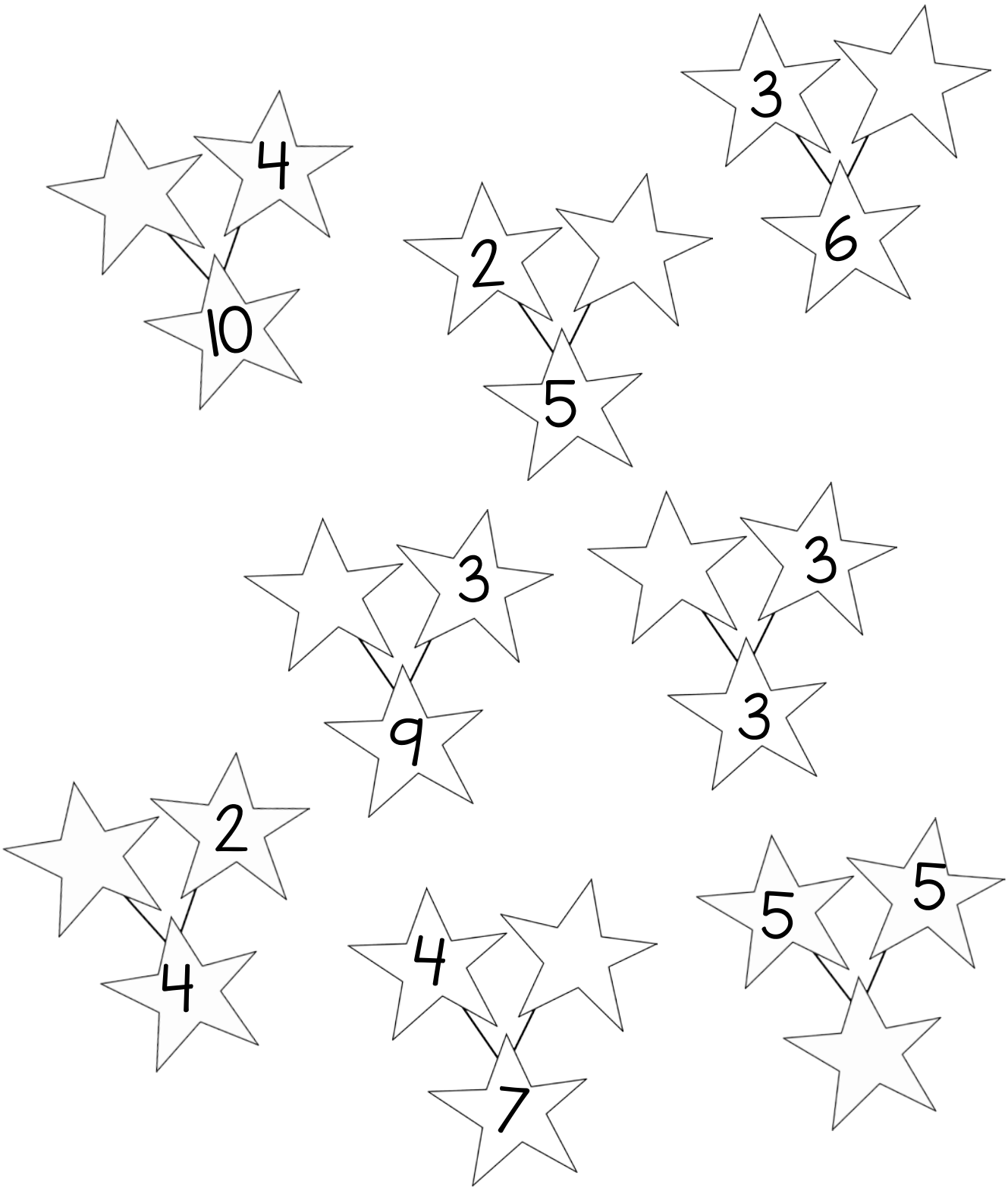

Directions: Fill in the missing numbers.

©www.thecurriculumcorner.com

Name: _____ Sums to 10

Number Bond Practice

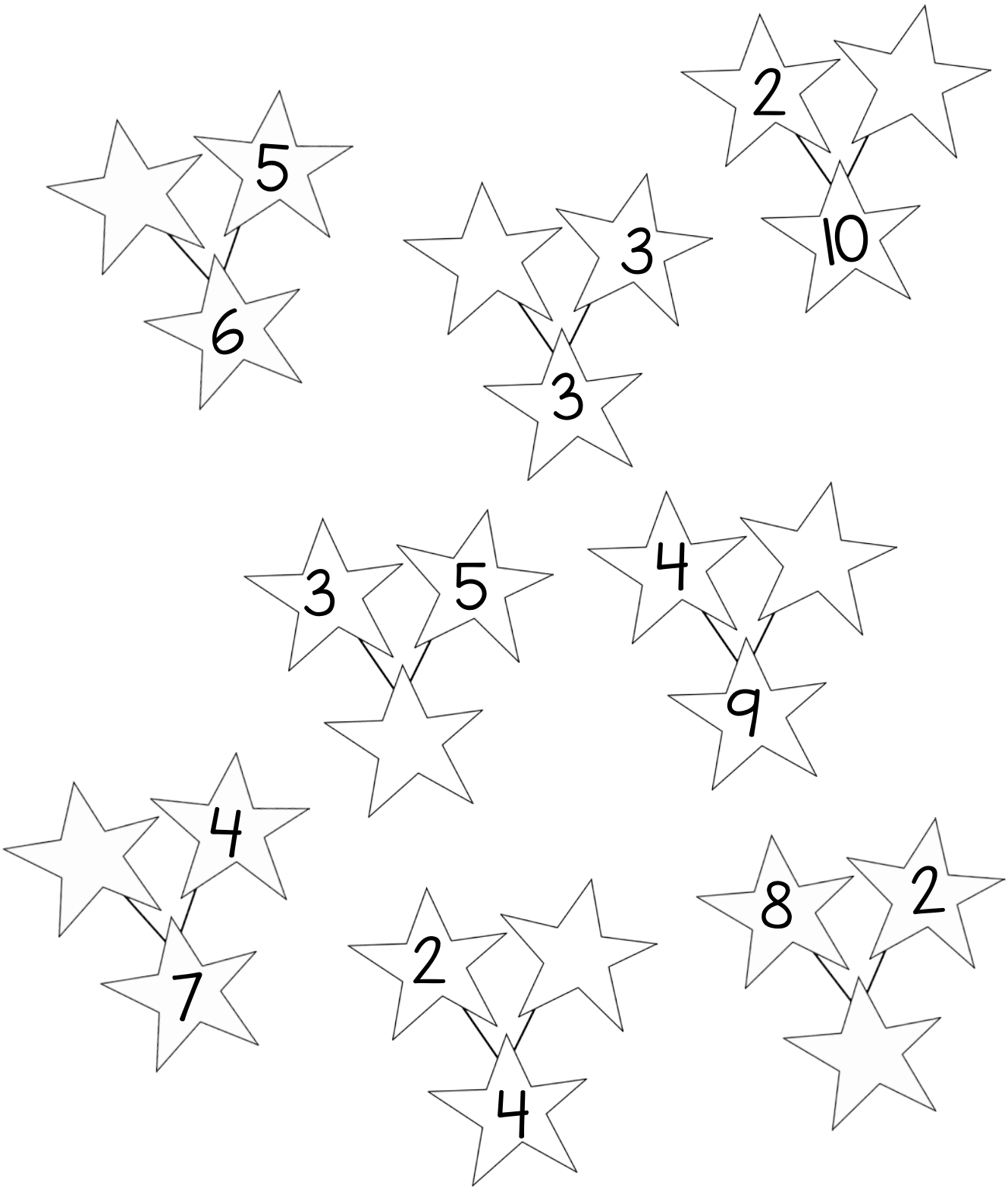

Directions: Fill in the missing numbers.

©www.thecurriculumcorner.com

Name: _____ Sums to 10

Number Bond Practice

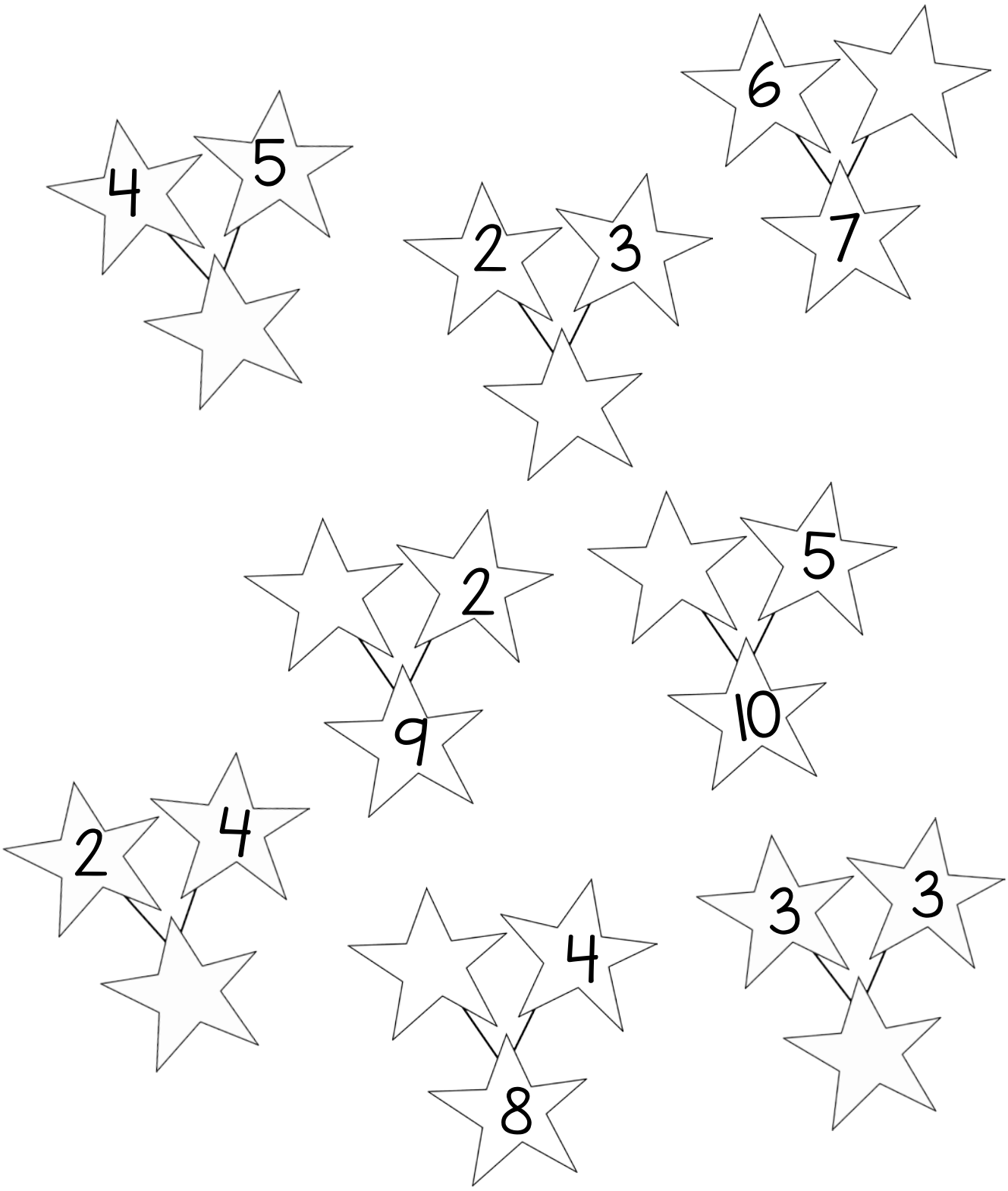

Directions: Fill in the missing numbers.

©www.thecurriculumcorner.com

Name: _____ Sums to 20

Number Bond Practice

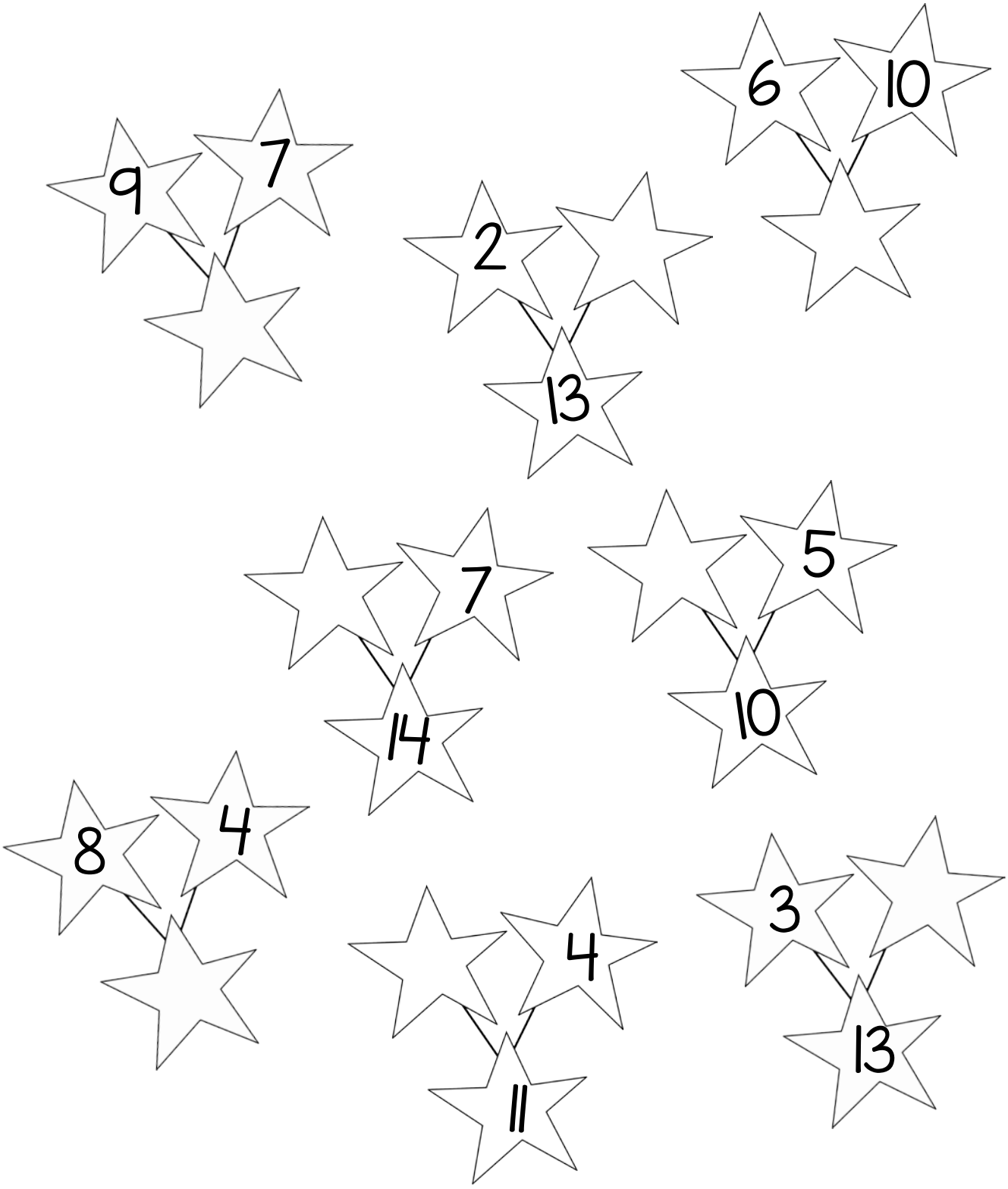

Directions: Fill in the missing numbers.

©www.thecurriculumcorner.com

Name: _____ Sums to 20

Number Bond Practice

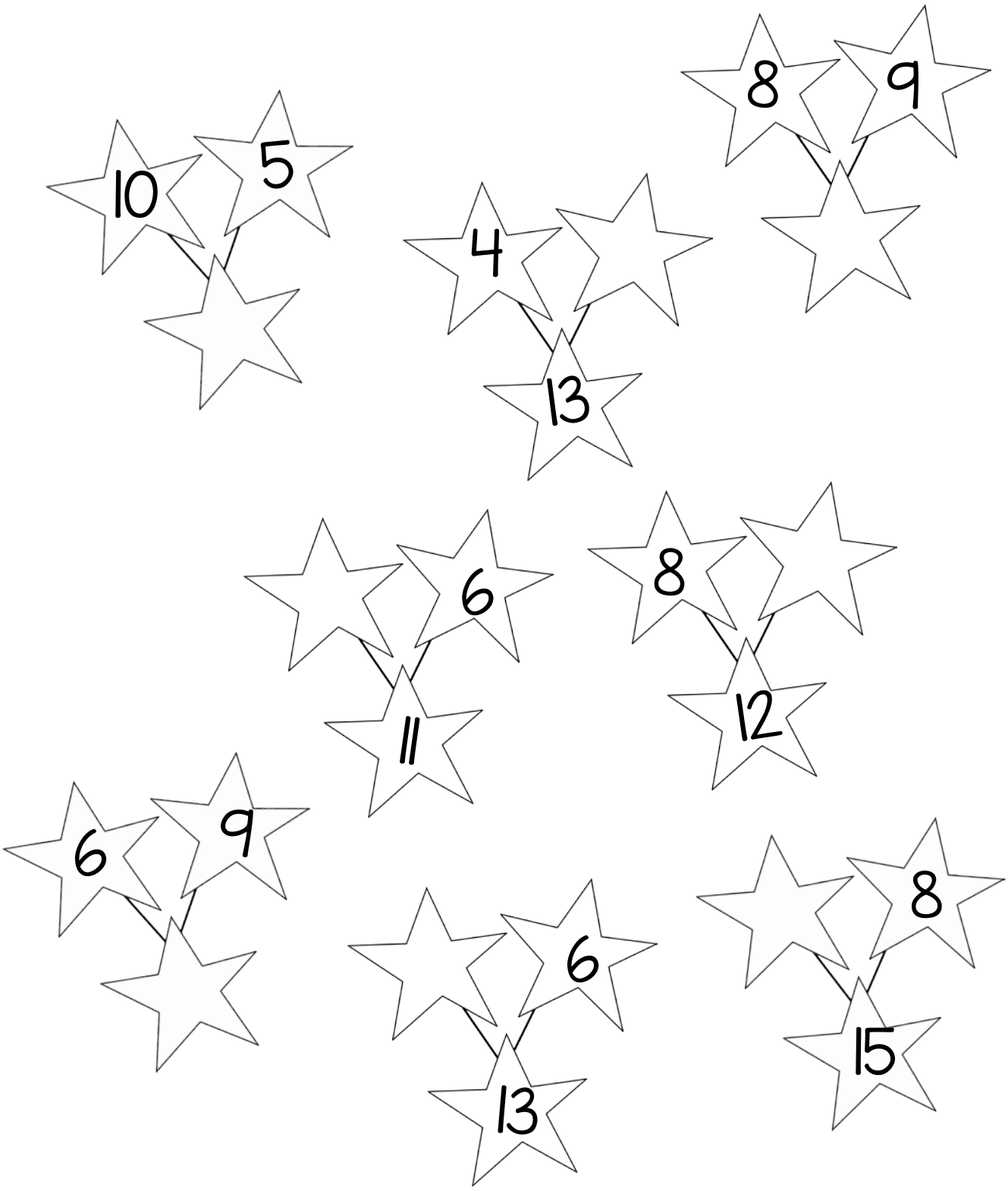

Directions: Fill in the missing numbers.

©www.thecurriculumcorner.com

Name: _____ Sums to 20

Number Bond Practice

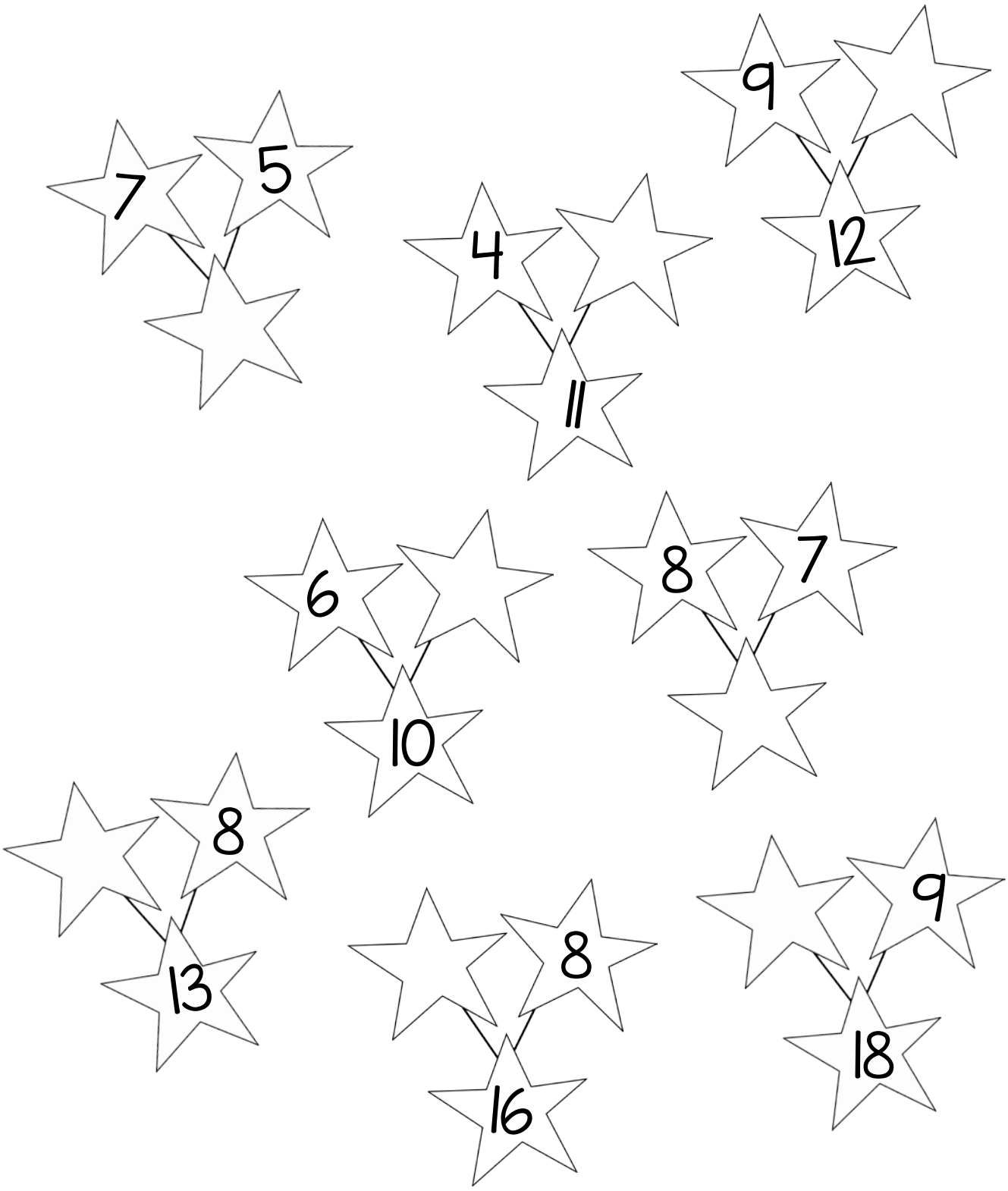

Directions: Fill in the missing numbers.

©www.thecurriculumcorner.com

Name: _____

Number Bond Practice

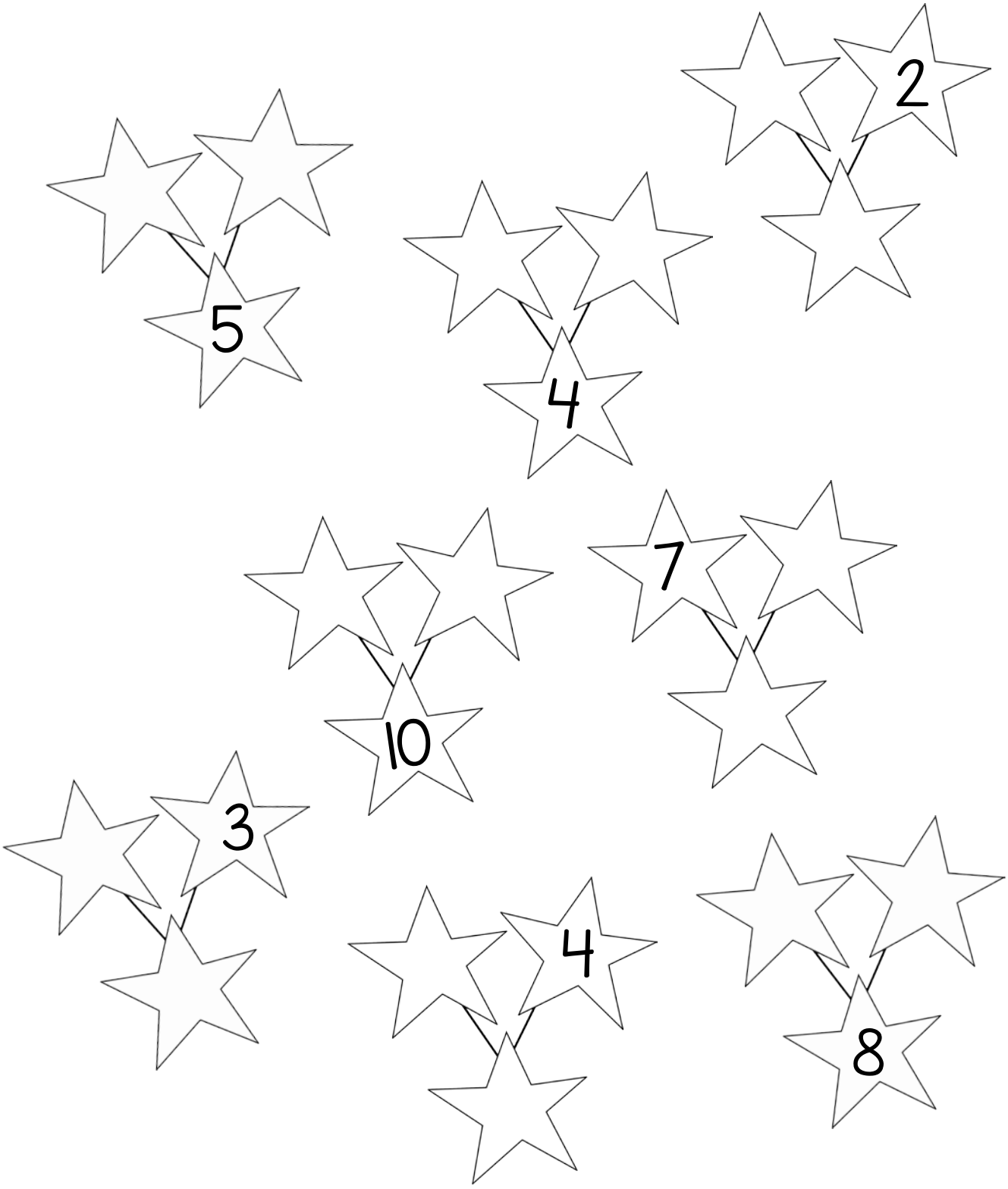

Directions: Choose two numbers that will make each number bond correct.

©www.thecurriculumcorner.com

Name: _____

Number Bond Practice

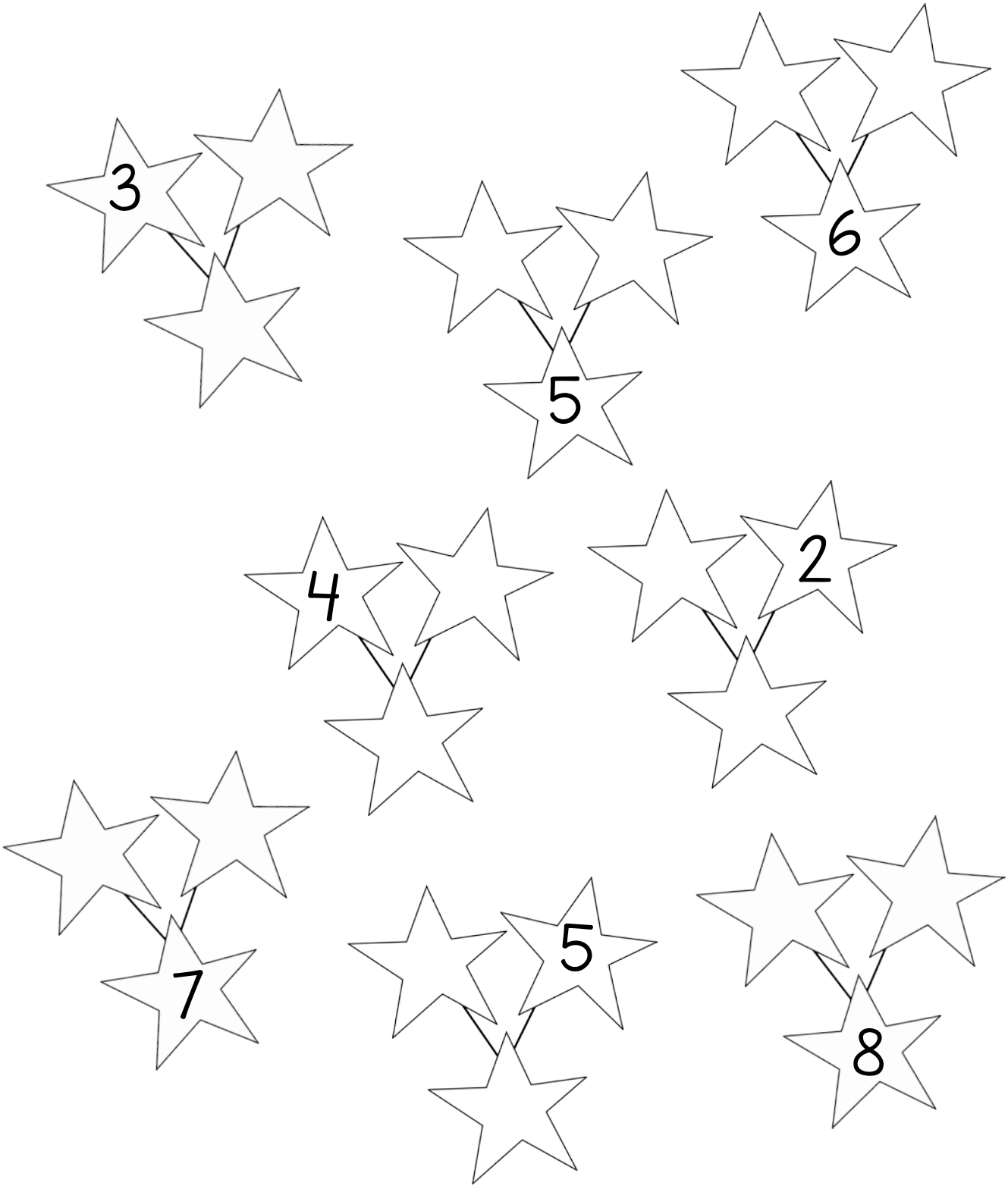

Directions: Choose two numbers that will make each number bond correct.

©www.thecurriculumcorner.com

Name: _____

Number Bond Practice

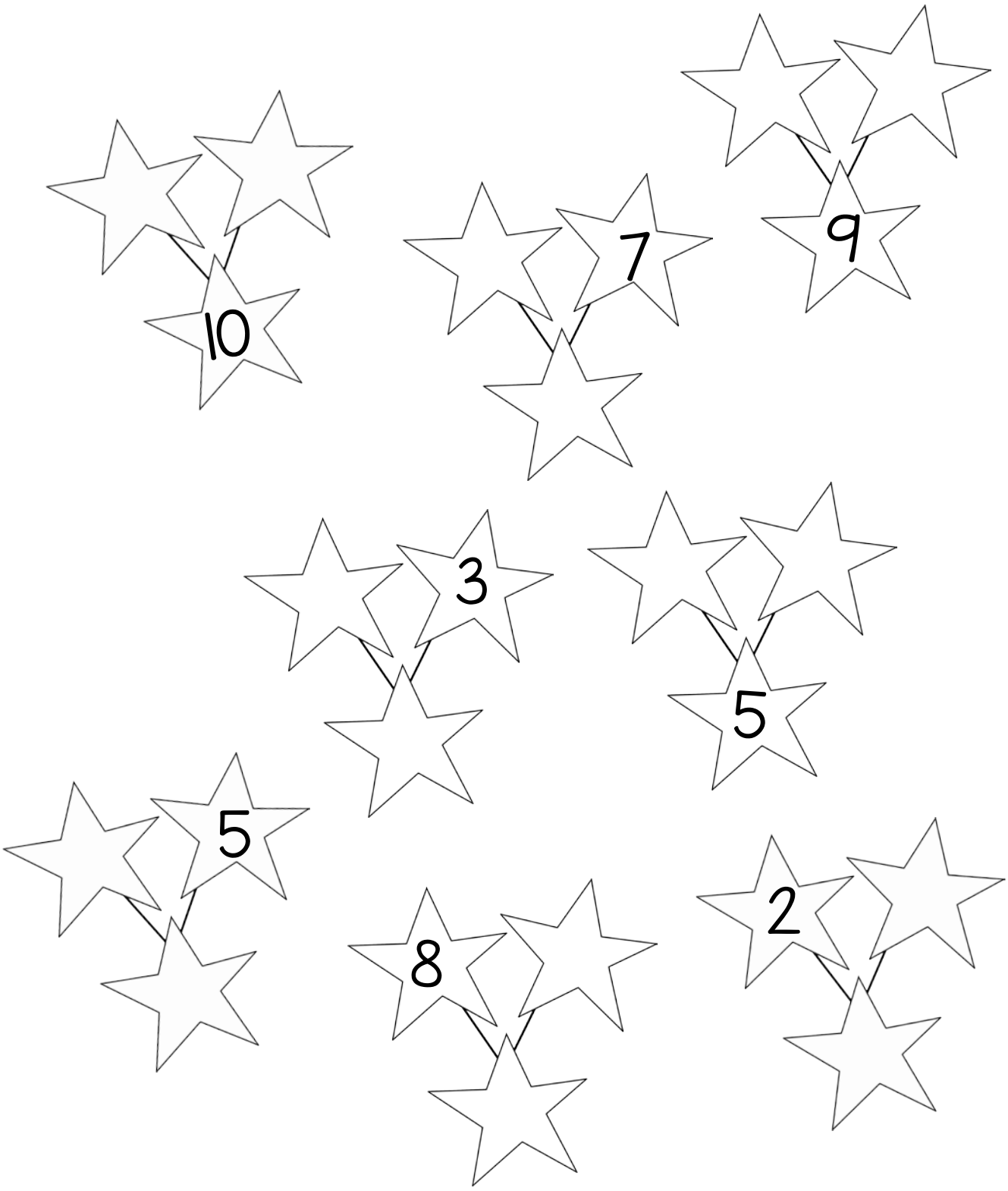

Directions: Choose two numbers that will make each number bond correct.

©www.thecurriculumcorner.com

Name: _____

Number Bond Practice

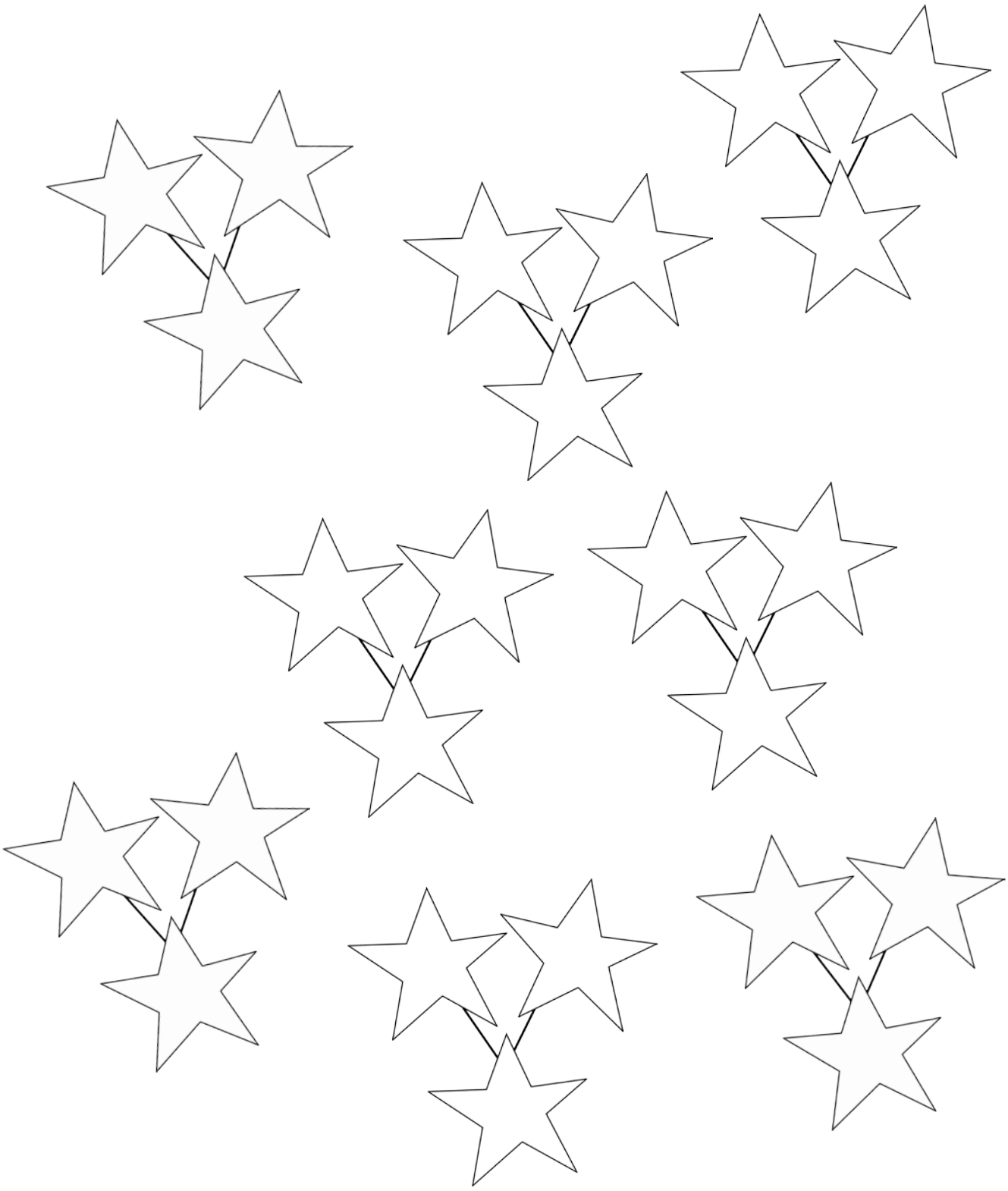

©www.thecurriculumcorner.com