Number Sense

Math Check

1st Grade

for pre and post assessment

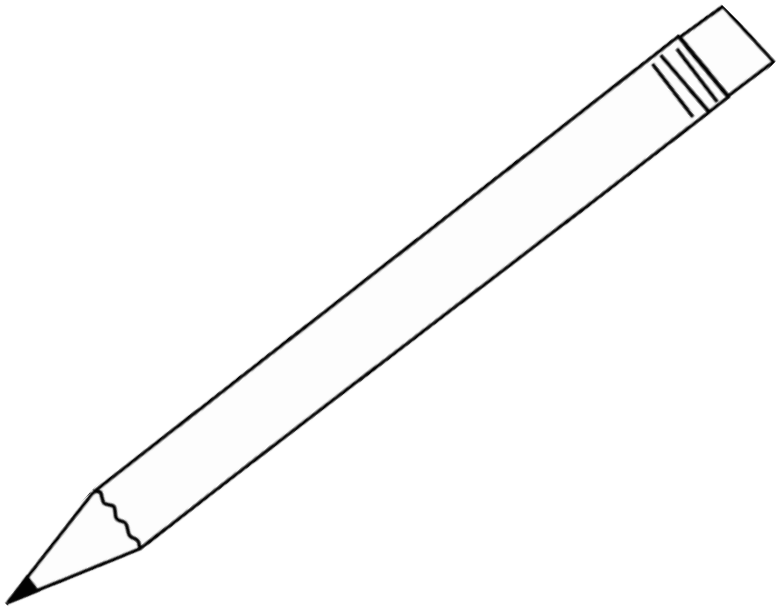

©www.thecurriculumcorner.com

Name: _____

1st Grade Number Sense

Count to 120 by ones, fives and tens. Read and write numbers.

Fill in the missing numbers.

1	2	3	4						

40	41	42			

10	20	30			

20	25	30			

©www.thecurriculumcorner.com

Count to 120 by ones, fives and tens. Read and write numbers.

Read the numbers.

number	Teacher
14	
53	
89	
117	

Count the stars.

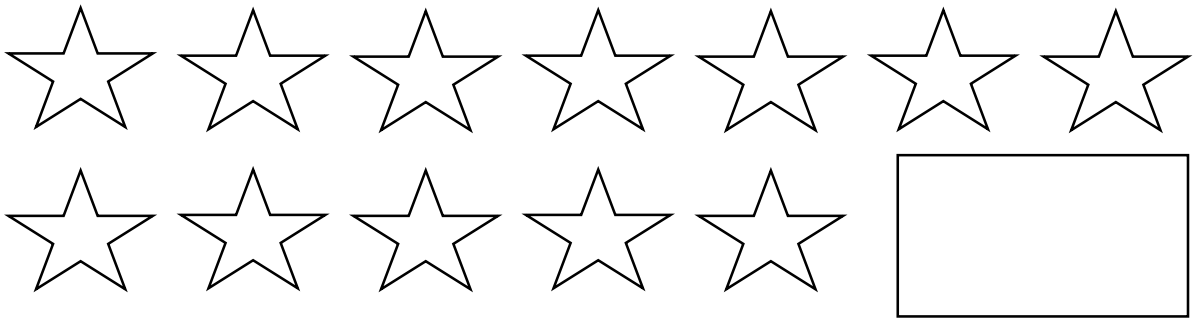

Count the moons.

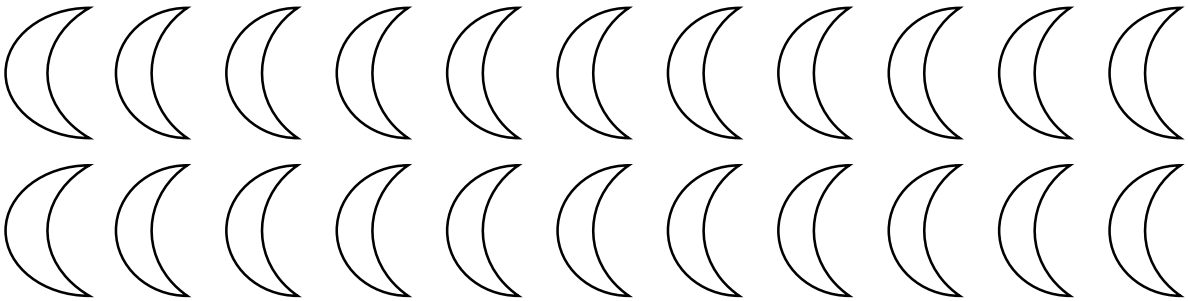

©www.thecurriculumcorner.com

Understand that 10 can be thought of as a group of ten ones.

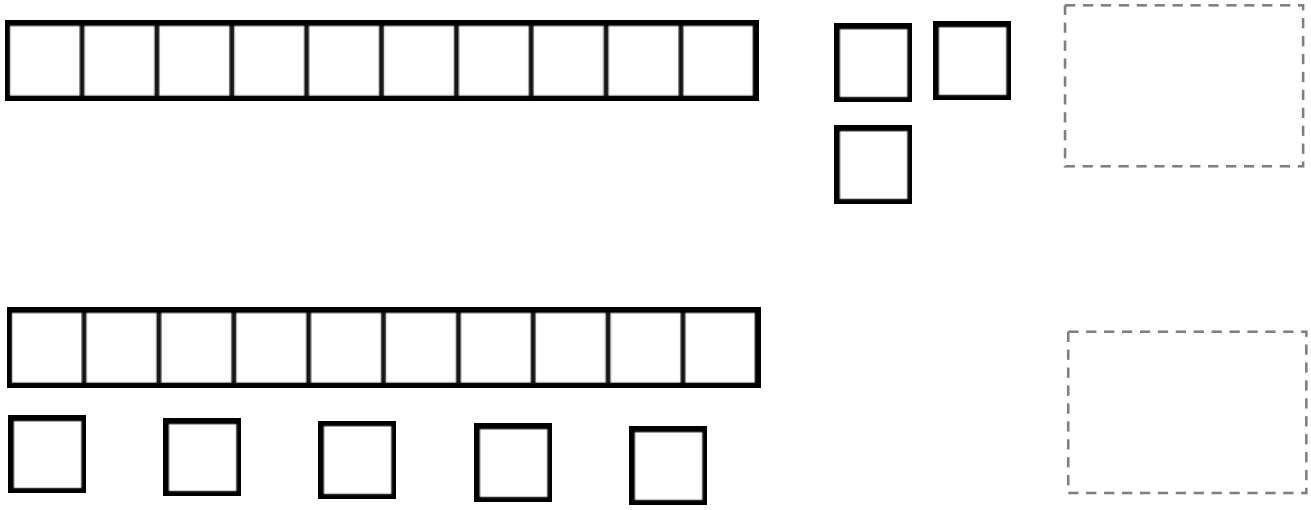

What number does the model show?

Draw a model to show 18 .

Draw a model to show 50 .

©www.thecurriculumcorner.com

Understand that 10 can be thought of as a group of ten ones.

How many tens and ones do you see?
Write the total number.

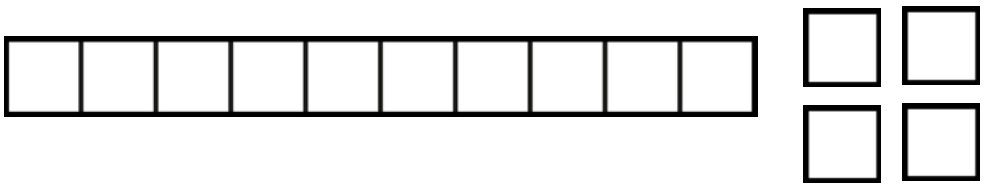

tens	ones	The number is:

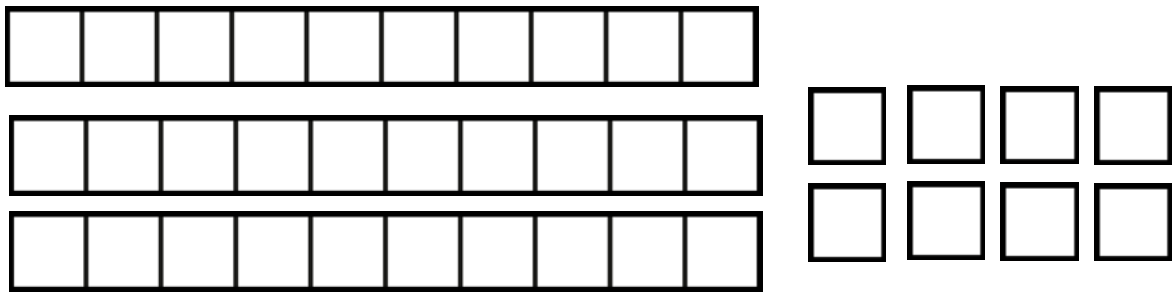

tens	ones	The number is:

©www.thecurriculumcorner.com

Match ordinal numbers with a set of up to 30 items.

Put an x on the 4th star.

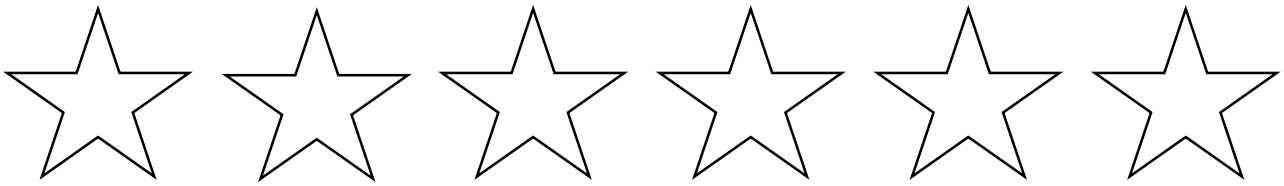

Put an x on the 6th circle.

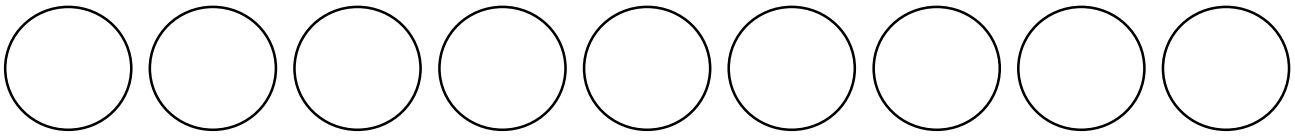

Use place value understanding to compare two two-digit numbers using >, < or =.

7 ____ 9

18 ____ 13

28 ____ 28

63 ____ 72

41 ____ 38

©www.thecurriculumcorner.com

Mentally find 10 or 10 less of a two-digit number.

Write the number that is ten more and ten less for each.

The number is: 26

ten more	ten less

The number is: 48

ten more	ten less

The number is: 61

ten more	ten less

©www.thecurriculumcorner.com

Answer Key

1st Grade Number Sense

Count to 120 by ones, fives and tens. Read and write numbers.

Fill in the missing numbers.

1	2	3	4	5	6	7	8	9	10

40	41	42	43	44	45

10	20	30	40	50	60

20	25	30	35	40	45

©www.thecurriculumcorner.com

Answer Key

Count to 120 by ones, fives and tens. Read and write numbers.

Read the numbers.

number	teacher
14	
53	
89	
117	

Count the stars.

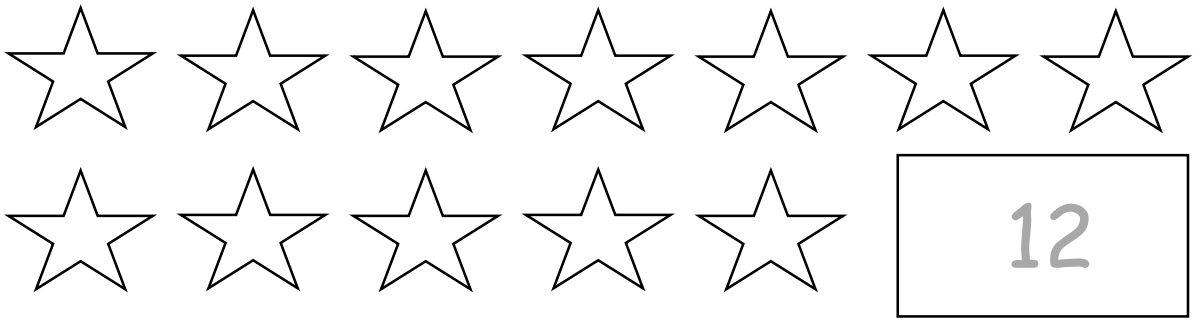

Count the moons.

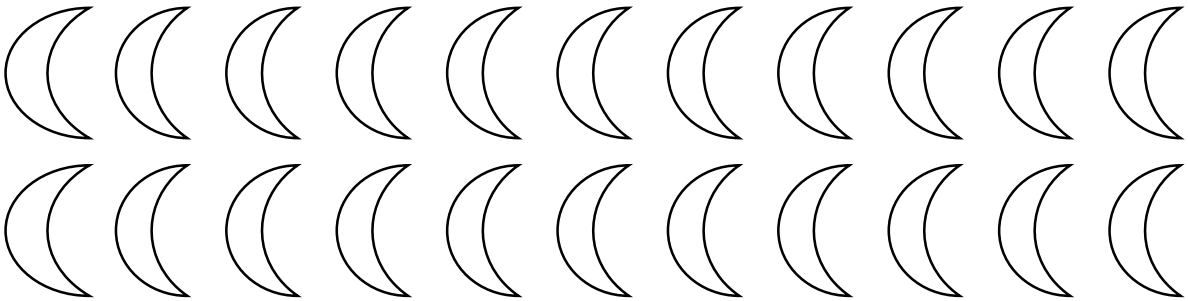

©www.thecurriculumcorner.com

22

Answer Key

Understand that 10 can be thought of as a group of ten ones.

What number does the model show?

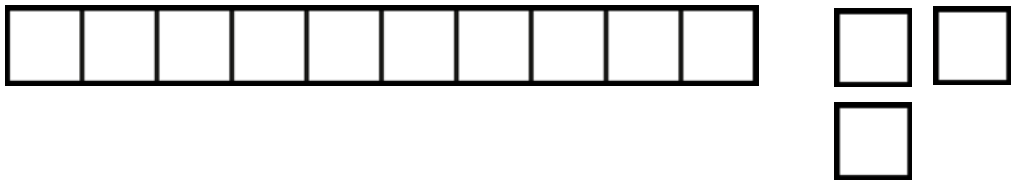

13

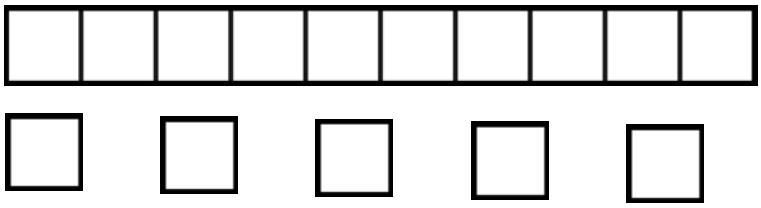

15

Draw a model to show 18 .

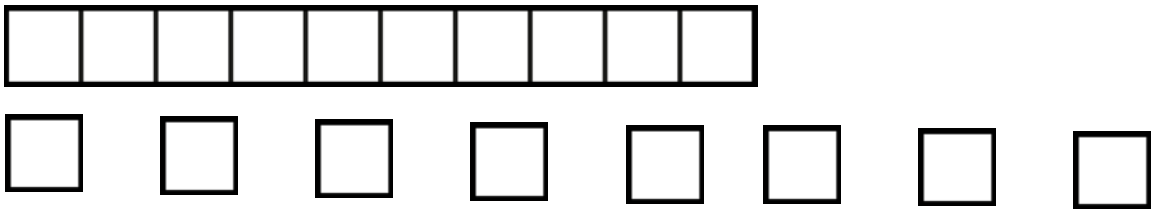

Draw a model to show 50 .

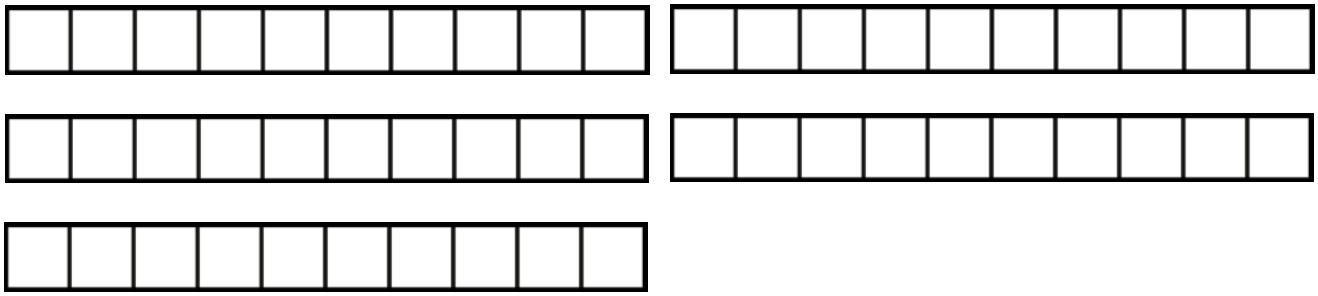

©www.thecurriculumcorner.com

Answer Key

Understand that 10 can be thought of as a group of ten ones.

How many tens and ones do you see?
Write the total number.

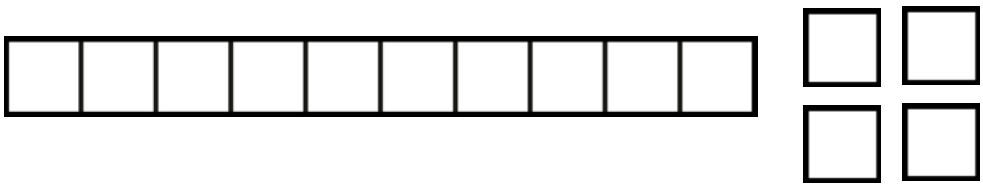

tens	ones	The number is:
1	4	14

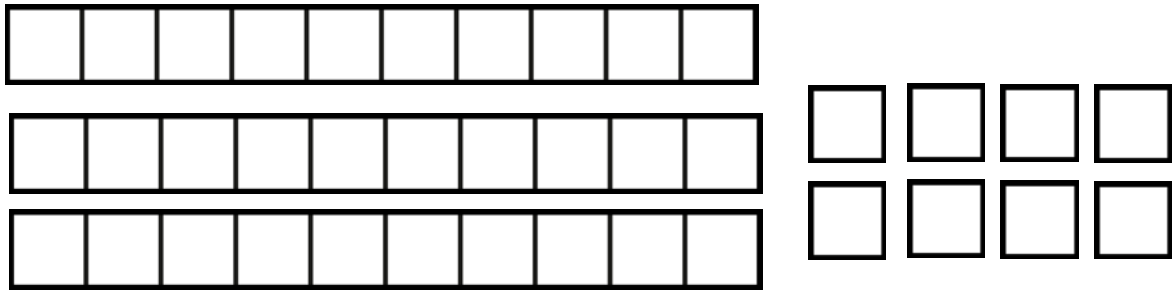

tens	ones	The number is:
3	8	38

©www.thecurriculumcorner.com

Answer Key

Match ordinal numbers with a set of up to 30 items.

Put an x on the 4th star.

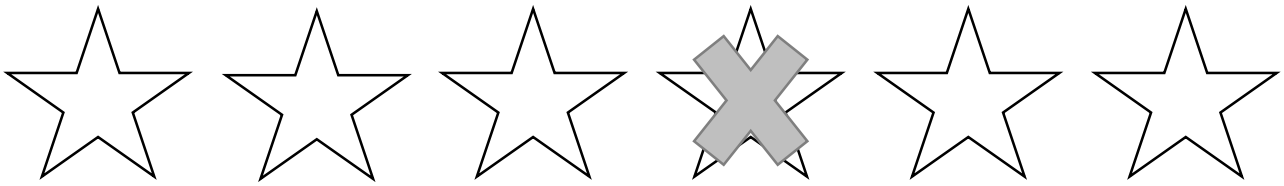

Put an x on the 6th circle.

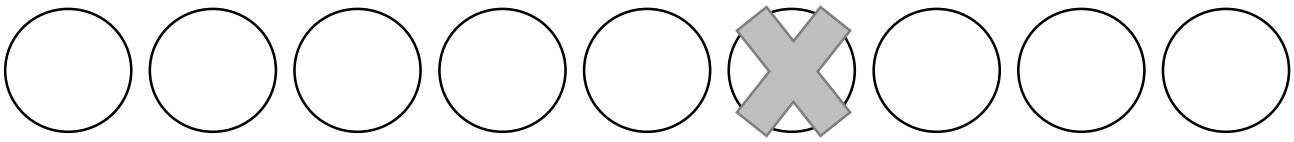

Use place value understanding to compare two two-digit numbers using >, < or =.

7 <u><</u> 9

18 <u>></u> 13

28 <u>=</u> 28

63 <u><</u> 72

41 <u>></u> 38

©www.thecurriculumcorner.com

Answer Key

Mentally find 10 or 10 less of a two-digit number.

Write the number that is ten more and ten less for each.

The number is: 26

ten more	ten less
36	16

The number is: 48

ten more	ten less
58	38

The number is: 61

ten more	ten less
71	51

©www.thecurriculumcorner.com