Gingerbread Stories in the classroom

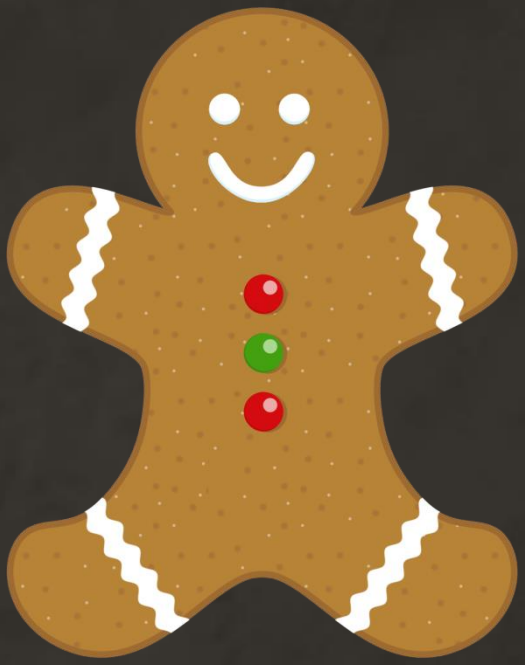

FREE from
The Curriculum Corner

Name: _____

Gingerbread Story Map

Book Title: _____

Author: _____

Directions: Use pictures and words to show the parts of the story.

The main character is:

The setting of the story is:

The problem is:

The solution is:

Name: _____

Gingerbread Story Map

Book Title: _____

Author: _____

Directions: Use pictures and words to show the parts of the story.

The main character is:

The setting of the story is:

The problem is:

The solution is:

oven	chase	baked	wolf	house
tricked	jumped	fox	fast	river

Name: _____

Visualizing the main character.

Book Title: _____

Author: _____

Here is a picture of what I see when I close my eyes:

Write about your picture. List as many details as you can to tell about your gingerbread character.

1. _____

2. _____

3. _____

Compare & Contrast Gingerbread Characters

Book Title 1: _____

Book Title 2: _____

Name: _____

www.thecurriculumcorner.com

Name: _____

Two Gingerbread Characters

Book Title 1: _____

Book Title 2: _____

Draw a picture to show the main character in each story.

Gingerbread #1	Gingerbread #2

These characters are similar because:

These characters are different because:

Name: _____

Gingerbread Character Traits

Book Title: _____

Author: _____

Main Character: _____

In the middle, draw a picture of the gingerbread character from the story.
In each circle, share a character trait that describes the character.

Name: _____

Book Title	Who makes the gingerbread boy?	The eyes are...	The mouth is...	The buttons are...	Who ate the gingerbread boy or girl?

Name: _____

Book Title					

Name: _____

The True Story of The Gingerbread Man

Planning Organizer

What really happened to the gingerbread man? Did the fox really eat him? Tell the fox's version of the story!

The main characters are:

The setting is:

The problem & solution are:

Name: _____

The True Story of The Gingerbread Man

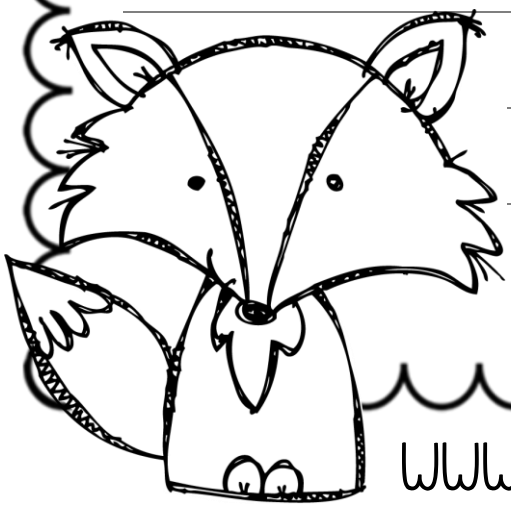

Here's the true story of the gingerbread man. Everyone blames me for eating him but here is the real story...

Name: _____

The True Story of The Gingerbread Man

Here's the true story of the gingerbread man. Everyone blames me for eating him but here is the real story...

throw

hog

lady

pursue

quick

consume

tiny

capture

www.thecurriculumcorner.com

pig

small

catch

fast

toss

woman

chase

eat

www.thecurriculumcorner.com

Name: _____

Write the matching synonym in the box. Draw a picture to show the meaning.

throw hog lady pursue
quick consume tiny capture

pig	small
catch	fast
toss	woman
chase	eat

Name: _____

Words for My Writing

Name: _____

What words can you make?

g i n g e r b r e a d

Name: _____

What words can you make?

g i n g e r b r e a d

Name: _____

With a partner, take turns rolling a die.
Draw the part for the number you roll.
The first one to finish their gingerbread man is the winner. You do not get to roll again if you roll the same part twice.

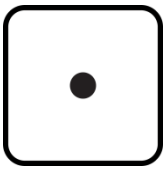

Draw the gingerbread man's body.

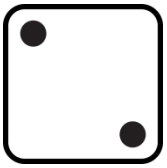

Draw the gingerbread man's head.

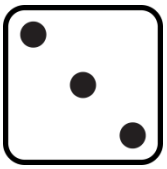

Draw a face on the gingerbread man.

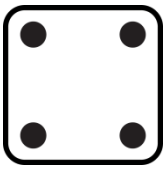

Draw one arm on the gingerbread man.

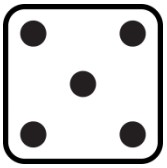

Draw one leg on the gingerbread man.

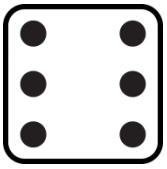

Draw one button on the gingerbread man.

Your gingerbread man should have one body, one head, one face, two arms, two legs and three buttons.

Name: _____

With a partner, take turns rolling a die.
Draw the part for the number you roll.
The first one to finish their gingerbread man is the winner. You do not get to roll again if you roll the same part twice.

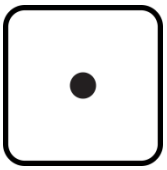

body

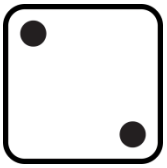

head

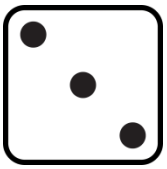

face

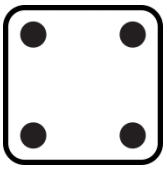

one arm

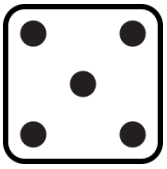

one leg

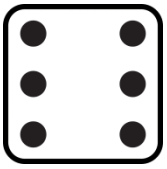

one button

Your gingerbread man should have one body, one head, one face, two arms, two legs and three buttons.

Name: _____

Gingerbread Math #1

Use pictures, numbers and words to solve the problems below.

Seven gingerbread boys ran down the street. 3 ran after them. How many boys were running down the street?	
One gingerbread man has 3 buttons. The other has 4 buttons. How many buttons do they have altogether?	
There were 6 gingerbread men. How many eyes did they have altogether?	

Name: _____

Gingerbread Math #2

Use pictures, numbers and words to solve the problems below.

My mom decorated 7 gingerbread men. I also decorated 7 gingerbread men. How many did we decorate altogether?	
There were 8 gingerbread men. How many arms did they have altogether?	
My gingerbread man ran 9 steps. My sister's gingerbread man ran 4 steps. How many more steps did my gingerbread man run?	

Name: _____

Gingerbread Math #3

Use pictures, numbers and words to solve the problems below.

Tyrice made a plate of gingerbread cookies that had 12 legs total. Marin made a plate that had 15 buttons total. (Each gingerbread man has 3 buttons.) Riley's plate had 6 heads. How many gingerbread men were there altogether?	
It took Logan 13 minutes to make one tray of 6 gingerbread cookies. How long did it take him to make 48 gingerbread cookies?	

Name: _____

Gingerbread Cookie Graphing

Directions: Don't eat your cookie! Listen carefully to your teacher's directions.

1. What part of your gingerbread man did you eat first? ☐
2. In our class, what part of the gingerbread man was eaten first most often? ☐
3. In our class, what part of the gingerbread man was eaten first the least often? ☐
4. How many students ate the head first? ☐
5. How many students ate the right arm first? ☐
6. How many students ate the left arm first? ☐
7. How many students ate the right leg first? ☐
8. How many students ate the left leg first? ☐

Name: _____

Title: _____

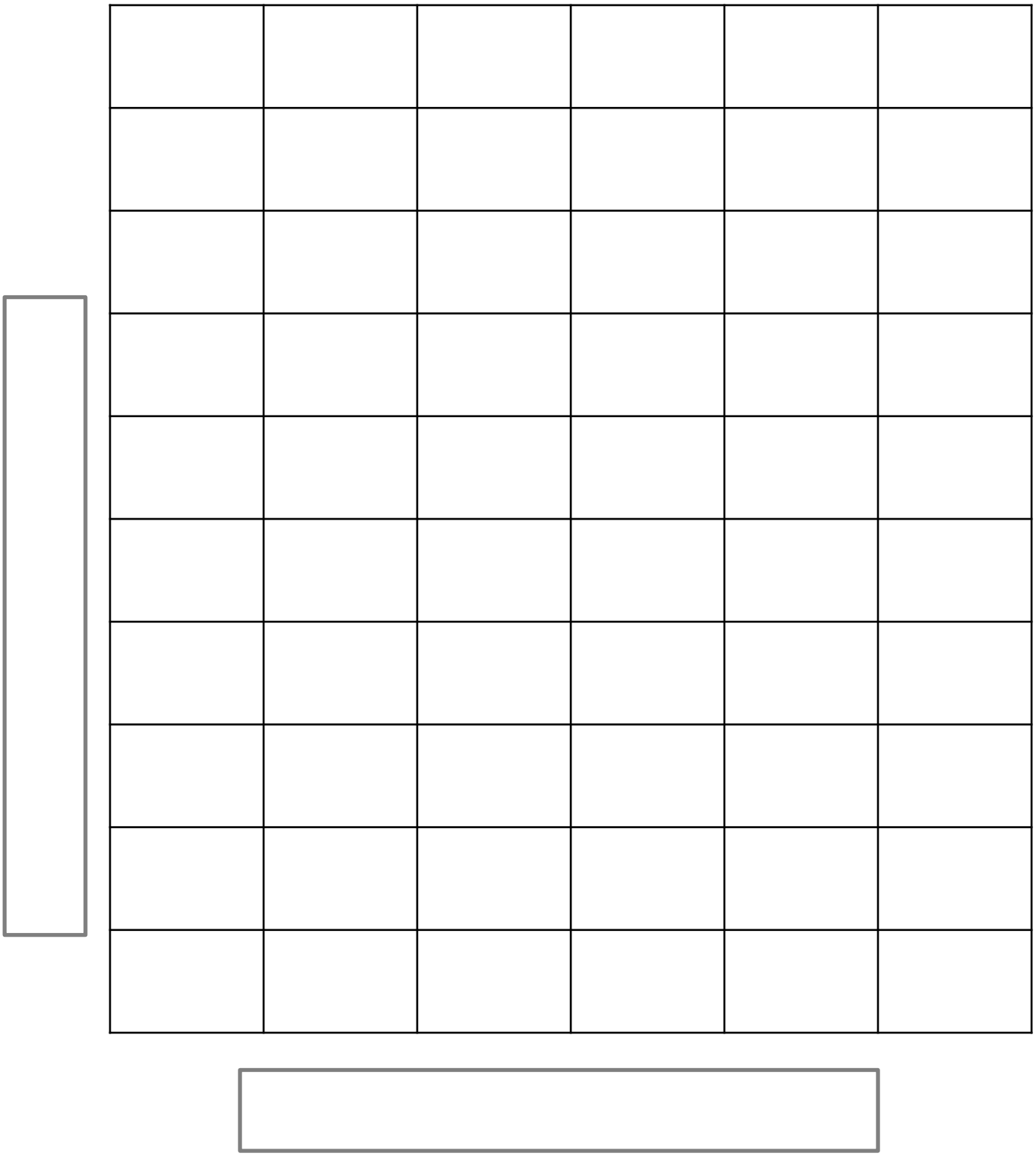

Author: _____

This book is dedicated to: _____

About the Author

Name: _____

Title: _____