Name: _____

# Build Your Clock

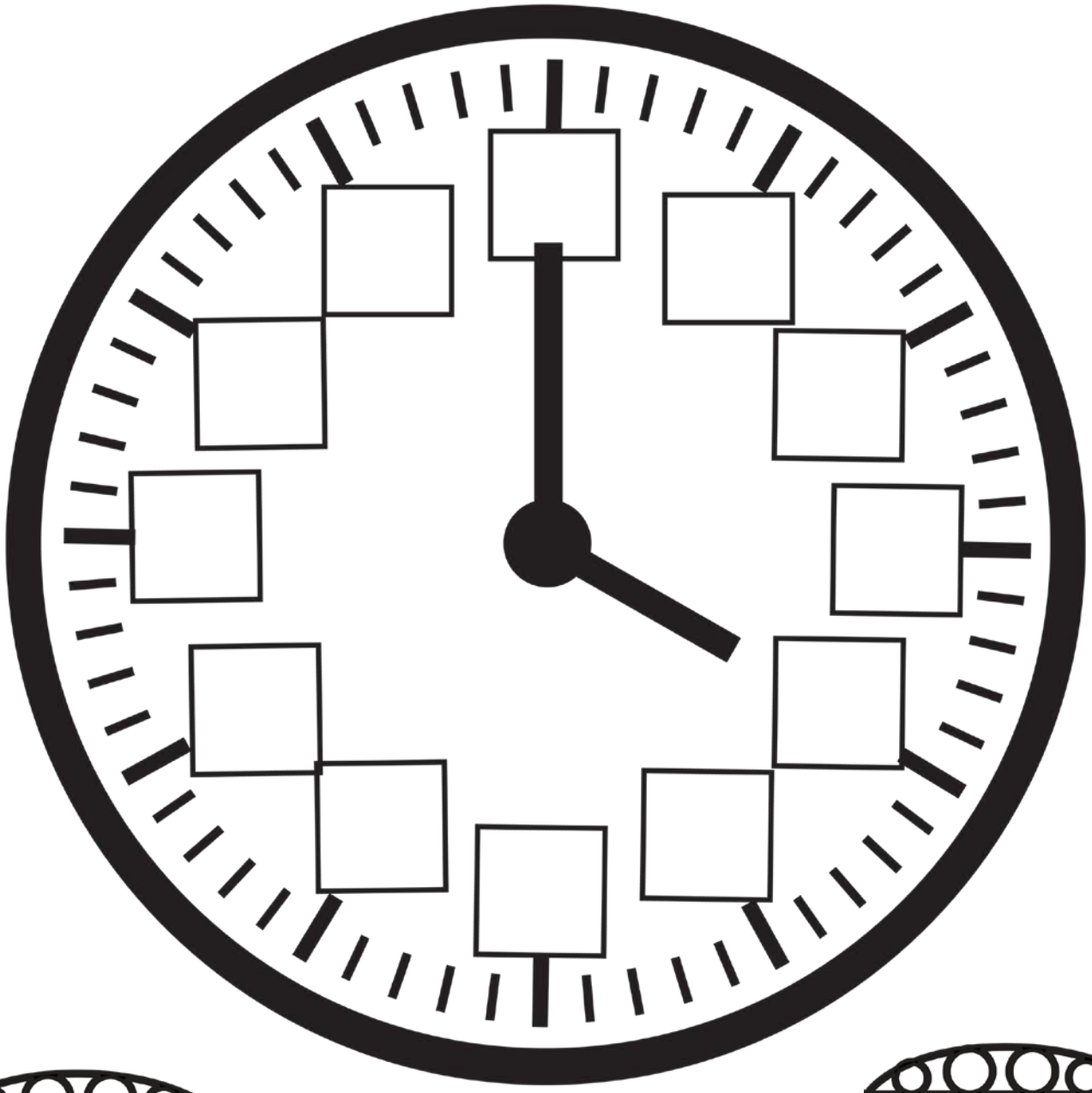

@ www.thecurriculumcorner.com

Cut out the numbers. Glue them on the clock.

| | | | | | |
|---|---|---|---|---|---|
| 1 | 2 | 3 | 4 | 5 | 6 |
| 7 | 8 | 9 | 10 | 11 | 12 |

Name: _____

# Build Your Clock

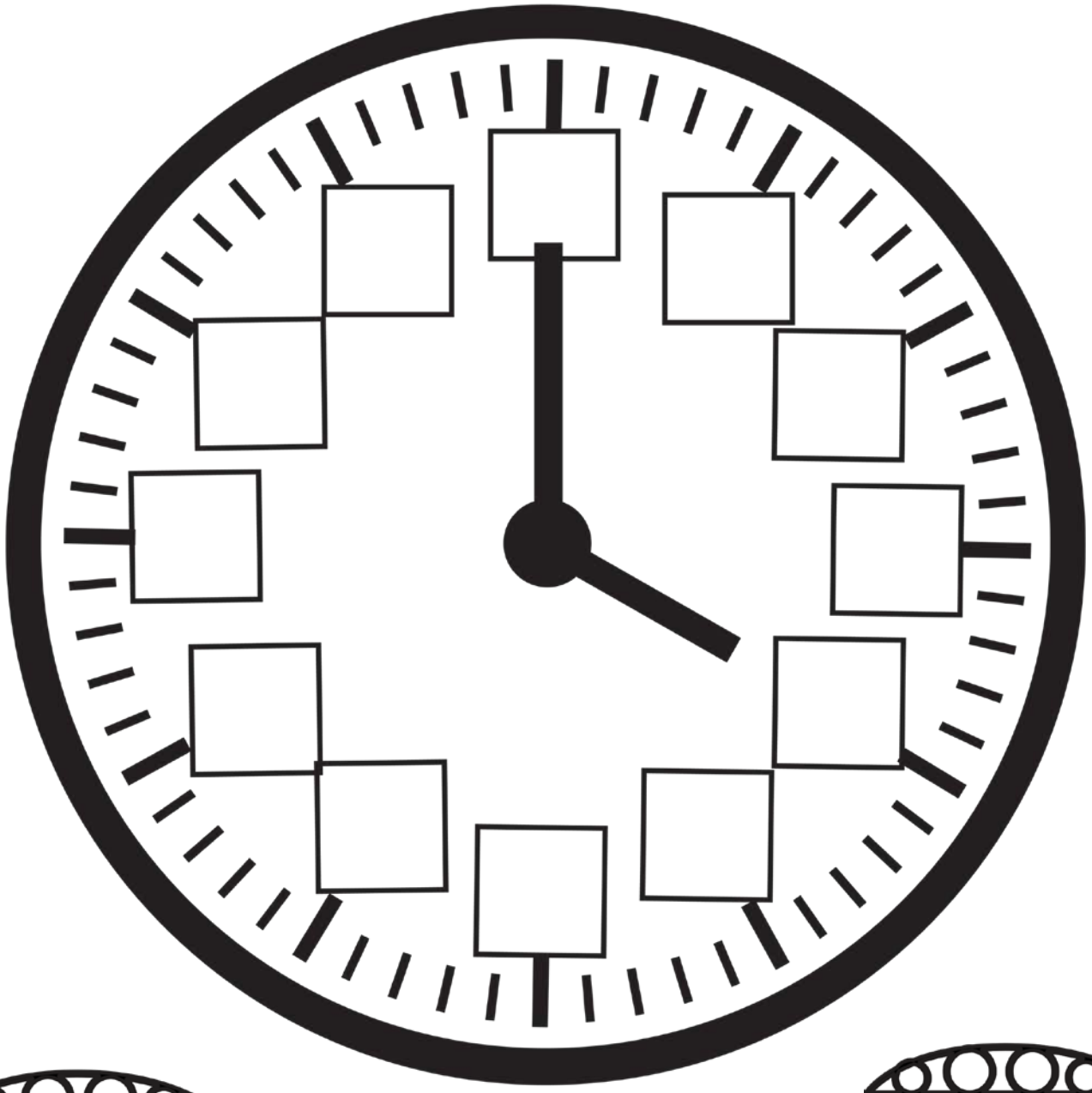

@ www.thecurriculumcorner.com

Cut out the numbers. Glue them on the clock.

| | | | | | |
|---|---|---|---|---|---|
| 05 | 10 | 15 | 20 | 25 | 30 |
| 35 | 40 | 45 | 50 | 55 | 00 |

| |
|---|
| minute hand |
| hour hand |
| clock face |

Name: _____

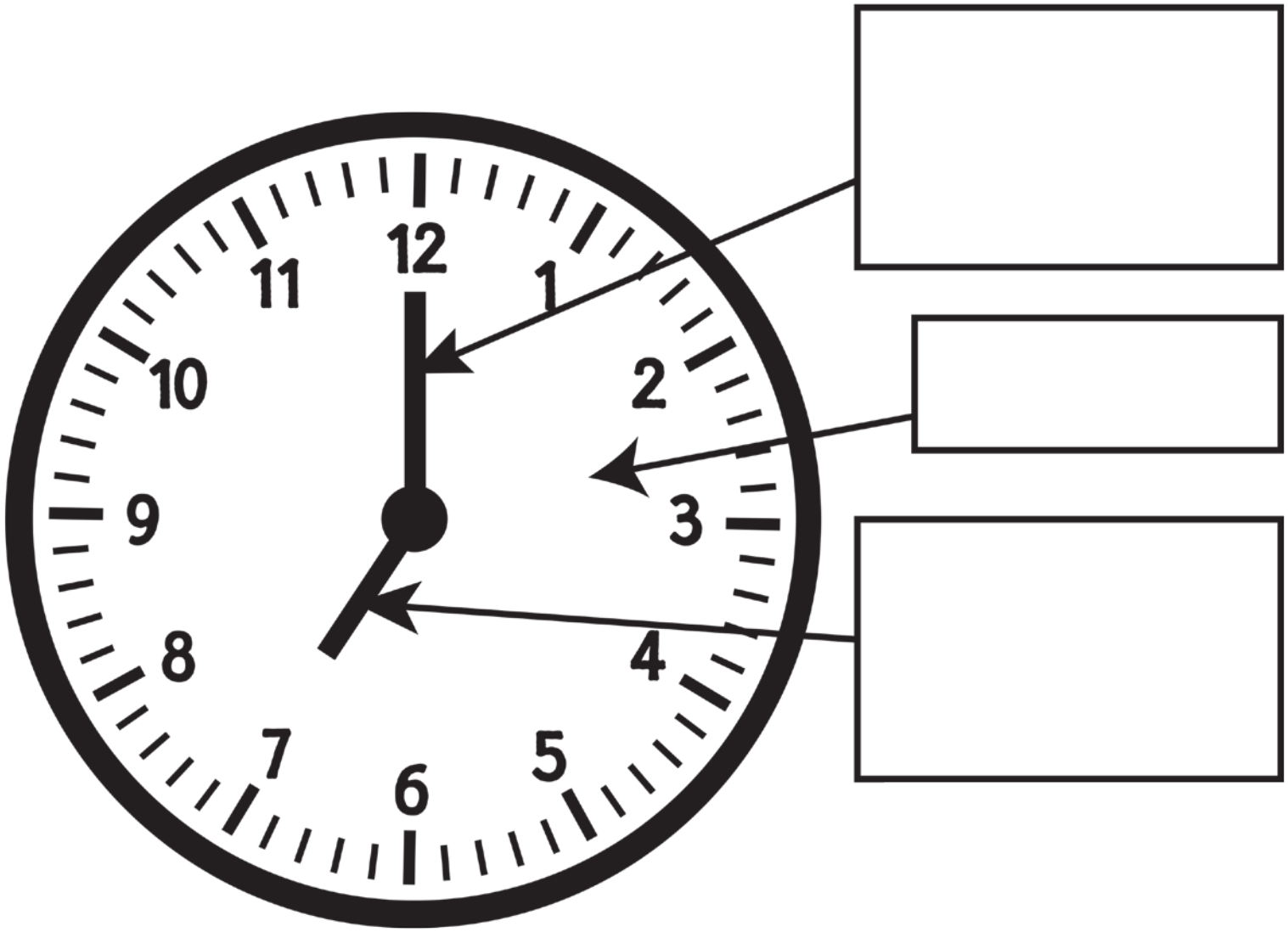

Label the clock.

@ www.thecurriculumcorner.com

Name: _____

# Find the Time!

It's 2:00! Color the squares that say the same time.

| | |
|---|---|
| 3:00 | 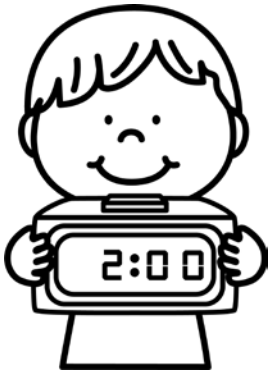  |
| 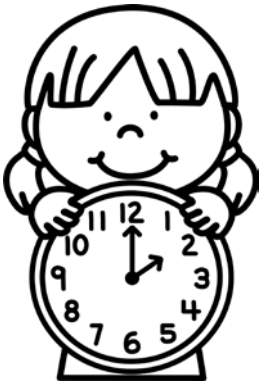 | 2:00 |
| 2 o'clock | 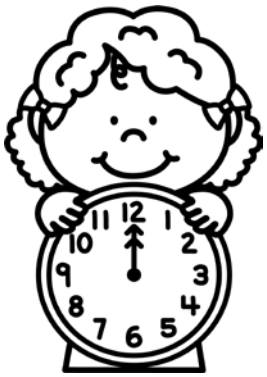 |

@ www.thecurriculumcorner.com

Name: _____

# Telling Time

Color the matching times in each row.

| | | | |
|---|---|---|---|
| 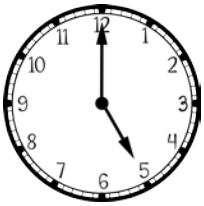 | 5 o'clock | 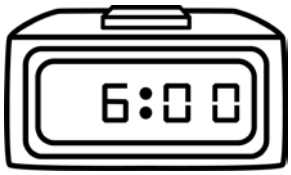  | 5:00 |
| 1:00 | noon | 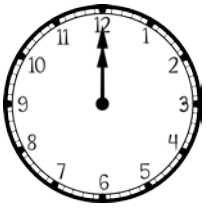 | 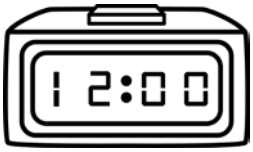  |
| 6:00 | 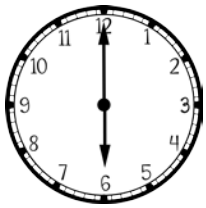 | 3:00 | 6 o'clock |
| 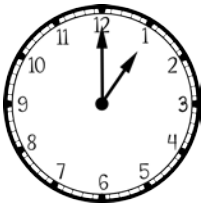 | 2 o'clock | 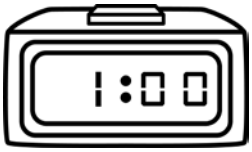  | 2:00 |
| 8:00 | 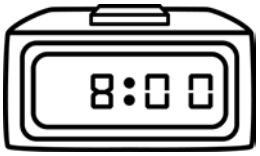  | 9 o'clock | 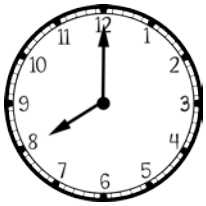 |

@ www.thecurriculumcorner.com

Name: _____

# Telling Time

Find the time!

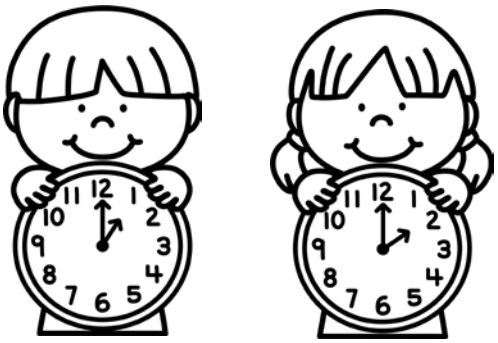

Which clock says 1:00?

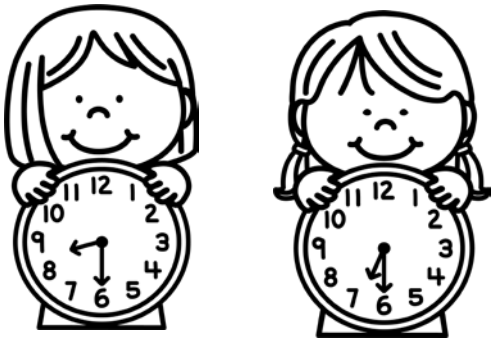

Which clock says 6:30?

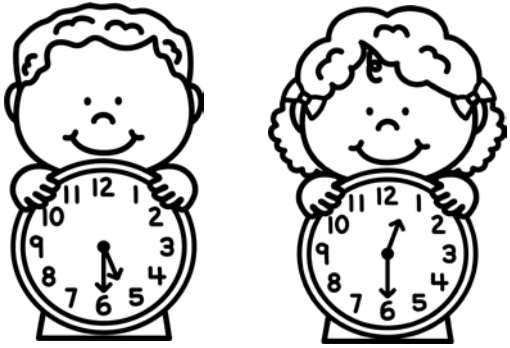

Which clock says 12:30?

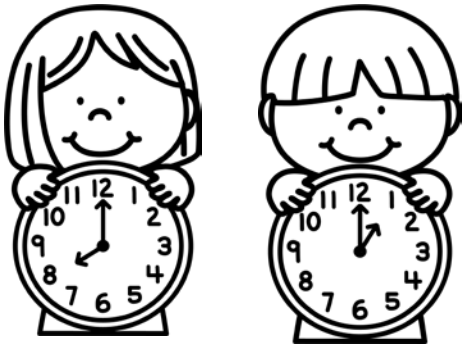

Which clock says 8:00?

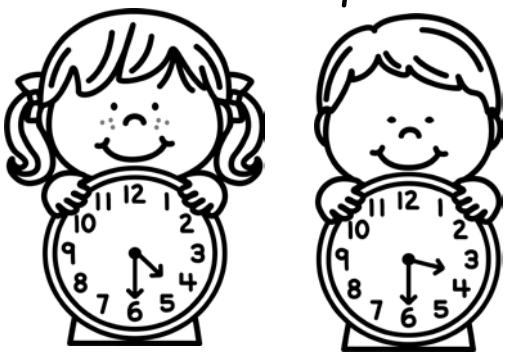

Which clock says 3:30?

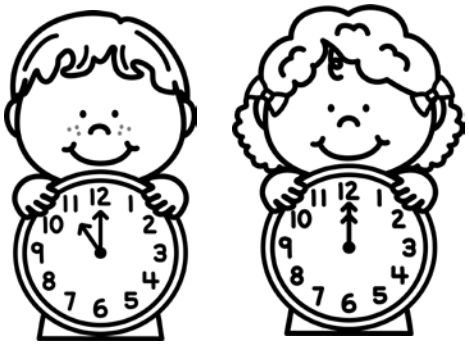

Which clock says 10:00?

@ www.thecurriculumcorner.com

Name: _____

# Telling Time

Find the time!

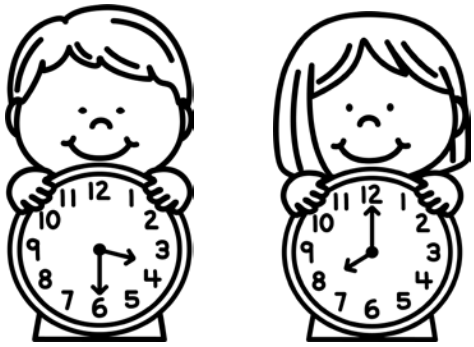

Which clock says 3:30?

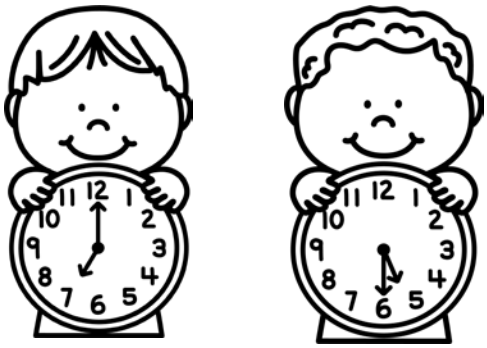

Which clock says 7:00?

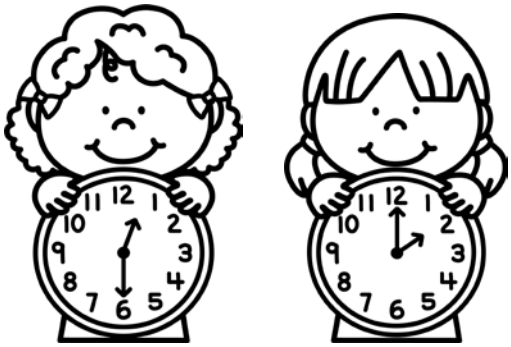

Which clock says 2:00?

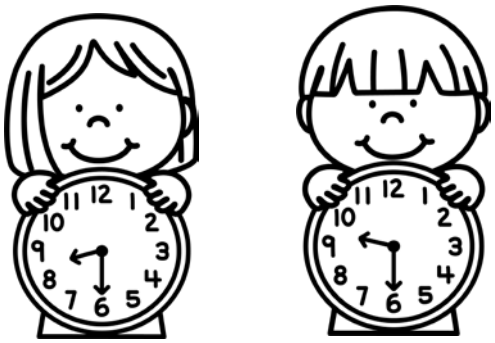

Which clock says 9:30?

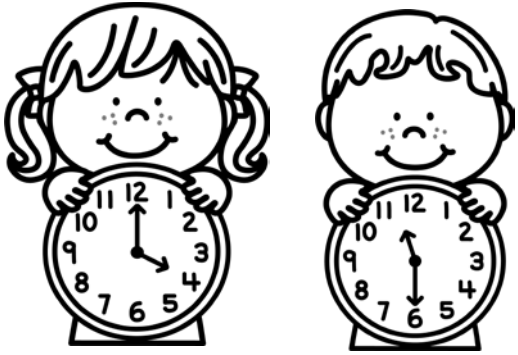

Which clock says 11:30?

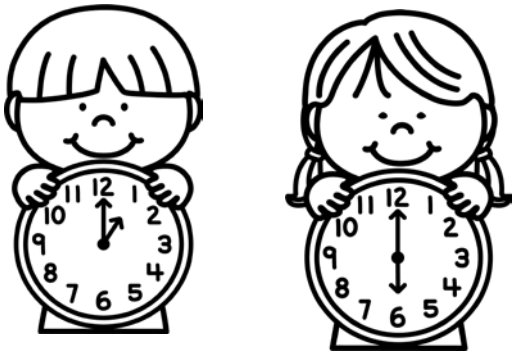

Which clock says 6:00?

@ www.thecurriculumcorner.com

Name: _____

Time to the hour

# Telling Time

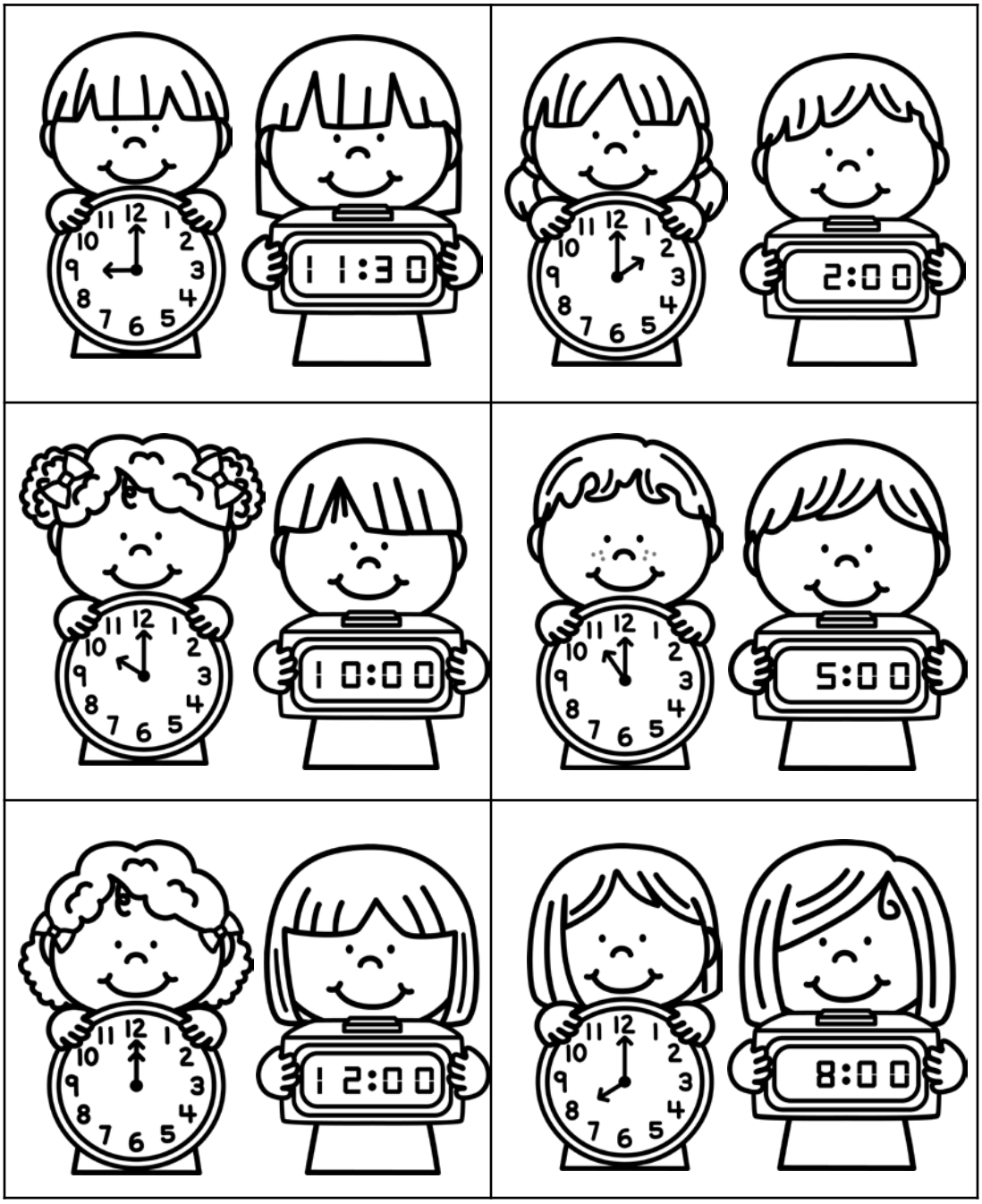

Do the times match? Color the box if the clocks say the same time.

@ www.thecurriculumcorner.com

Name: _____

Time to the hour

# Telling Time

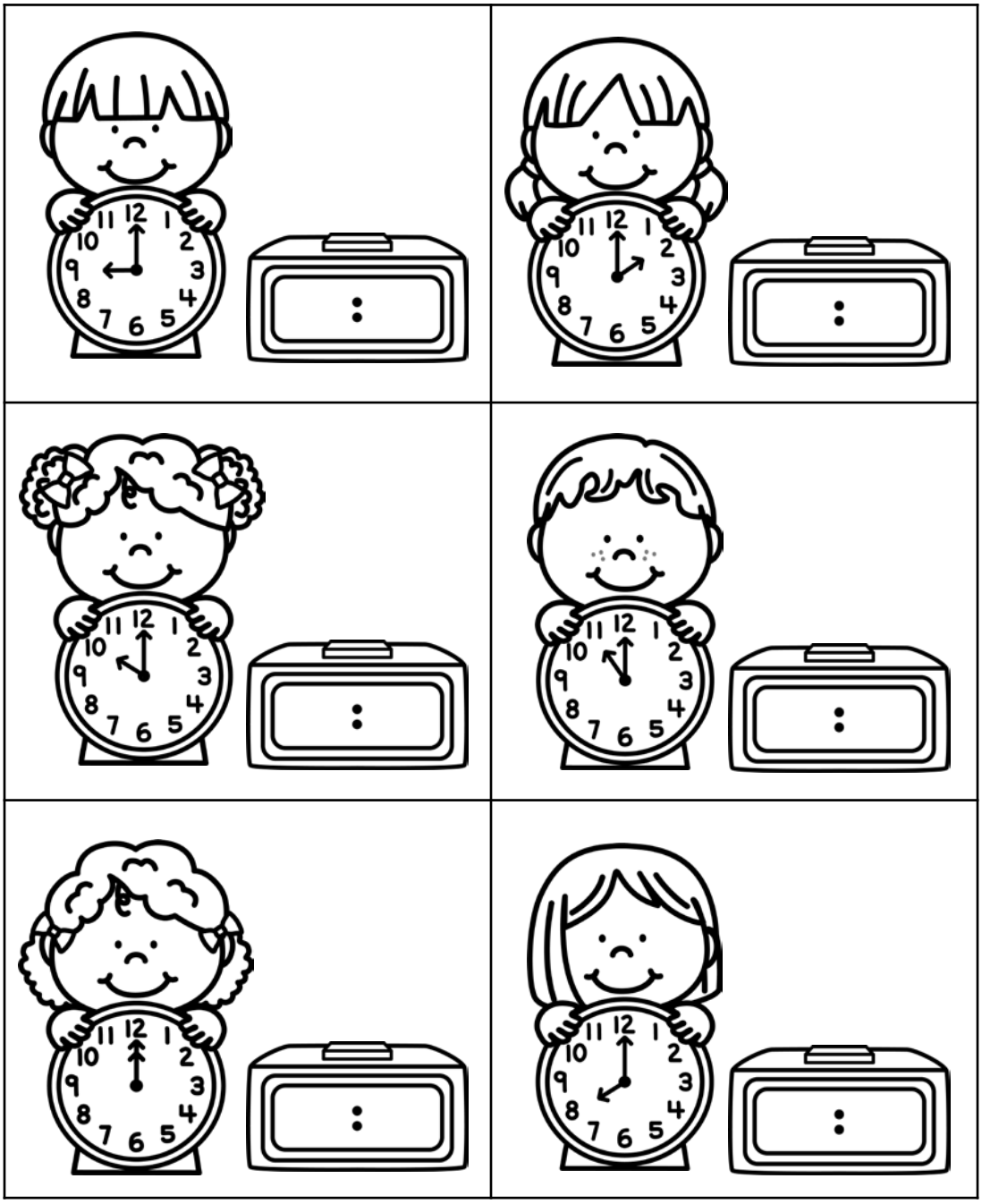

Write the time on each clock.

@ www.thecurriculumcorner.com

Name: _____

Time to the hour

# Telling Time

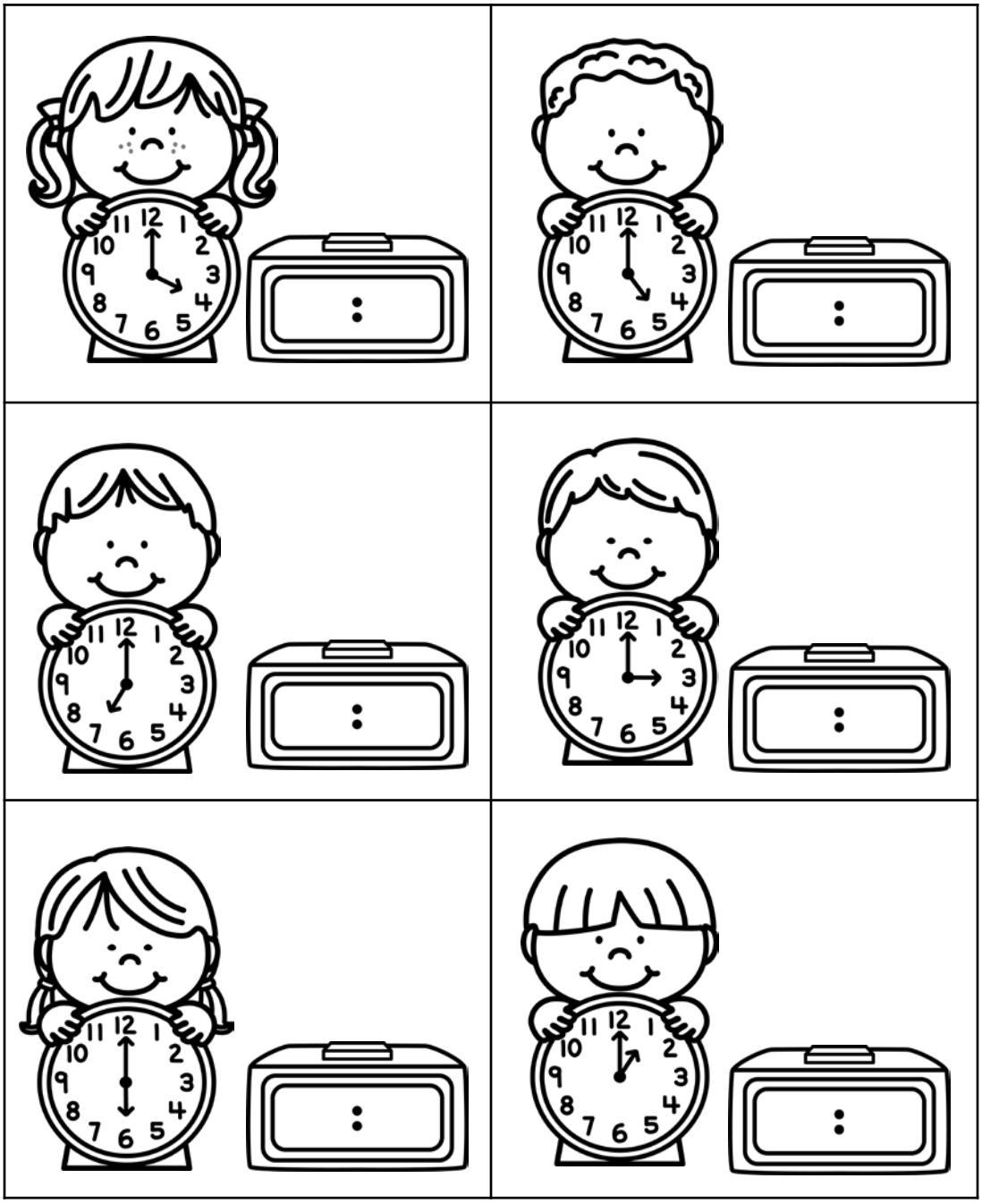

Write the time on each clock.

@ www.thecurriculumcorner.com

Name: _____

Time to the half hour

# Telling Time

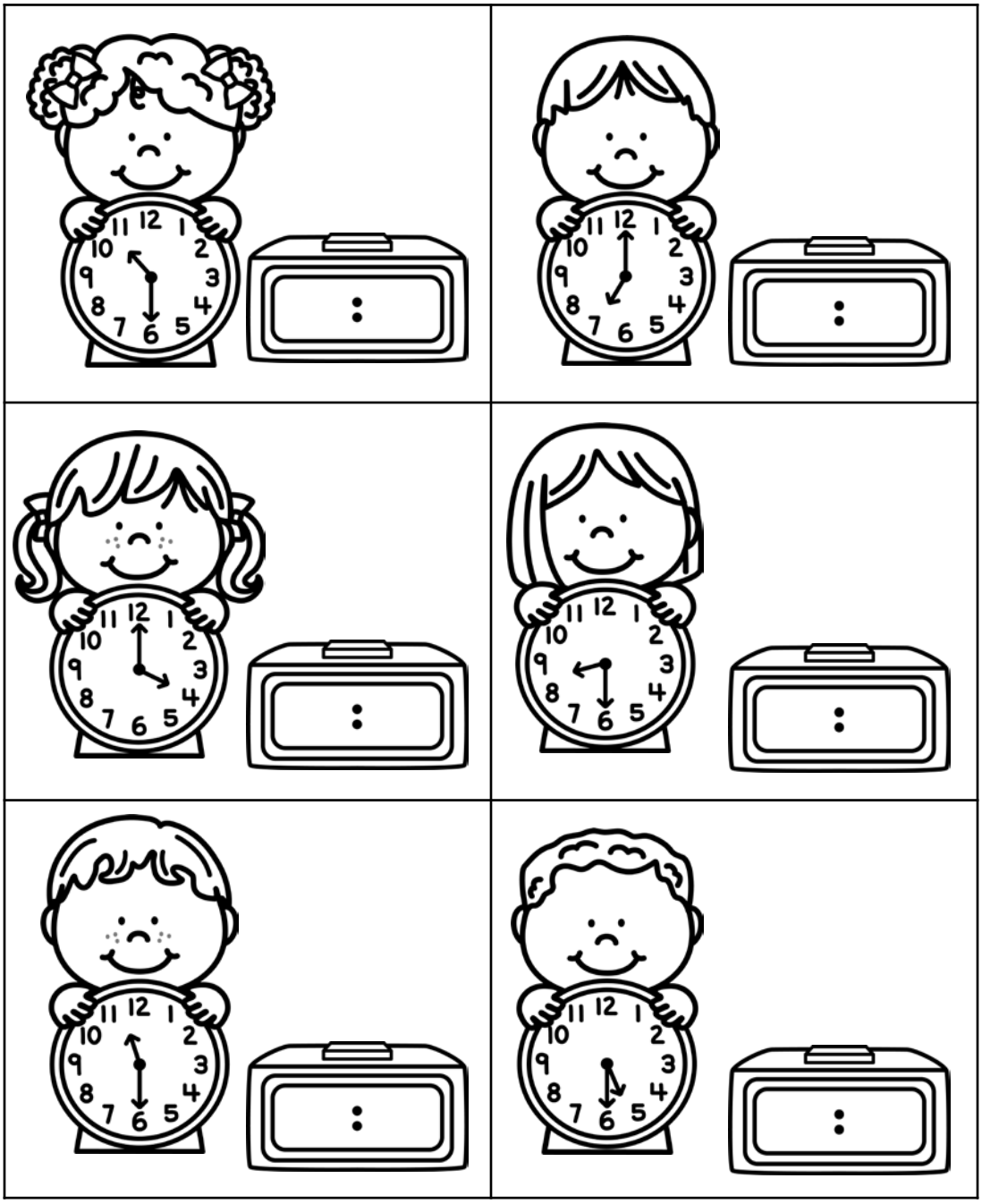

Write the time on each clock.

@ www.thecurriculumcorner.com

Name: _____

Time to the half hour

# Telling Time

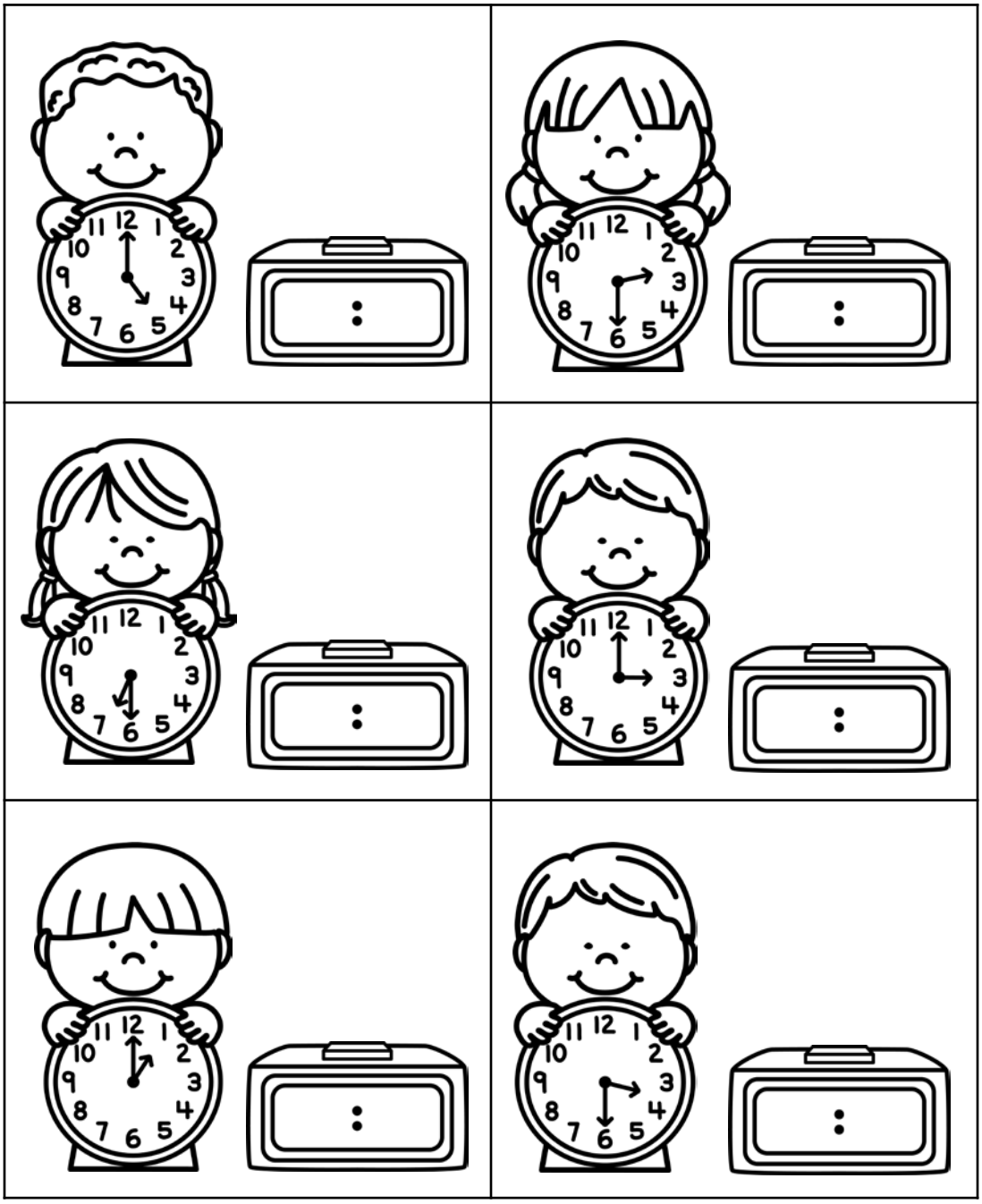

Write the time on each clock.

@ www.thecurriculumcorner.com

Name: _____

Time to the half hour

# Telling Time

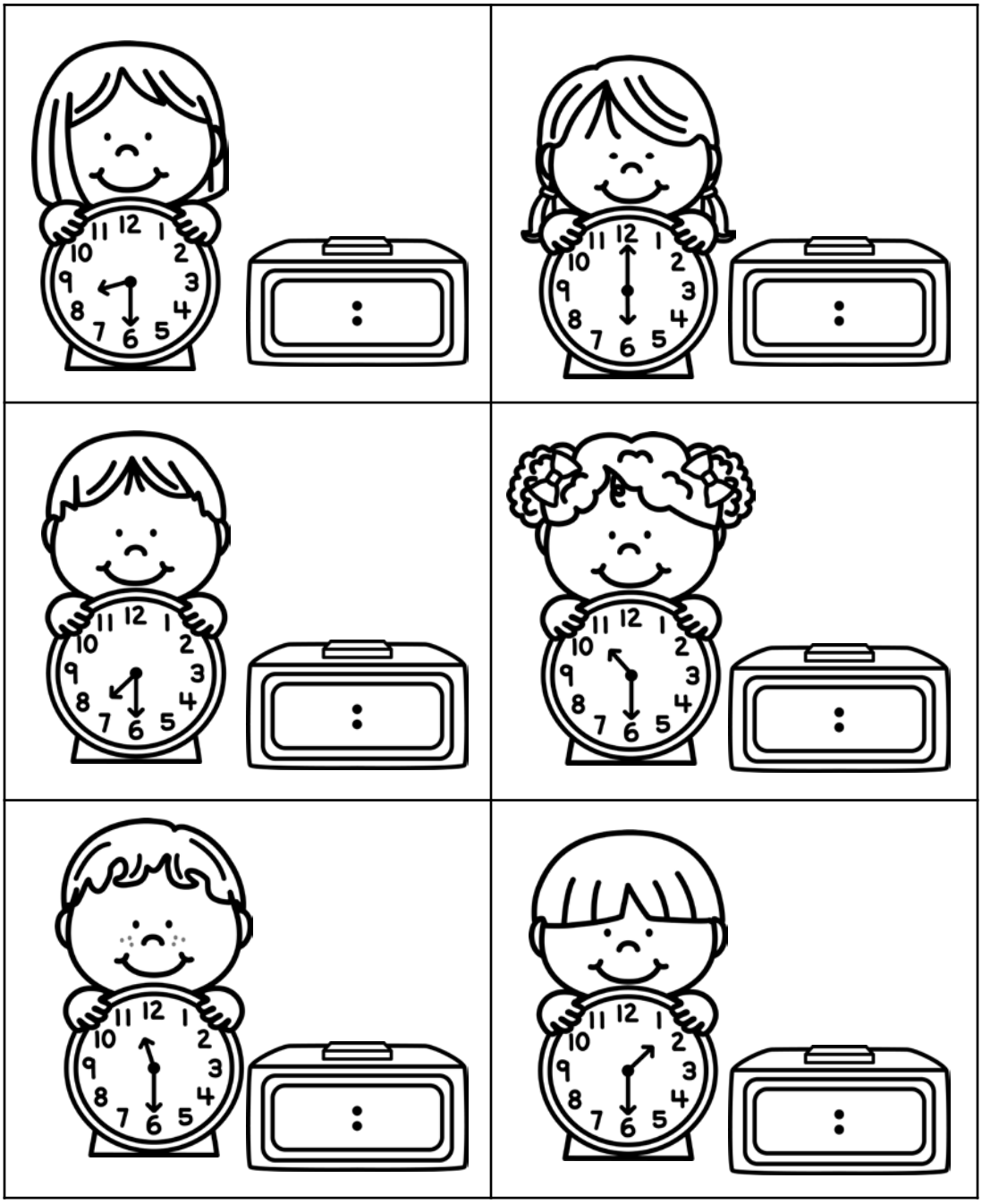

Write the time on each clock.

@ www.thecurriculumcorner.com

Name: _____

Time to five minutes

# Telling Time

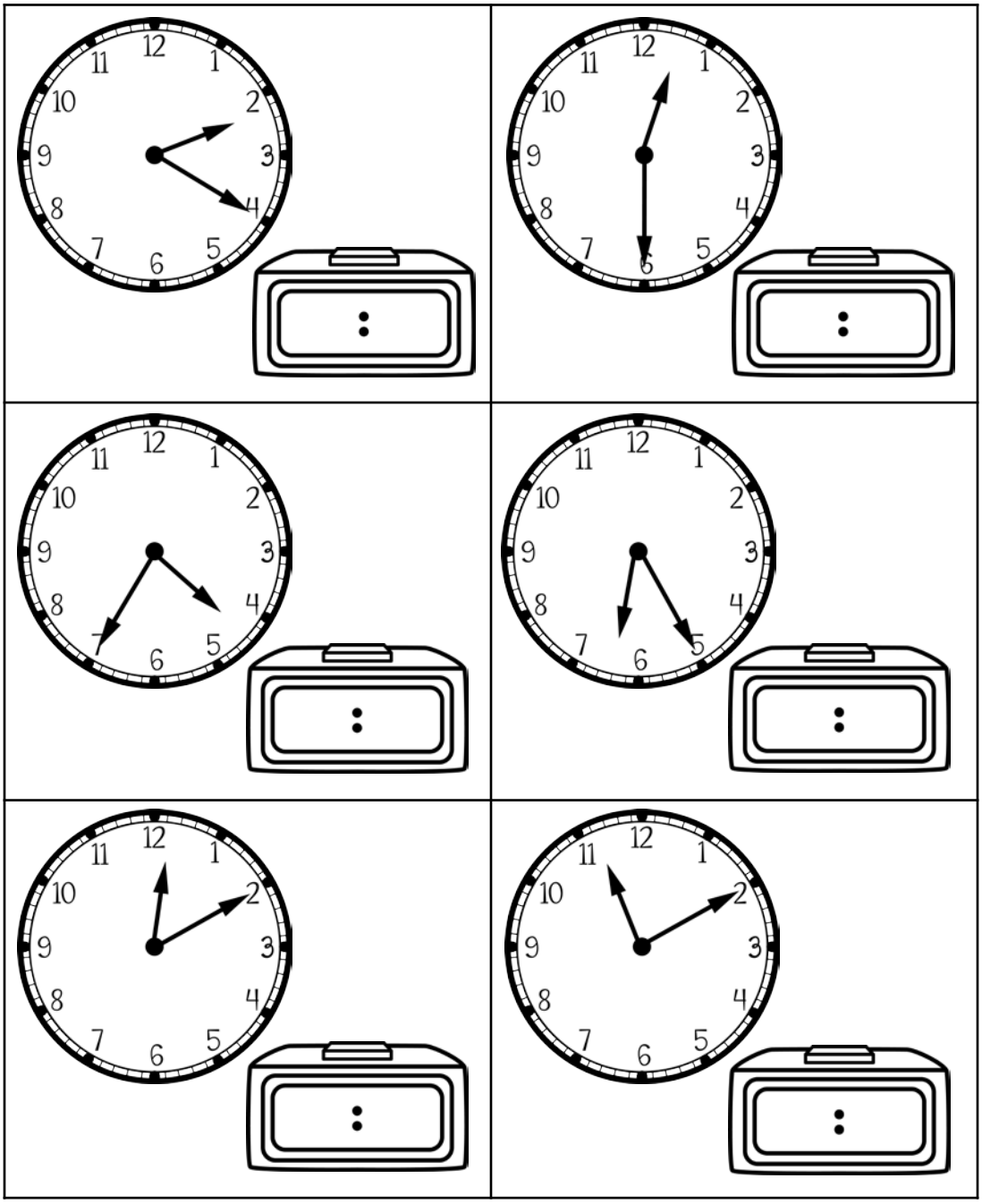

Write the time on each clock.

@ www.thecurriculumcorner.com

Name: _____

Time to the minute

# Telling Time

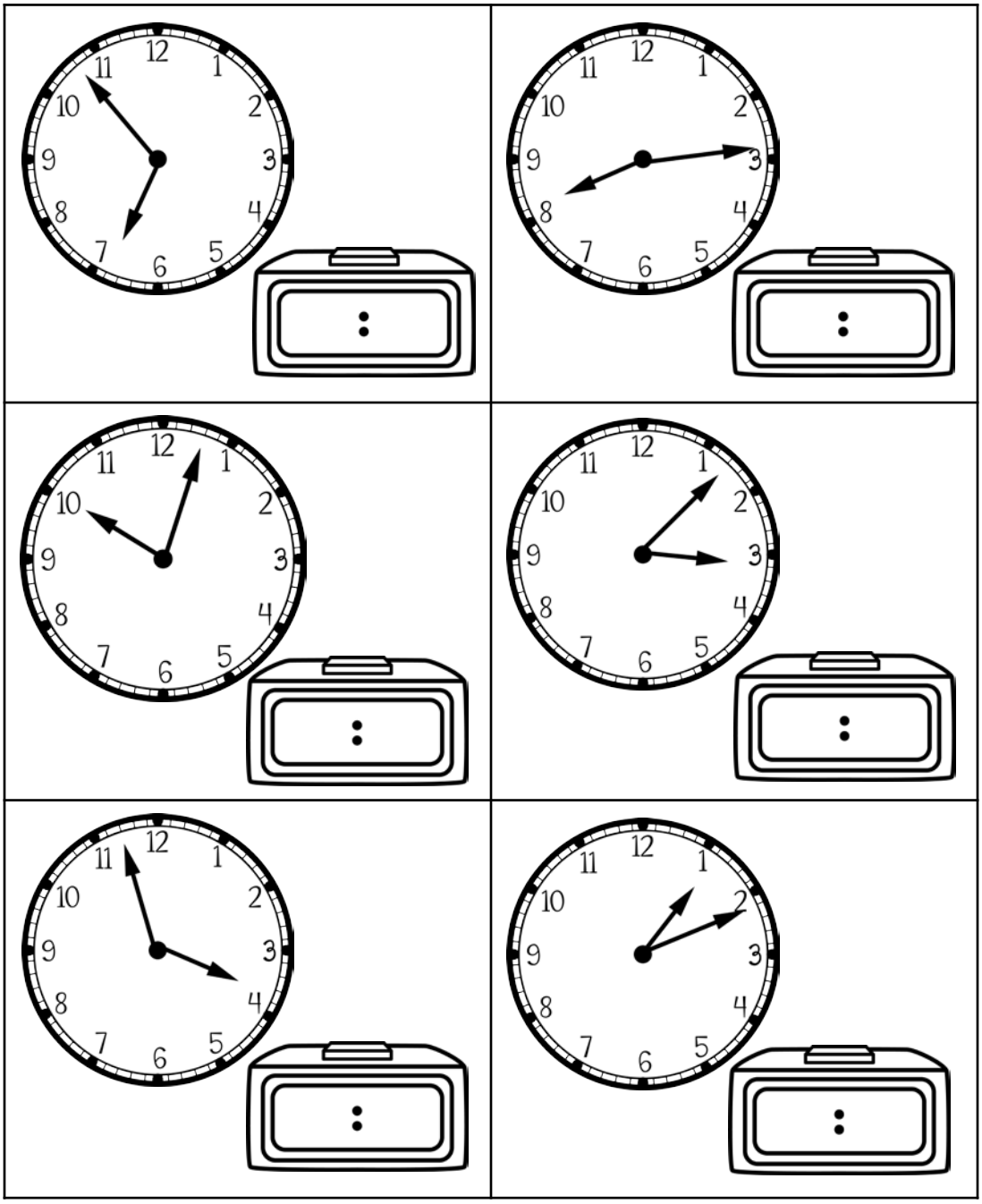

Write the time on each clock.

@ www.thecurriculumcorner.com

Name: _____

Time to the hour

# Telling Time

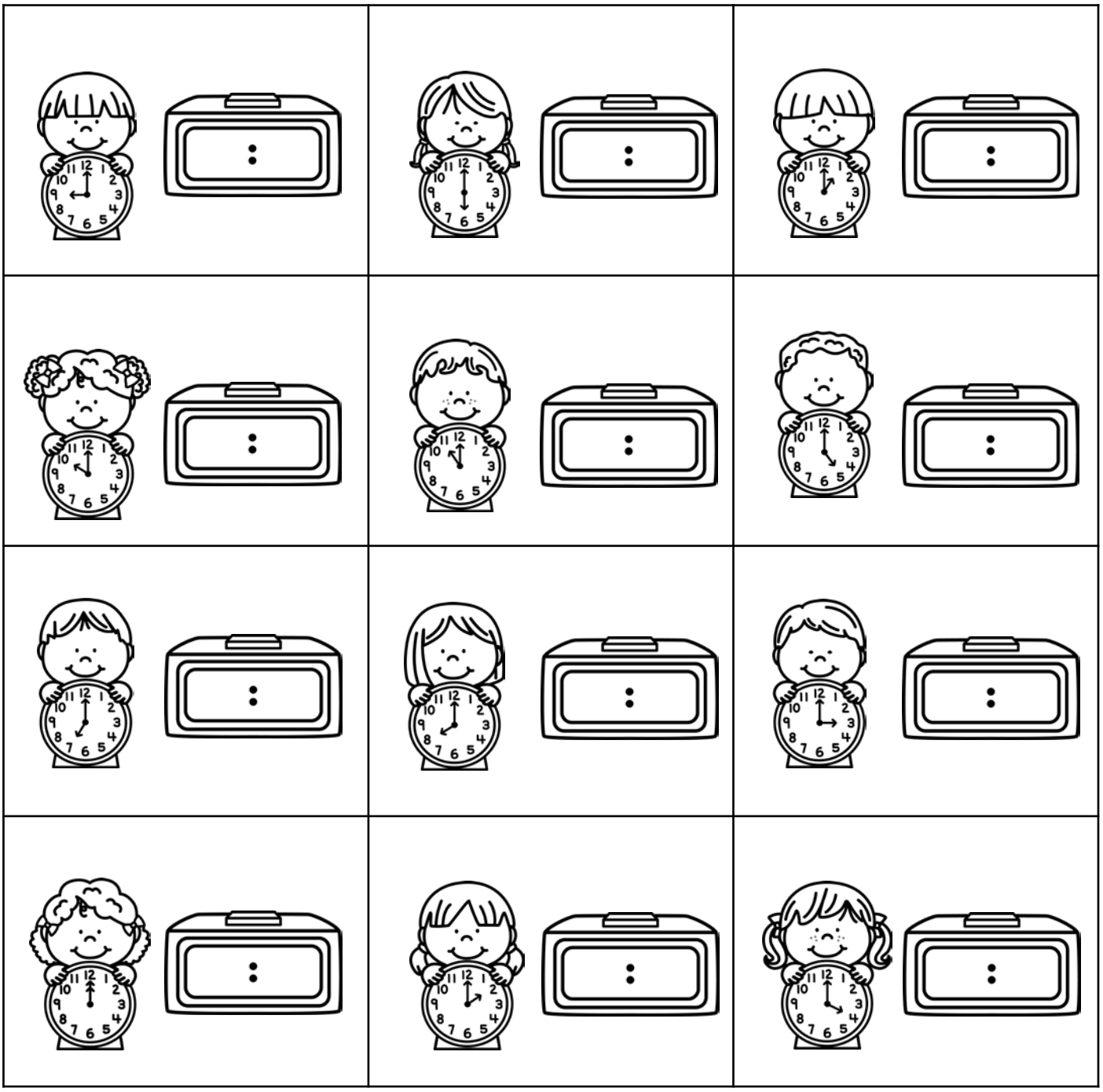

Write the time on each clock.

@ www.thecurriculumcorner.com

Name: _____

Time to the half hour

# Telling Time

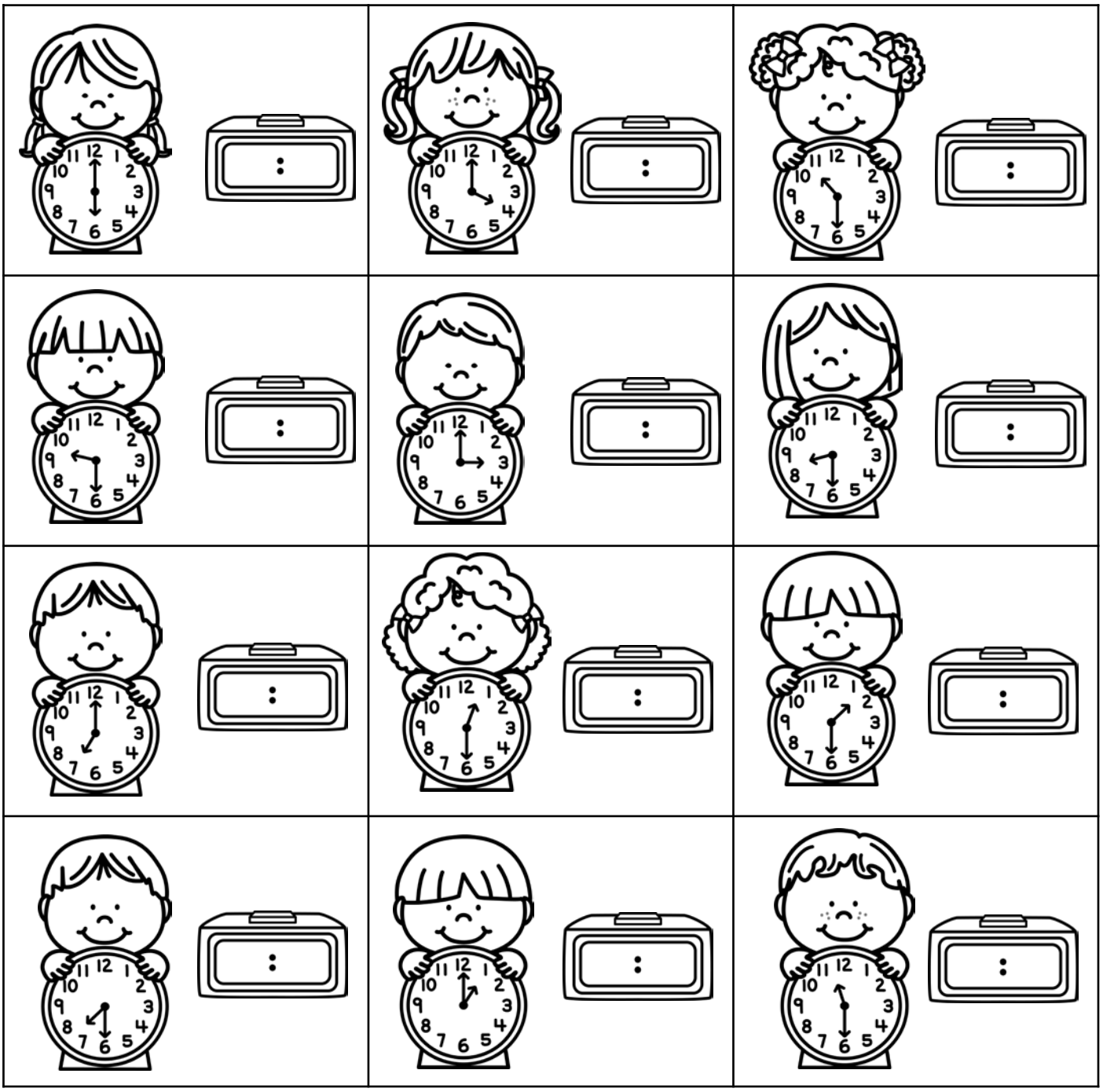

Write the time on each clock.

@ www.thecurriculumcorner.com

Name: _____

Time to five minutes

# Telling Time

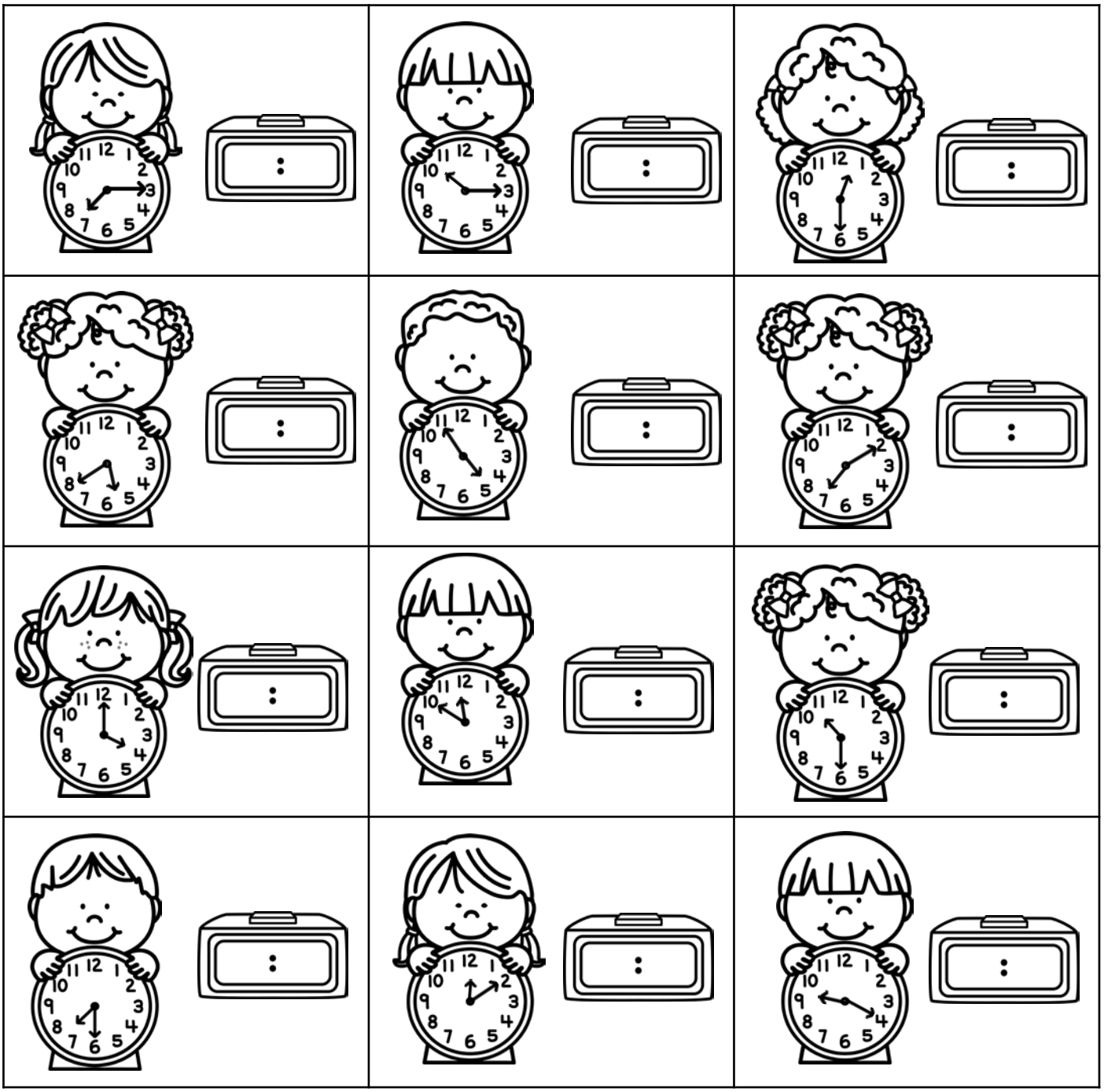

Write the time on each clock.

@ www.thecurriculumcorner.com

Name: _____

Time to five minutes

# Telling Time

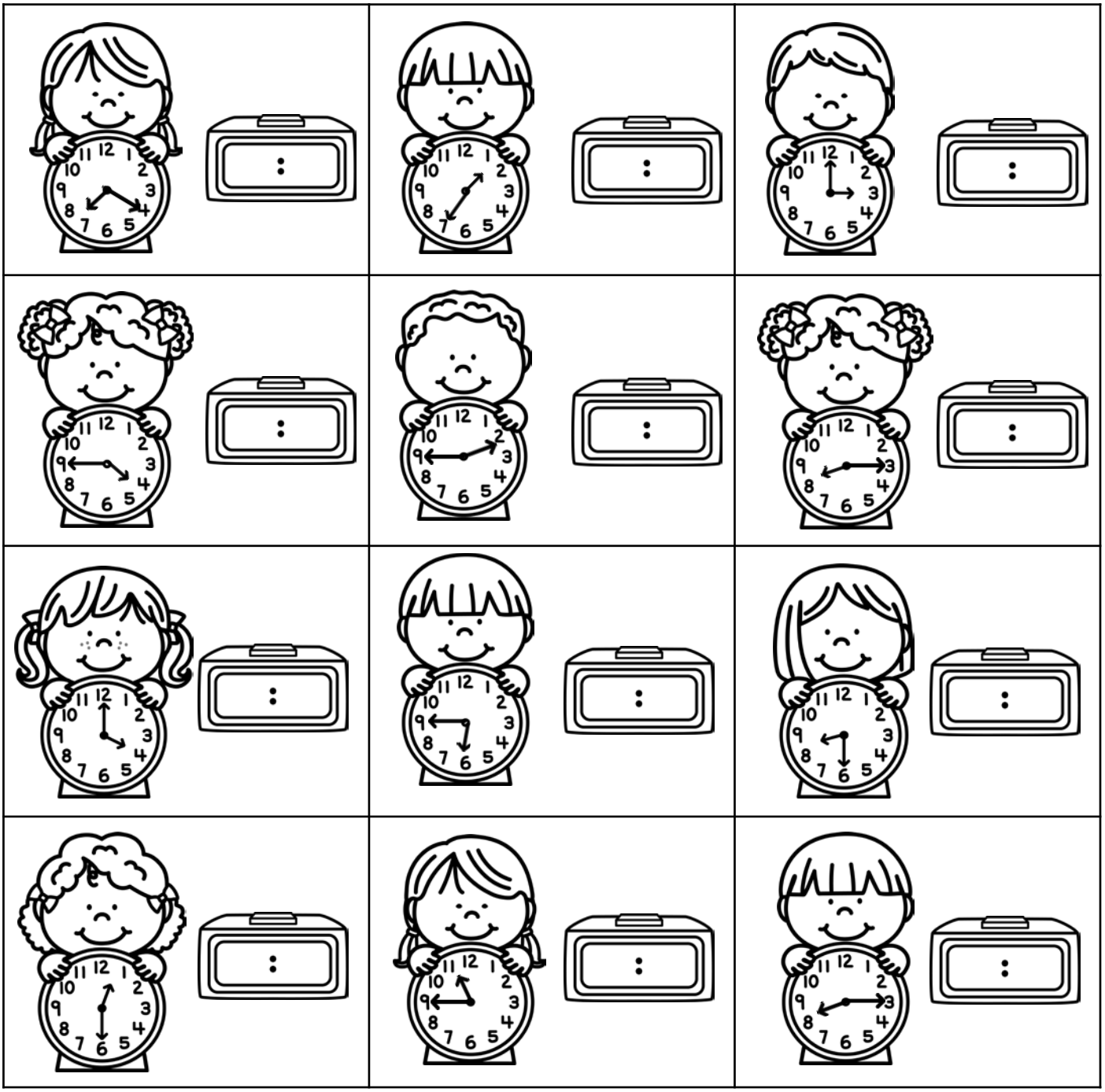

Write the time on each clock.

@ www.thecurriculumcorner.com

Name: _____

Time to the half hour

# Telling Time

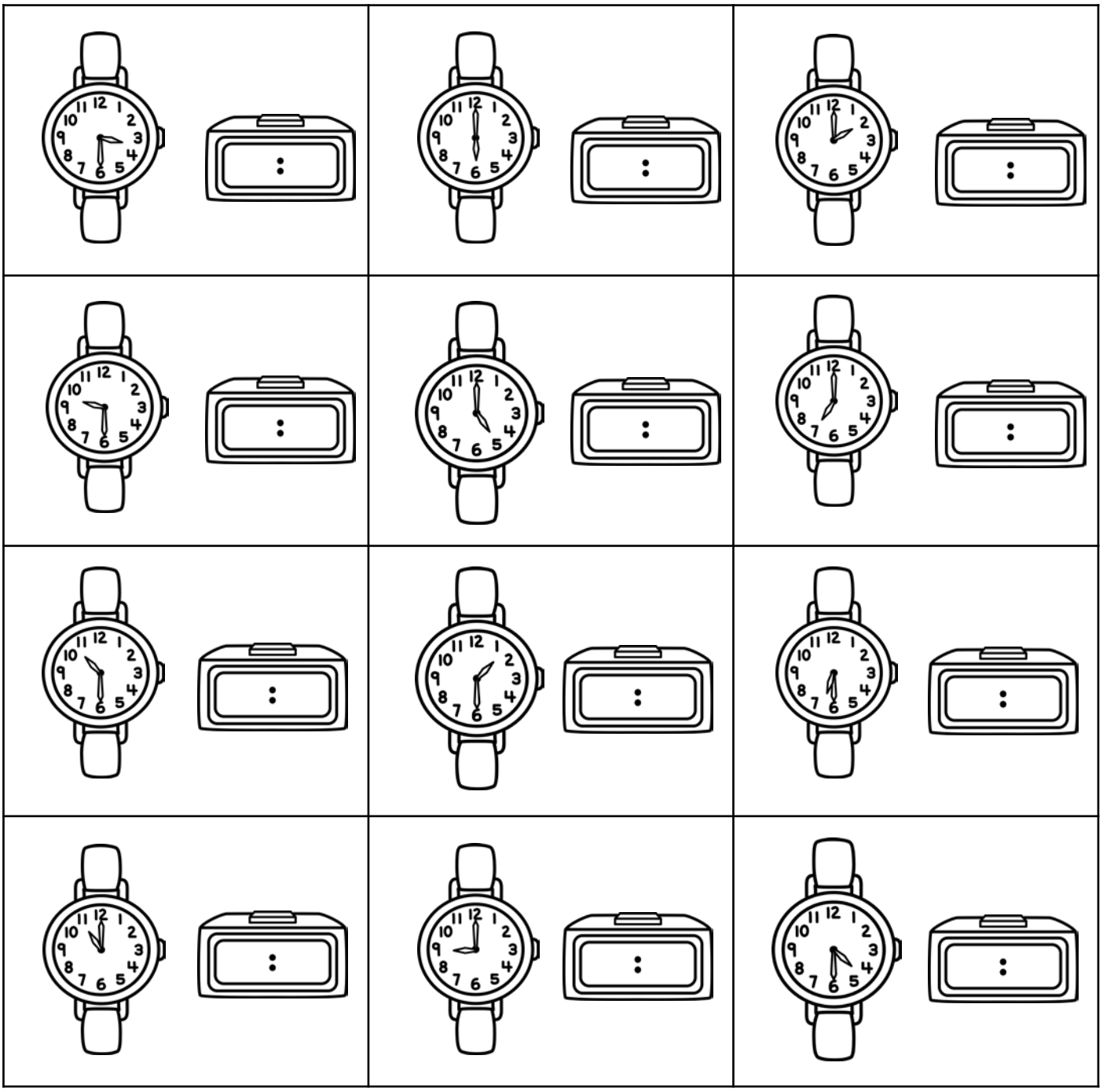

Write the time on each clock.

@ www.thecurriculumcorner.com

Name: _____

Time to fifteen minutes

# Telling Time

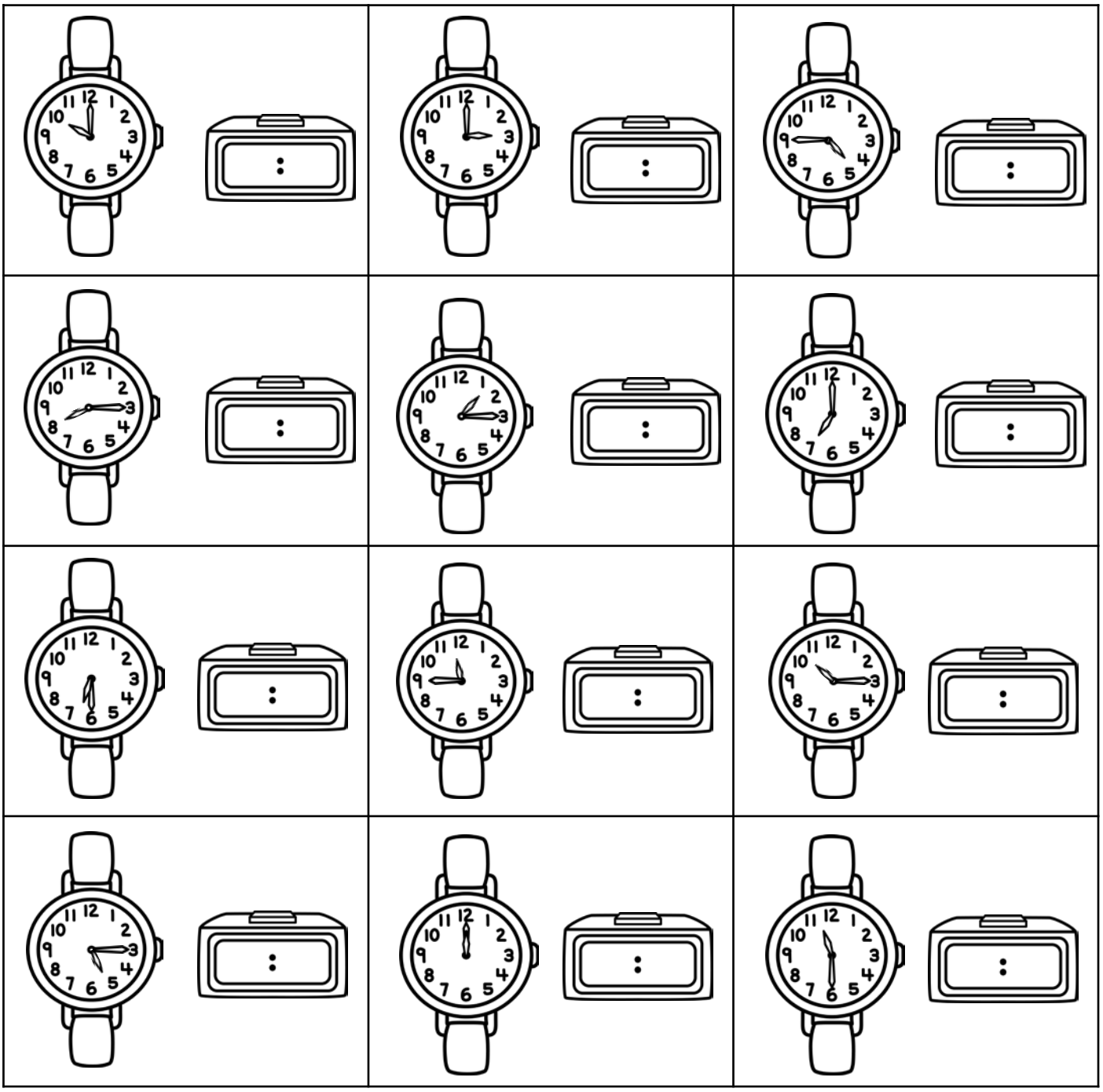

Write the time on each clock.

@ www.thecurriculumcorner.com

Name: _____

Time to five minutes

# Telling Time

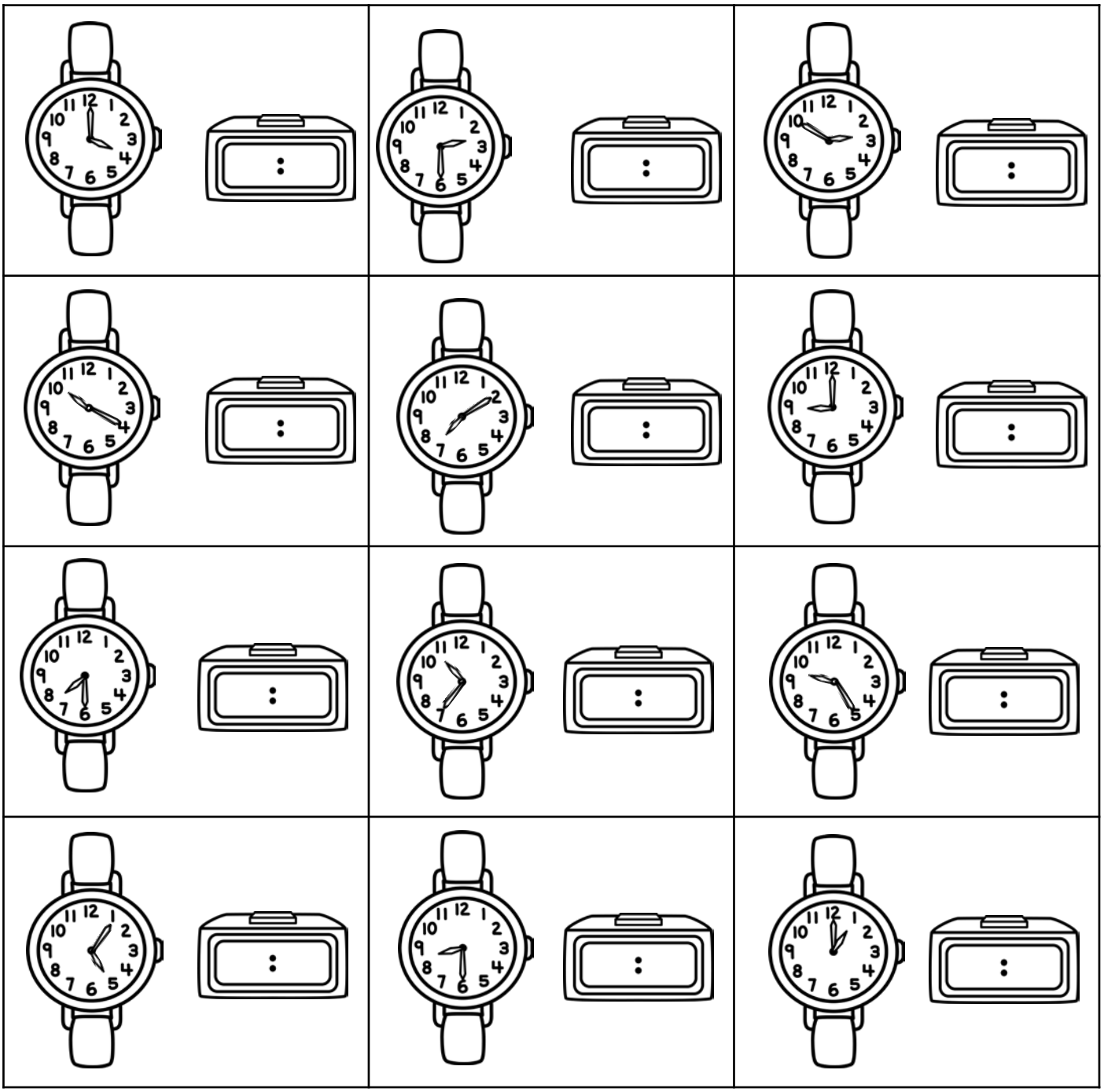

Write the time on each clock.

@ www.thecurriculumcorner.com

Name: _____

Time to the minute

# Telling Time

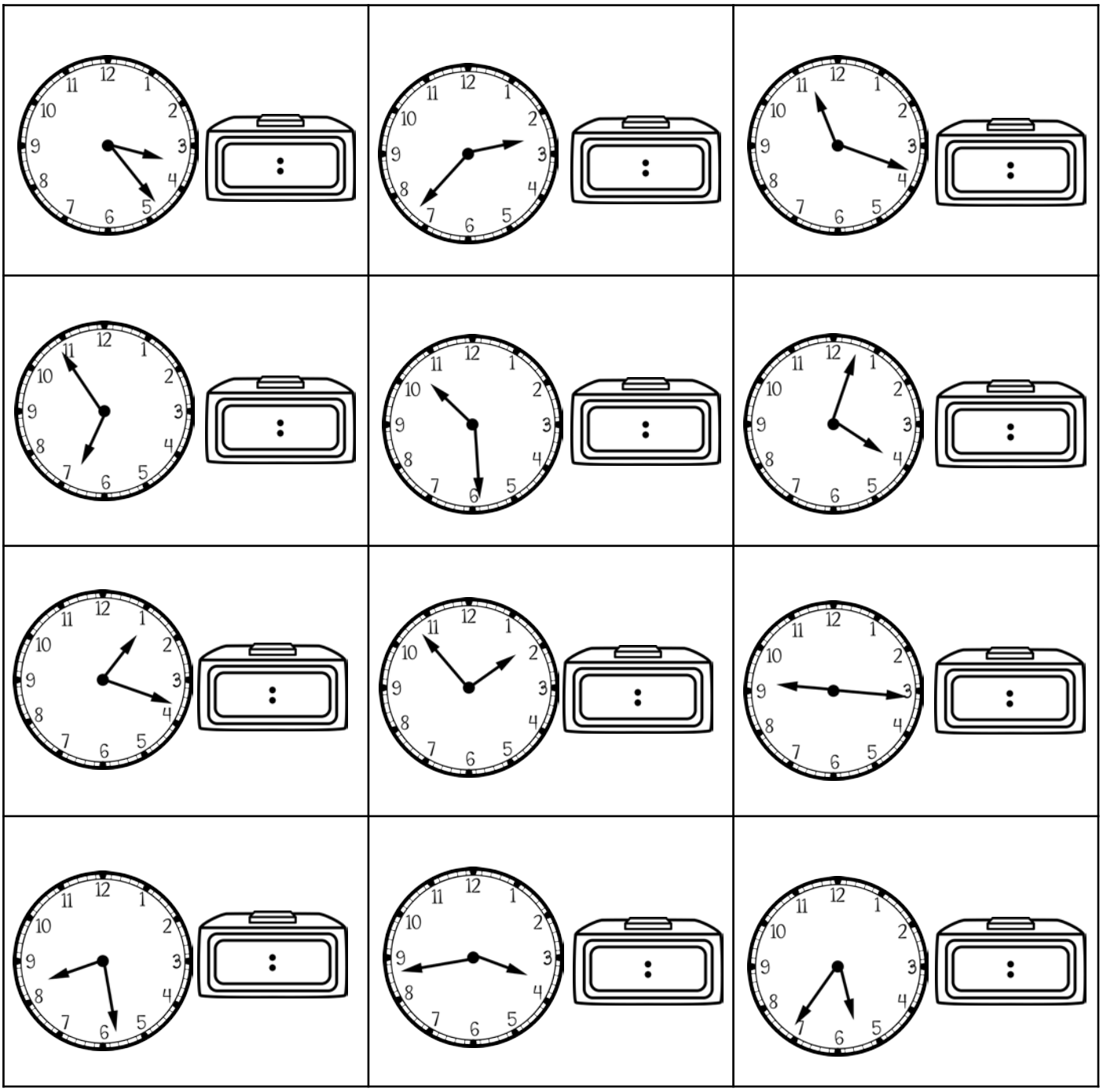

Write the time on each clock.

@ www.thecurriculumcorner.com

Name: _____

Time to the minute

# Telling Time

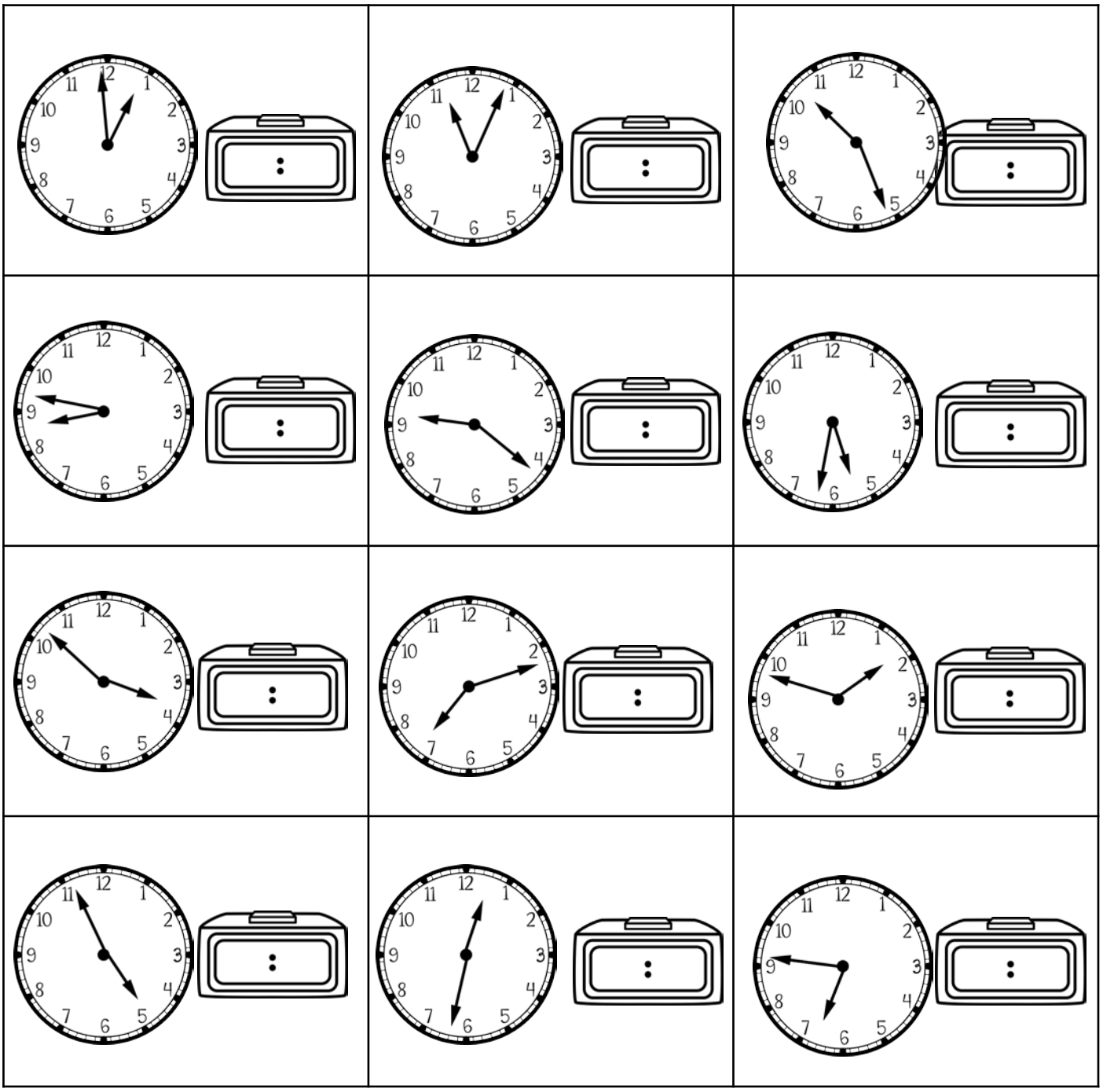

Write the time on each clock.

@ www.thecurriculumcorner.com

Name: _____

Time to the minute

# Telling Time

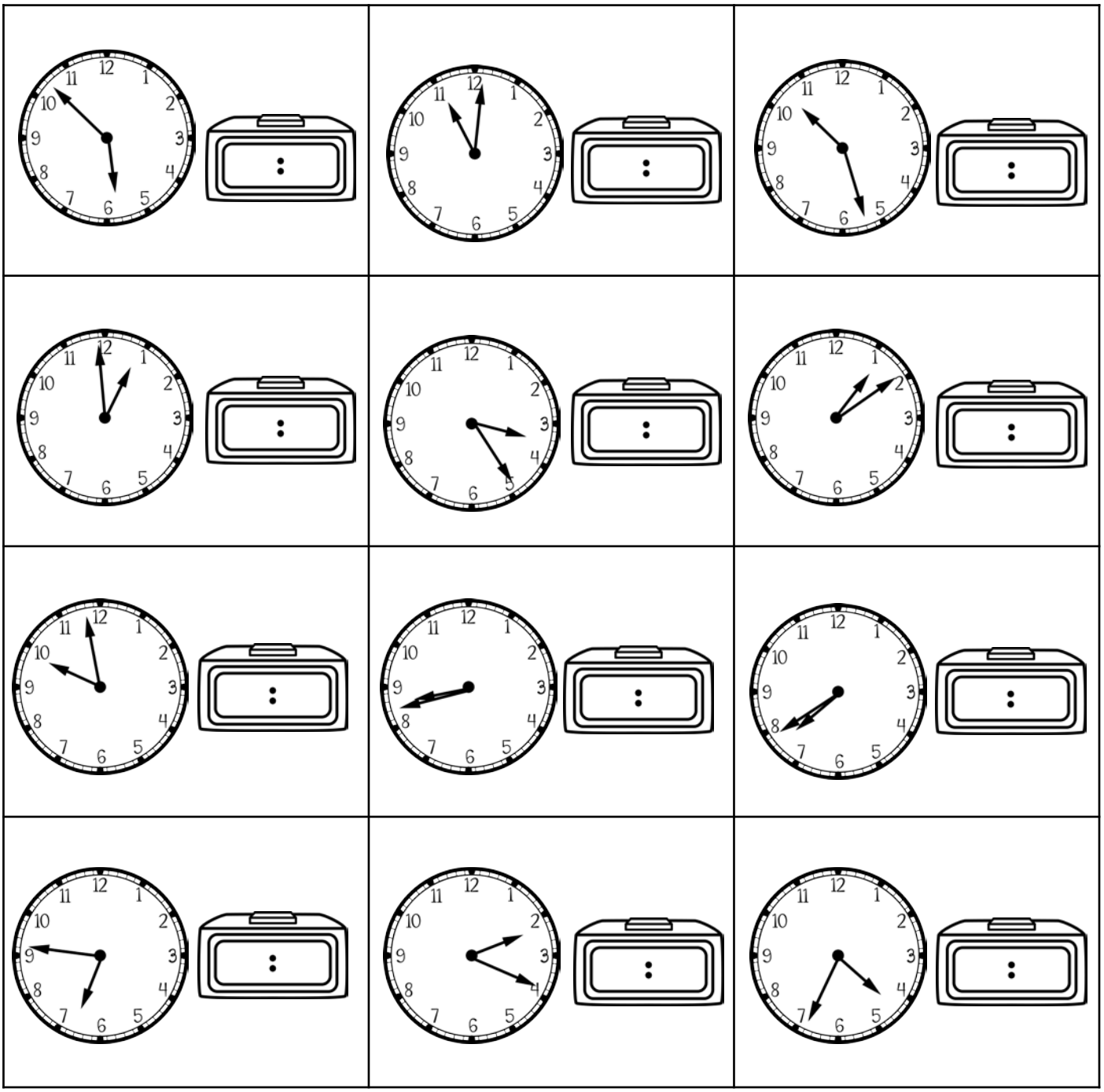

Write the time on each clock.

@ www.thecurriculumcorner.com

Name: _____

Time to the hour

# Telling Time

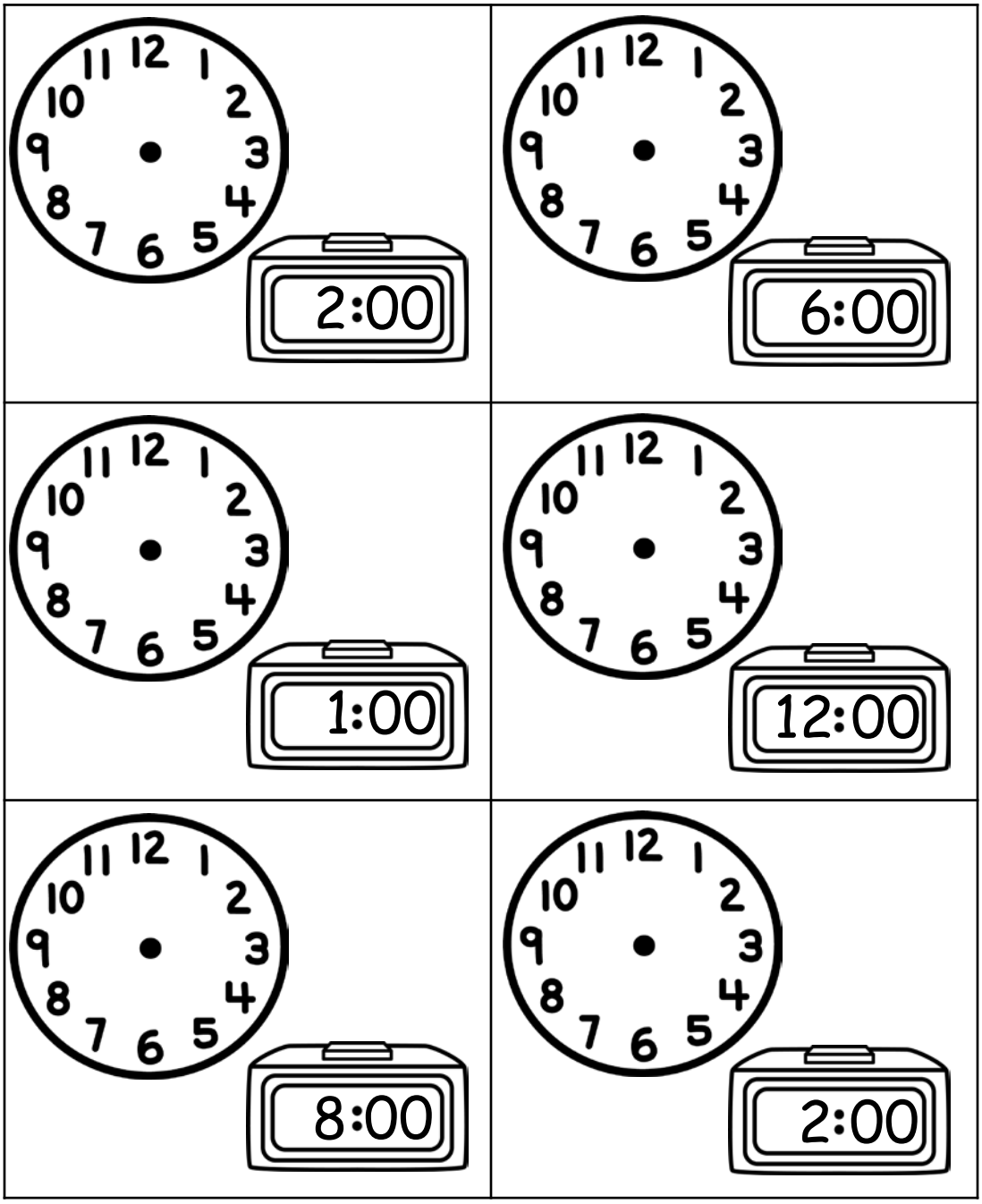

Draw the hands on each clock.

@ www.thecurriculumcorner.com

Name: _____

Time to the half hour

# Telling Time

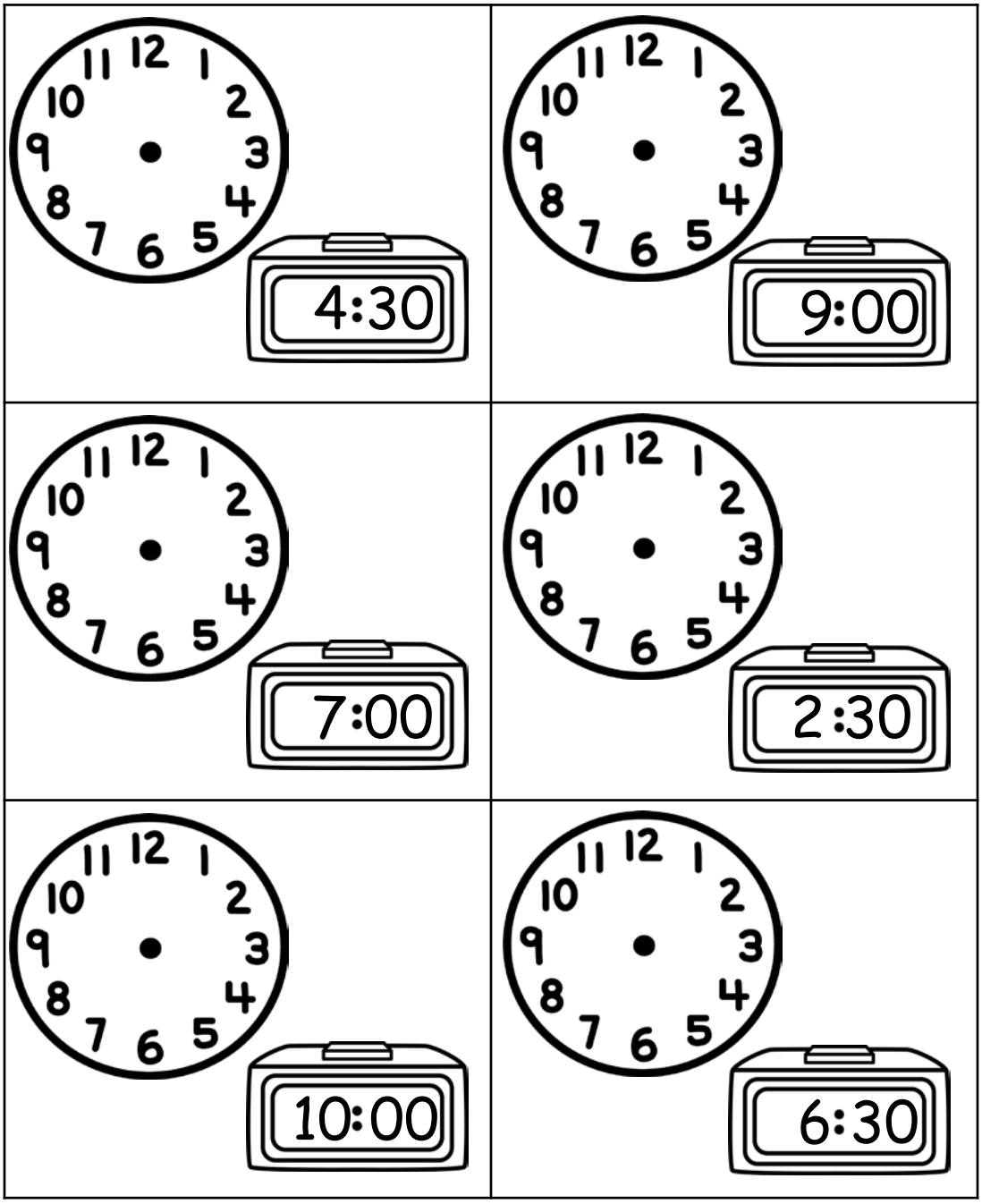

Draw the hands on each clock.

@ www.thecurriculumcorner.com

Name: _____

Time to fifteen minutes

# Telling Time

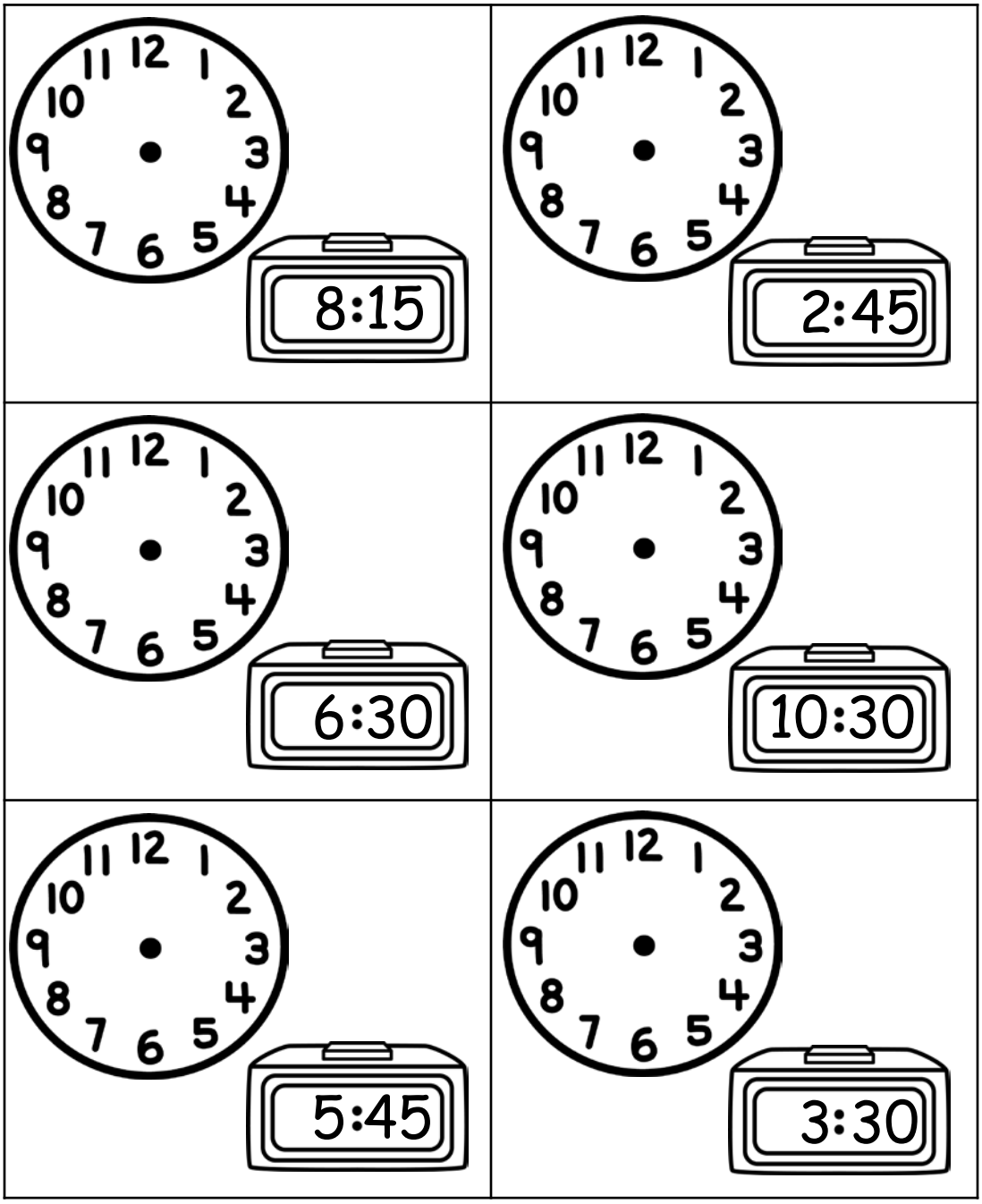

Draw the hands on each clock.

@ www.thecurriculumcorner.com

Name: _____

Time to five minutes

# Telling Time

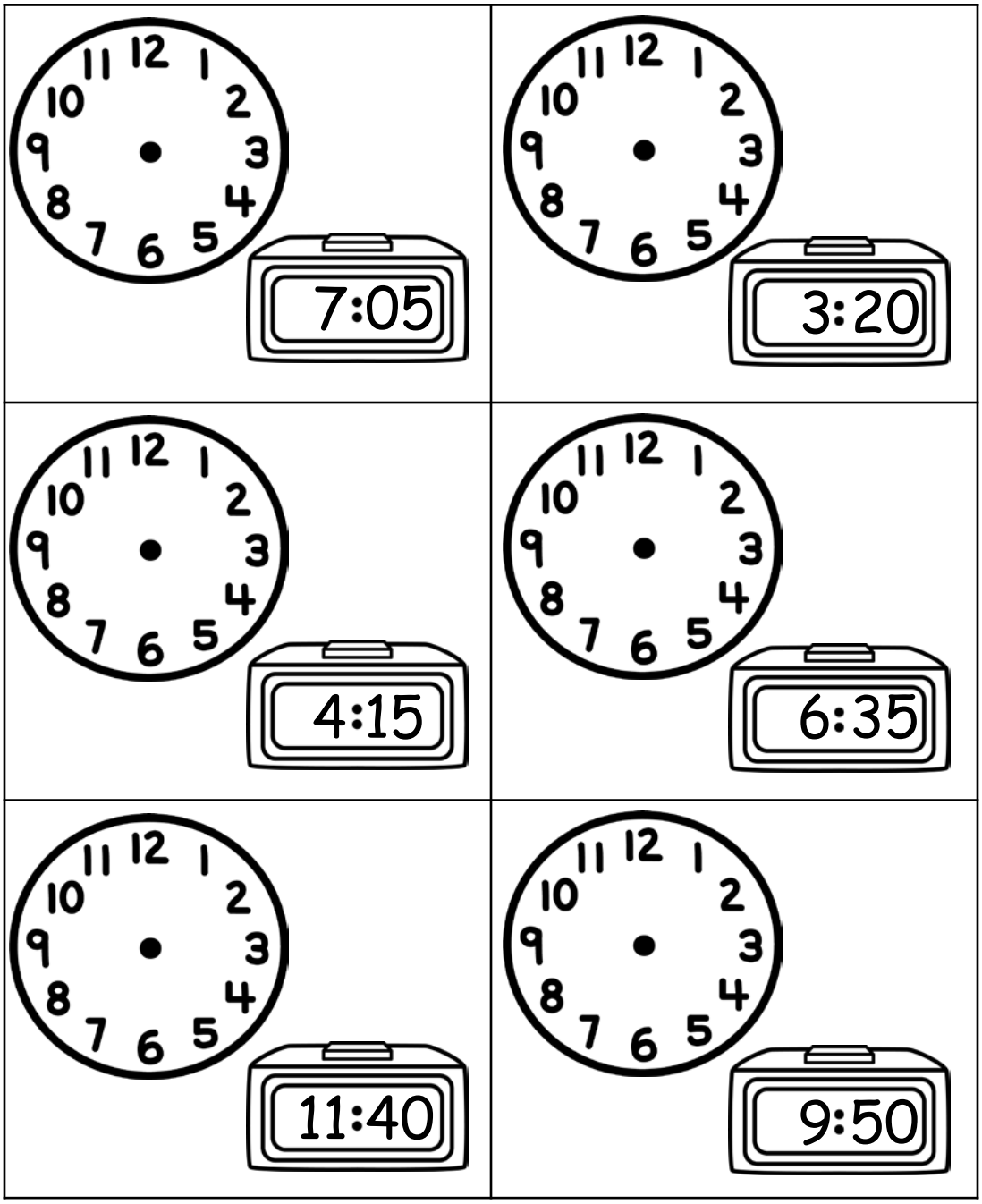

Draw the hands on each clock.

@ www.thecurriculumcorner.com

Name: _____

Time to the minute

# Telling Time

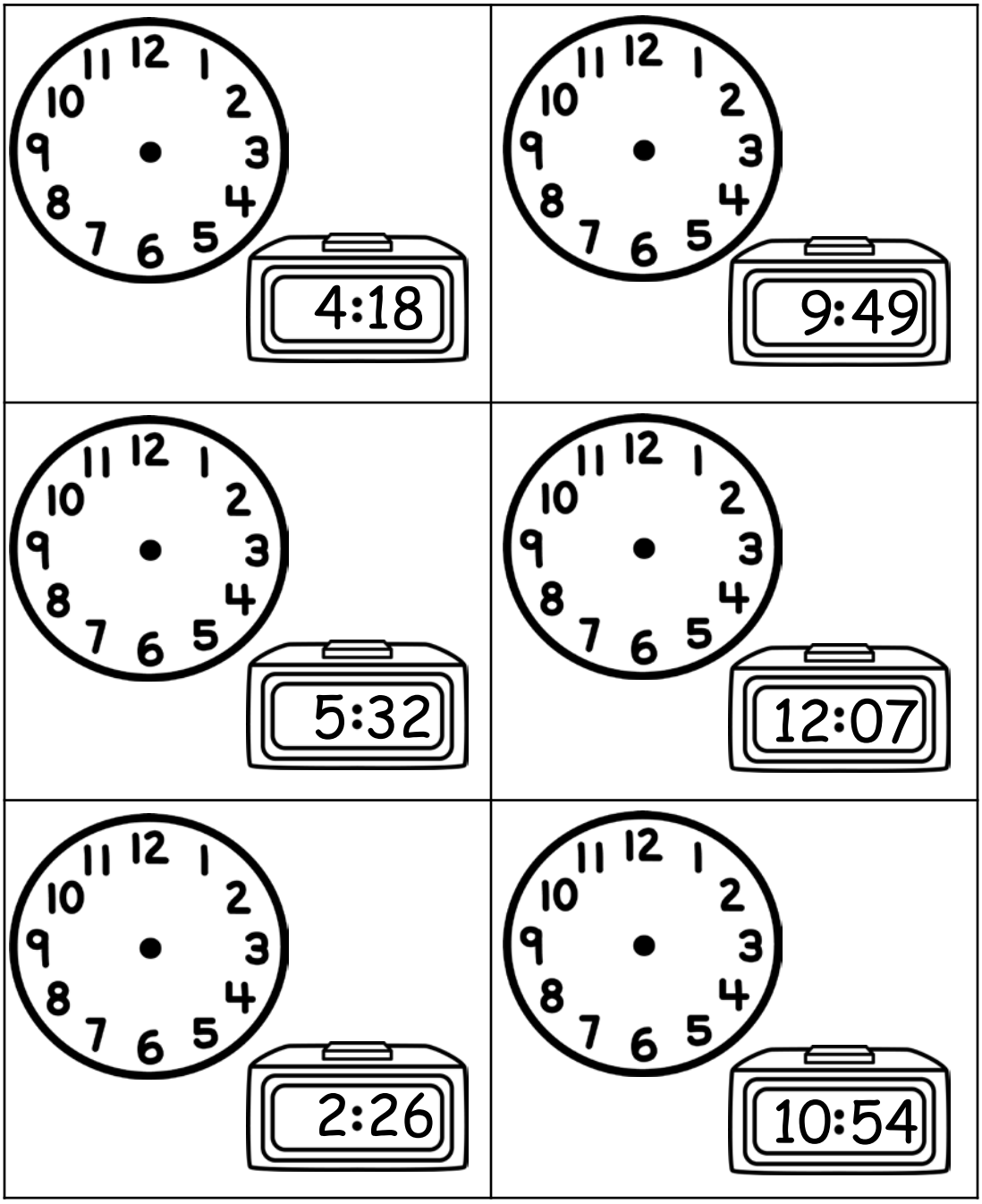

Draw the hands on each clock.

@ www.thecurriculumcorner.com

Name: _____

Time to the half hour

# Telling Time

Draw the hands on each clock.

| | | |
|---|---|---|
| 2:30 | 1:00 | 4:30 |
| 5:30 | 9:00 | 11:30 |
| 7:30 | 8:30 | 3:00 |
| 4:00 | 12:30 | 12:00 |

@ www.thecurriculumcorner.com

Name: _____

Time to fifteen minutes

# Telling Time

Draw the hands on each clock.

| | | |
|---|---|---|
| 6:15 | 1:30 | 9:00 |
| 3:30 | 5:45 | 7:30 |
| 10:15 | 2:45 | 4:15 |
| 4:30 | 8:45 | 12:15 |

@ www.thecurriculumcorner.com

Name: _____

Time to five minutes

# Telling Time

Draw the hands on each clock.

| | | |
|---|---|---|
| 1:05 | 9:35 | 3:20 |
| 7:15 | 11:45 | 4:35 |
| 12:50 | 2:10 | 4:15 |
| 4:30 | 8:45 | 12:15 |

@ www.thecurriculumcorner.com

Name: _____

Time to the minute

# Telling Time

Draw the hands on each clock.

| | | |
|---|---|---|
| 5:12 | 3:24 | 9:47 |
| 8:15 | 11:16 | 1:38 |
| 2:08 | 4:34 | 6:23 |
| 7:57 | 8:41 | 10:07 |

@ www.thecurriculumcorner.com

Name: _____

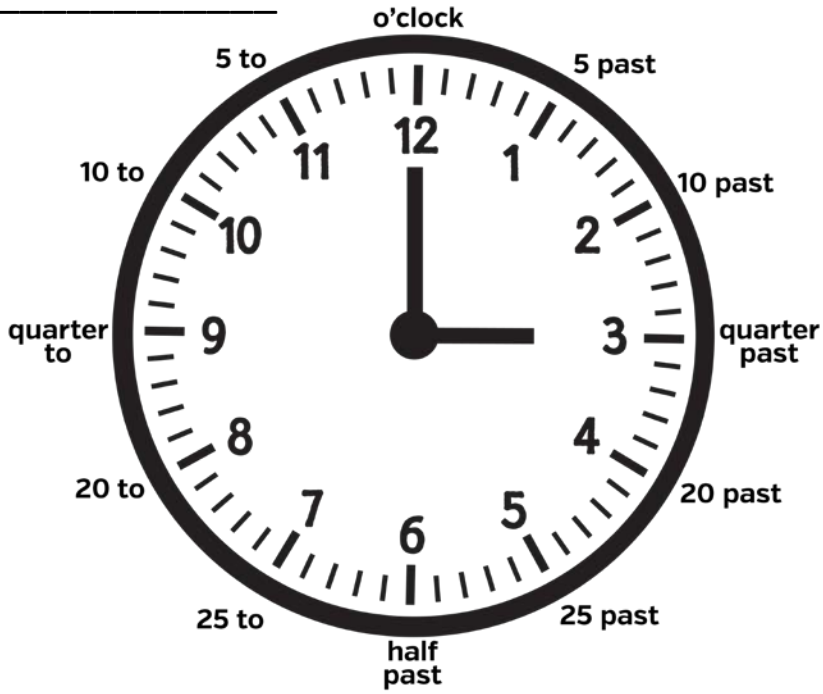


| | |
|---|---|
| 1:15 | |
| 3:45 | |
| 7:30 | |
| 11:45 | |
| 5:00 | |
| 4:15 | |
| 12:30 | |
| 6:15 | |

@ www.thecurriculumcorner.com

Name: _____

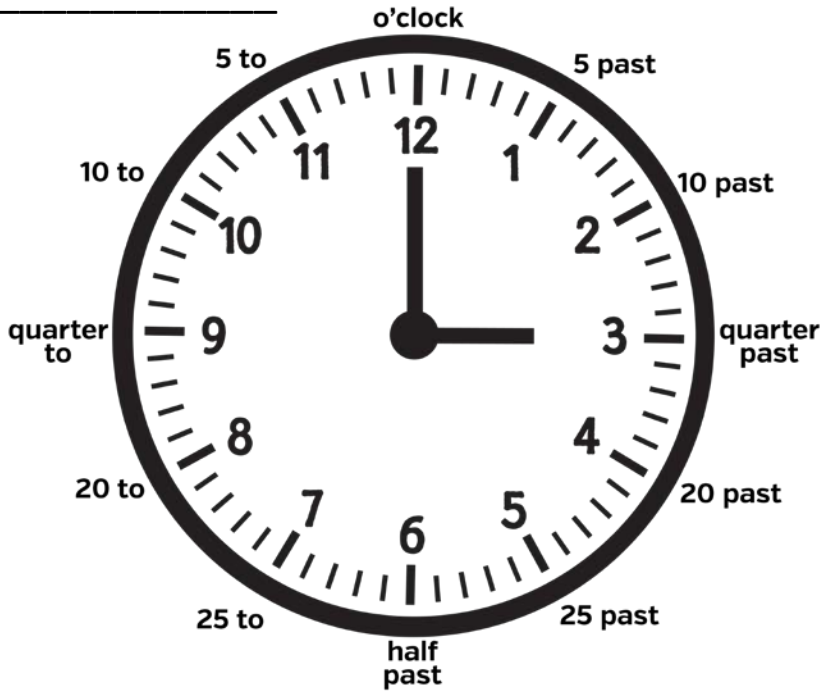


| | |
|---|---|
| 3:20 | |
| 8:50 | |
| 1:10 | |
| 5:40 | |
| 6:30 | |
| 11:15 | |
| 2:25 | |
| 9:05 | |

@ www.thecurriculumcorner.com

Name: _____

Color the box that says the time.

| | |
|---|---|
| 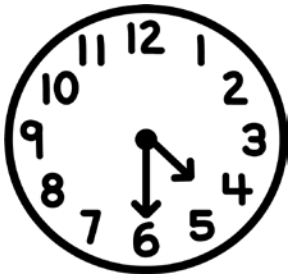 | quarter past 4 |
| | half past 4 |
| | quarter to 4 |

| | |
|---|---|
| 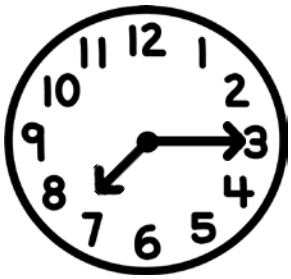 | quarter past 7 |
| | half past 7 |
| | quarter to 7 |

| | |
|---|---|
| 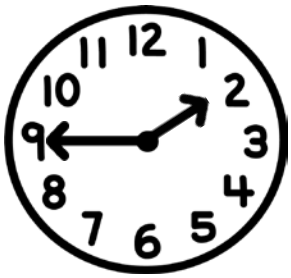 | quarter to 1 |
| | half past 1 |
| | quarter to 2 |

| | |
|---|---|
| 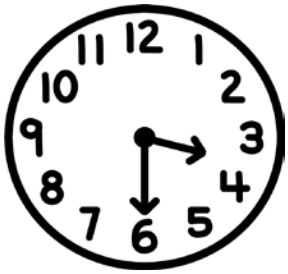 | quarter past 3 |
| | half past 3 |
| | quarter to 3 |

| | |
|---|---|
| 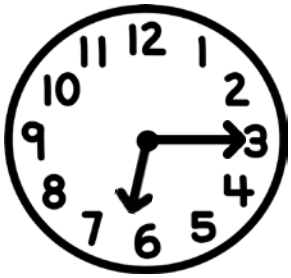 | quarter past 6 |
| | half past 6 |
| | quarter to 6 |

| | |
|---|---|
| 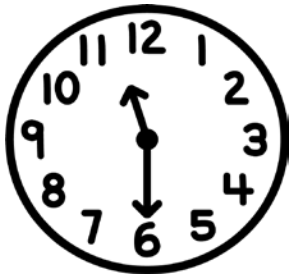 | quarter past 11 |
| | half past 11 |
| | quarter to 11 |

| | |
|---|---|
| 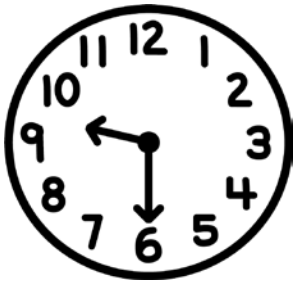 | quarter past 9 |
| | half past 9 |
| | quarter to 9 |

| | |
|---|---|
| 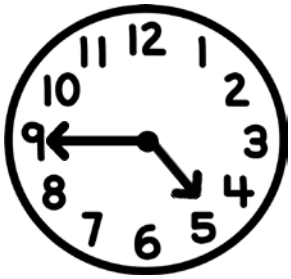 | quarter past 4 |
| | half past 4 |
| | quarter to 5 |

@ www.thecurriculumcorner.com

Name: _____

Color the box that says the time.

| | |
|---|---|
| 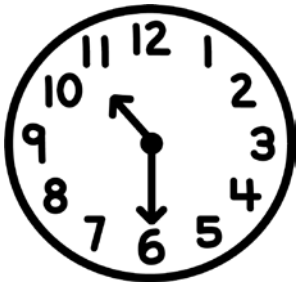 | quarter past 10 |
| | half past 10 |
| | quarter to 10 |

| | |
|---|---|
| 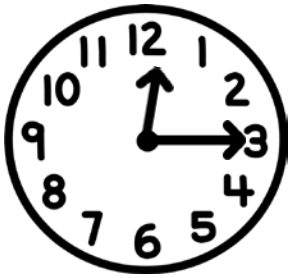 | quarter past 12 |
| | half past 12 |
| | quarter to 12 |

| | |
|---|---|
| 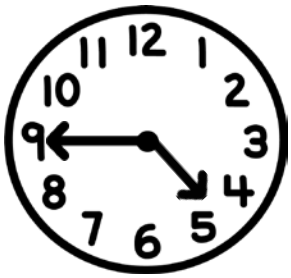 | quarter to 5 |
| | half past 4 |
| | quarter to 4 |

| | |
|---|---|
| 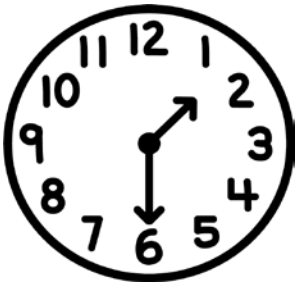 | quarter past 1 |
| | half past 1 |
| | quarter to 1 |

| | |
|---|---|
| 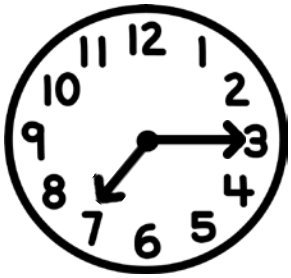 | quarter past 7 |
| | half past 7 |
| | quarter to 7 |

| | |
|---|---|
| 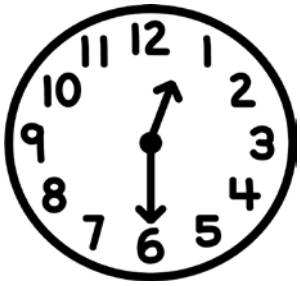 | quarter past 12 |
| | half past 12 |
| | quarter to 12 |

| | |
|---|---|
| 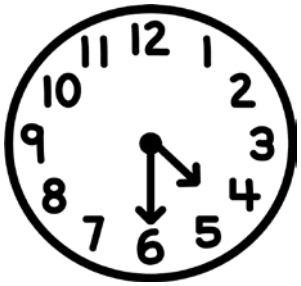 | quarter past 4 |
| | half past 4 |
| | quarter to 4 |

| | |
|---|---|
| 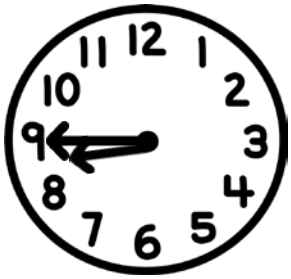 | quarter past 8 |
| | half past 8 |
| | quarter to 9 |

@ www.thecurriculumcorner.com

Name: _____

Color each box using the code.

| | | |
|---|---|---|
| quarter to 3<br>red | 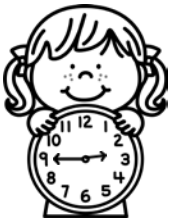 | 9:30 |
| quarter after 8<br>orange | 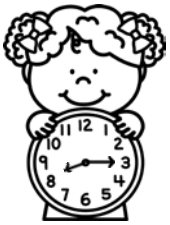 | 11:30 |
| half past 9<br>yellow | 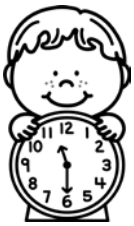 | 2:45 |
| quarter to 4<br>green | 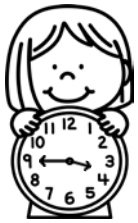 | 6:15 |
| half past 11<br>blue | 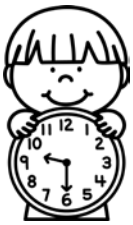 | 8:15 |
| quarter after 6<br>purple | 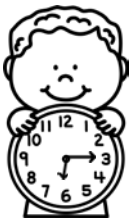 | 3:45 |

@ www.thecurriculumcorner.com

Name: _____

Color each box using the code.

| | | |
|---|---|---|
| half past 8<br>red | 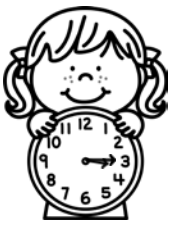 | 10:30 |
| quarter to 4<br>orange | 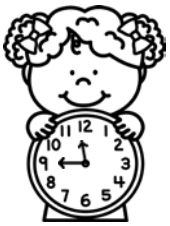 | 3:45 |
| half past 10<br>yellow | 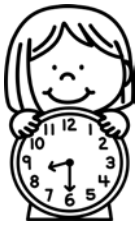 | 11:45 |
| quarter after 3<br>green | 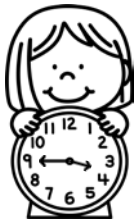 | 3:15 |
| half past 6<br>blue | 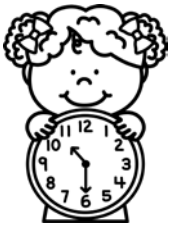 | 8:30 |
| quarter to 12<br>purple | 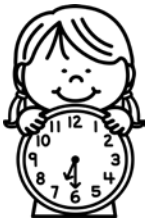 | 6:30 |

@ www.thecurriculumcorner.com

Name: _____

Follow the path. Start with 12:00 and count by 15 minutes.

| | | | | | |
|---|---|---|---|---|---|
| *start here 12:00 | quarter after 12 | 12:30 | 1:00 | 1:45 | 3:00 |
| 12 | 1:00 | quarter to 1 | 2:00 | 3:15 | quarter after 3 |
| half past 3 | 1:15 | 1:30 | quarter after 2 | 4:30 | 4 o'clock |
| quarter after 2 | 2:00 | quarter to 2 | 3:30 | quarter to 4 | 4:00 |
| half past 2 | 2:45 | 3 o'clock | 3:15 | half past 4 | 4:15 |
| 5:45 | 5:30 | quarter after 5 | 5:00 | 4:45 | 7 o'clock |
| 6 o'clock | 8:00 | 8:30 | 7:15 | half past 7 | quarter to 8 |
| quarter after 6 | 6:30 | quarter to 7 | 7:00 | 6:00 | 8:00 *end here |

@ www.thecurriculumcorner.com

Name: _____

Follow the path. Start with 12:00 and count by 15 minutes.

| | | | | | |
|---|---|---|---|---|---|
| *start here 4:00 | 4:30 | 7 o'clock | 8:15 | 6:30 | quarter til 8 |
| quarter after 4 | 6:00 | quarter after 5 | half past 5 | 5:45 | 6:30 |
| 4:30 | 4:45 | 5 o'clock | 7:00 | 6:00 | 8 o'clock |
| 7:15 | 7:00 | quarter to 7 | 6:30 | 6:15 | quarter after 7 |
| half past 7 | 7:45 | 8:00 | quarter after 8 | half past 8 | 9 o'clock |
| 8:15 | 10:30 | 9:15 | 9:00 | quarter til 9 | 10:00 |
| half past 10 | 9:45 | 9:30 | 8:00 | 9:30 | half past 9 |
| 11:00 | 10 o'clock | quarter after 10 | 10:30 | quarter to 11 | 11:00 *end here |

@ www.thecurriculumcorner.com

Name: _____

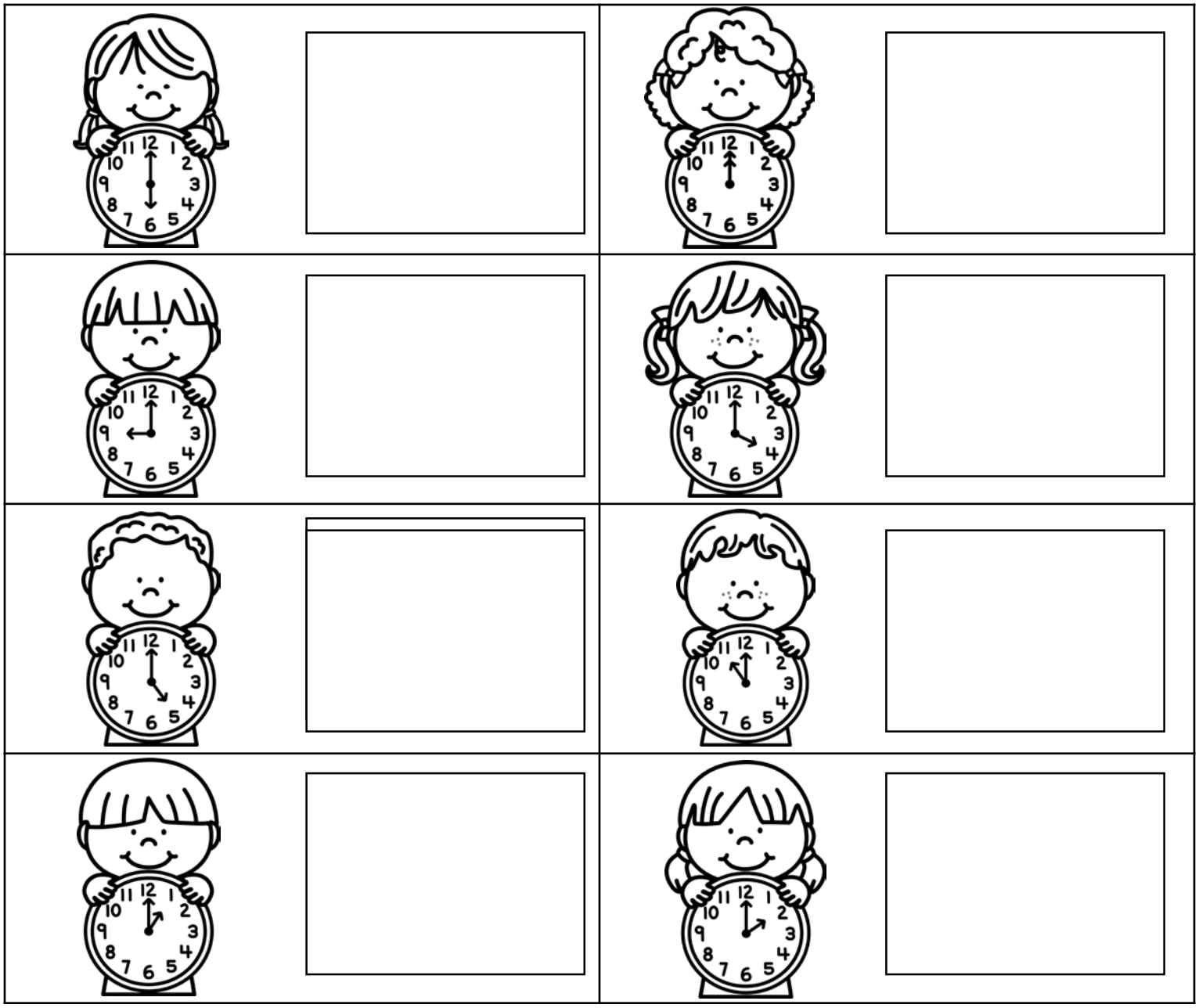

Cut and glue the times.

@ www.thecurriculumcorner.com

| | | | |
|---|---|---|---|
| 2:00 | 4:00 | 11:00 | 12:00 |
| 9:00 | 5:00 | 6:00 | 1:00 |

Name: _____

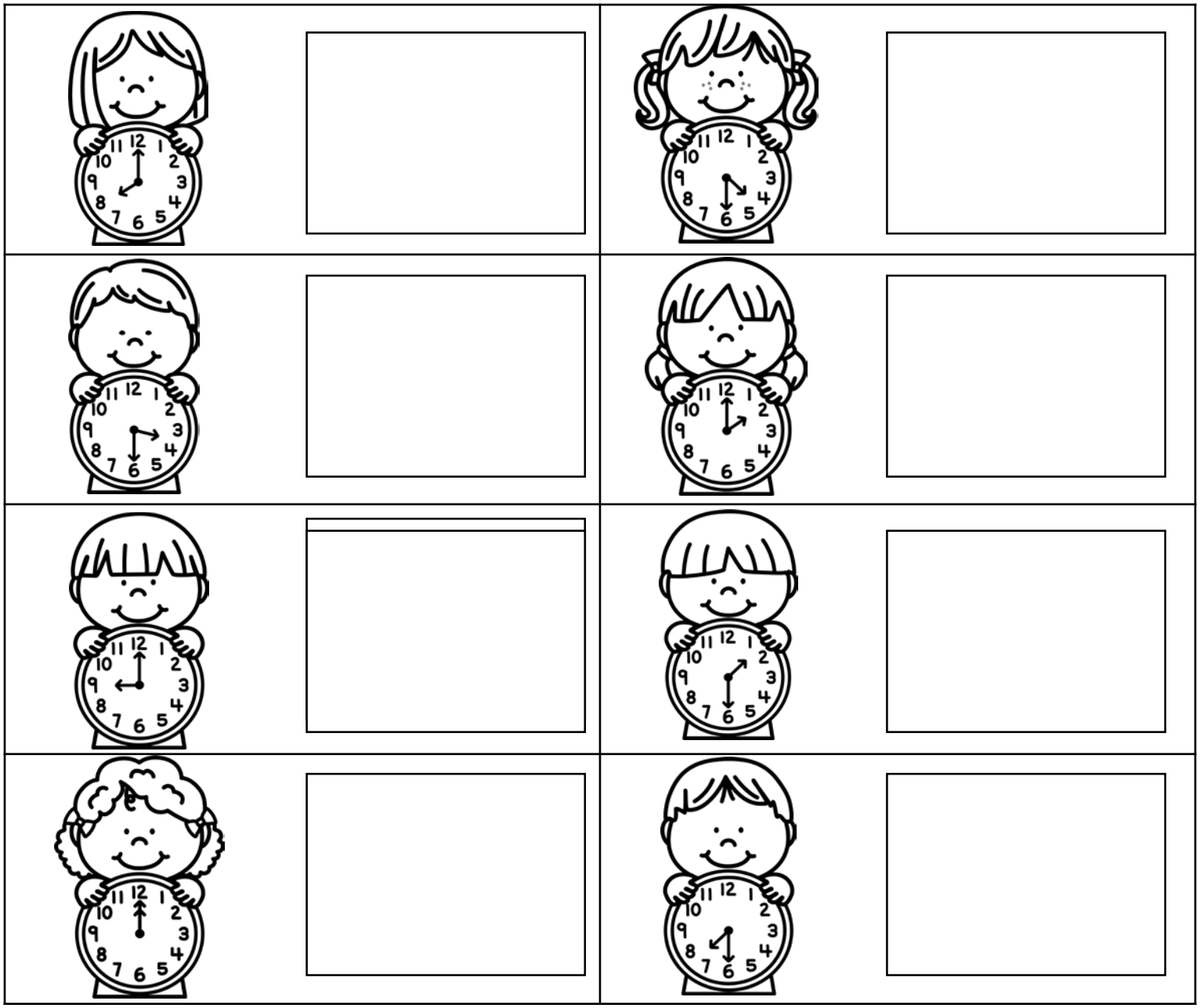

Cut and glue the times.

@ www.thecurriculumcorner.com

| | | | |
|---|---|---|---|
| 3:30 | 9:00 | 2:00 | 7:30 |
| 8:00 | 1:30 | 12:00 | 4:30 |

Name: _____

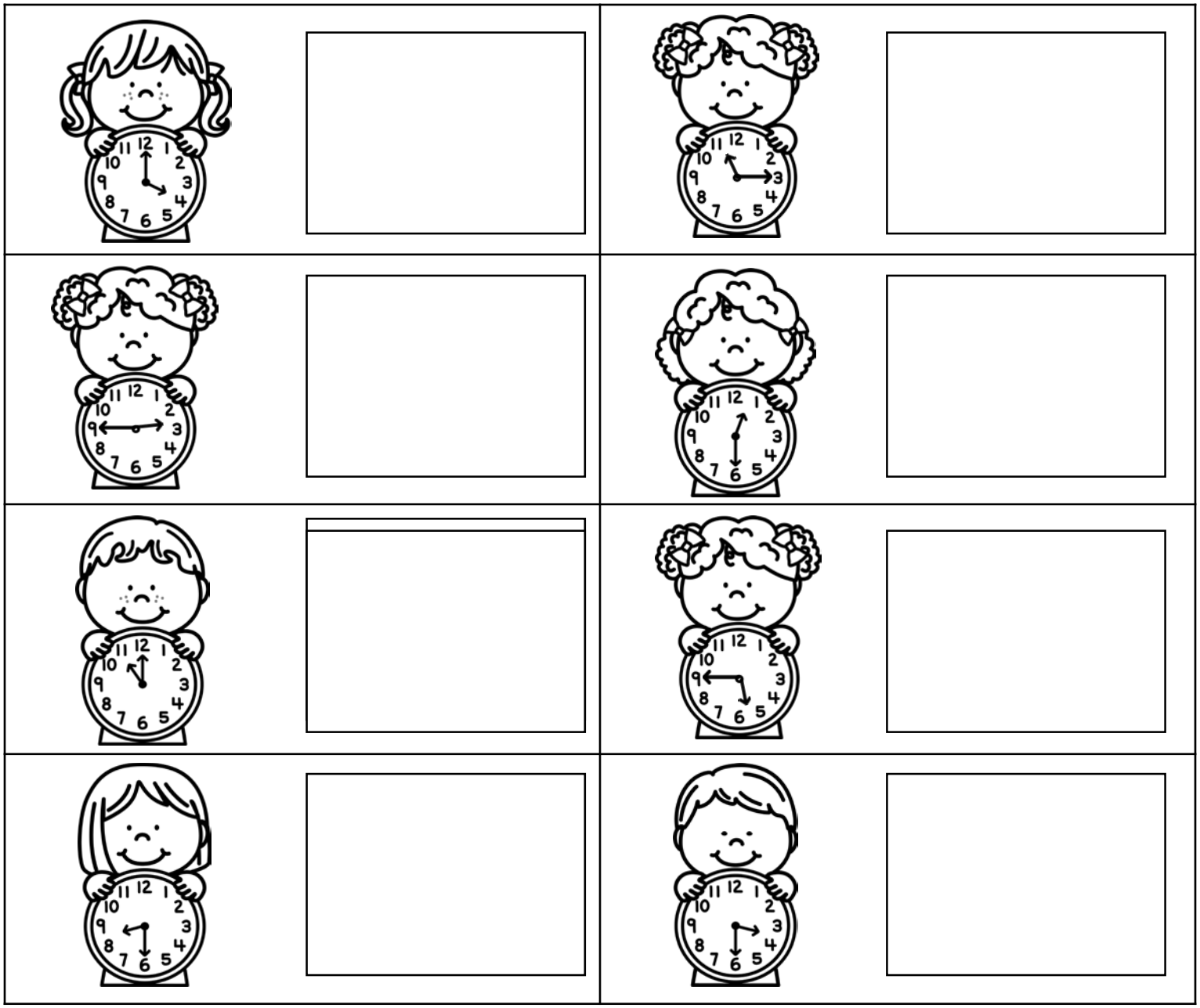

Cut and glue the times.

@ www.thecurriculumcorner.com

| | | | |
|---|---|---|---|
| 8:30 | 5:45 | 11:00 | 12:30 |
| 11:15 | 4:00 | 2:45 | 3:30 |

Name: _____

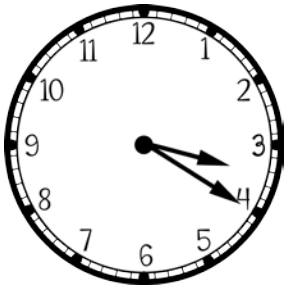

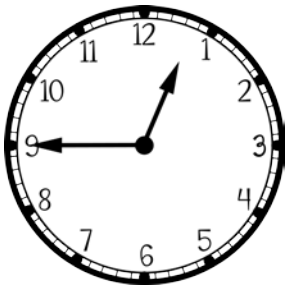

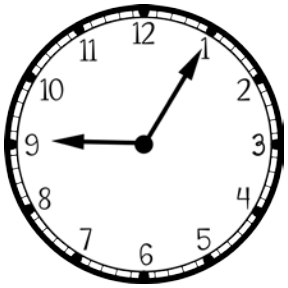

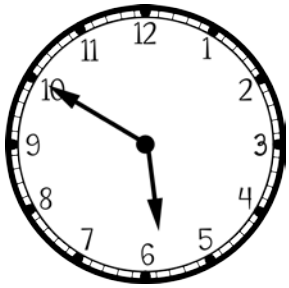

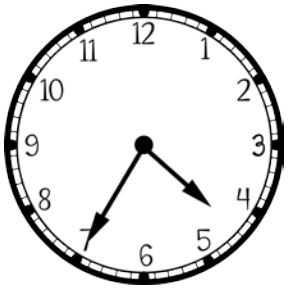

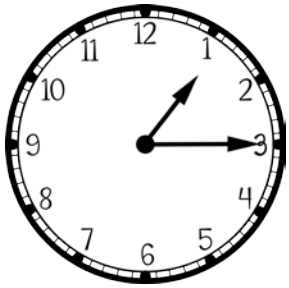

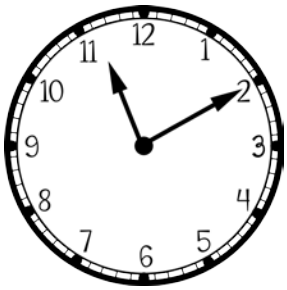

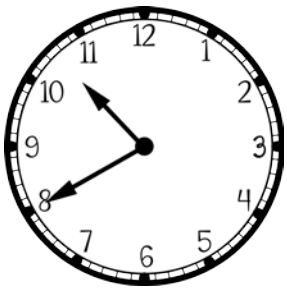

Cut and glue the times.

@ www.thecurriculumcorner.com

| | | | |
|---|---|---|---|
| 1:15 | 3:20 | 11:10 | 9:05 |
| 5:50 | 10:40 | 4:35 | 12:45 |

Name: _____

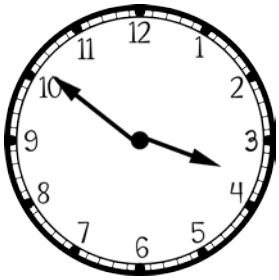

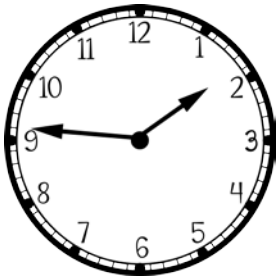

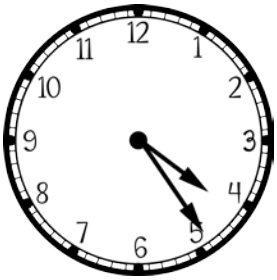

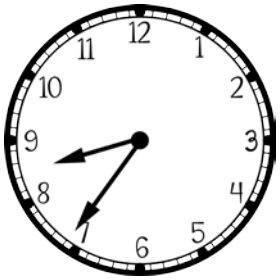

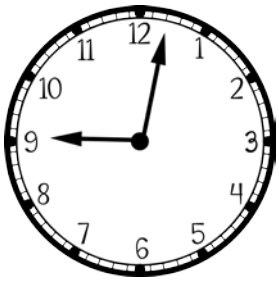

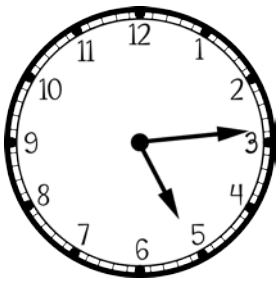

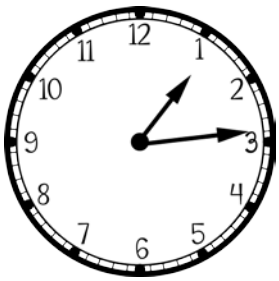

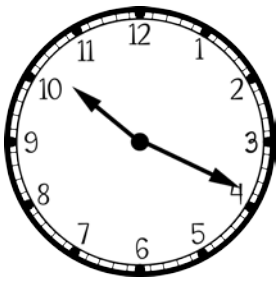

Cut and glue the times.

@ www.thecurriculumcorner.com

| | | | |
|---|---|---|---|
| 5:14 | 3:51 | 1:14 | 1:46 |
| 4:24 | 10:19 | 8:36 | 9:02 |

Name: _____

# Getting ready for our picnic!

| | | |
|---|---|---|
| 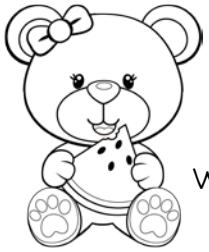 9:15 I cut the watermelon. | 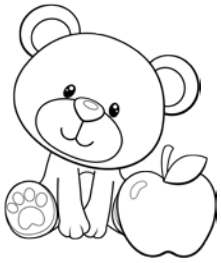 9:30 I washed the apples. | 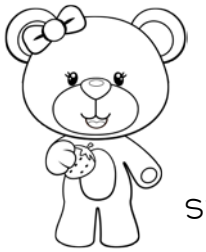 9:35 I washed the strawberries. |
| 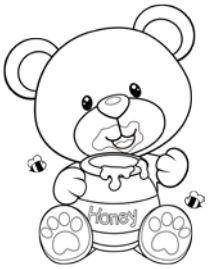 9:40 I got the honey ready. | 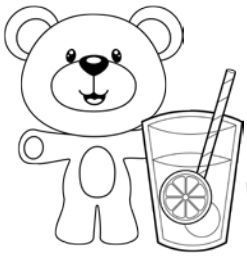 9:40 I made the lemonade. | 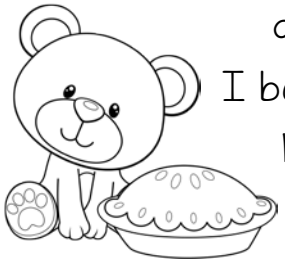 9:55 I baked a pie. |

| | |
|---|---|
| Show the clock when the pie was baked. 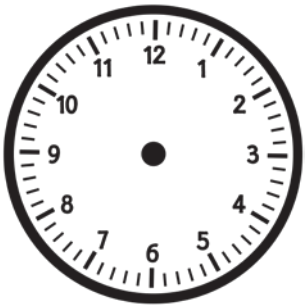 | Show the clock when the watermelon was being cut 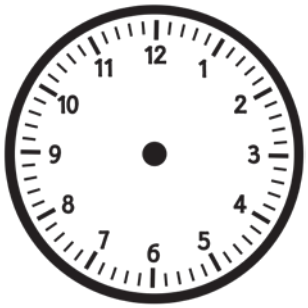 |
| Show the clock when the apples were being washed. 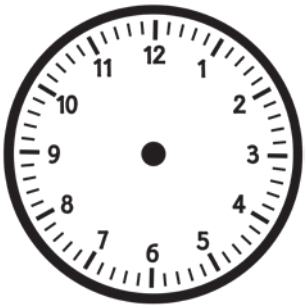 | Show the clock when the lemonade was being made. 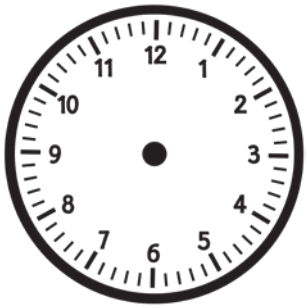 |

@ www.thecurriculumcorner.com

Name: _____

# Time to feed the animals!

| | | |
|---|---|---|
| monkeys 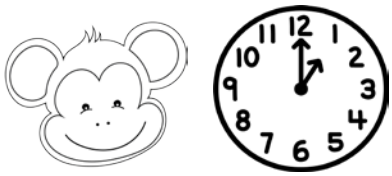 | elephants 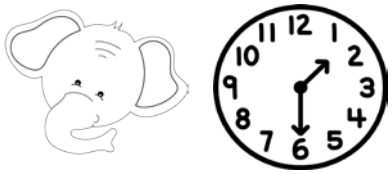 | zebras 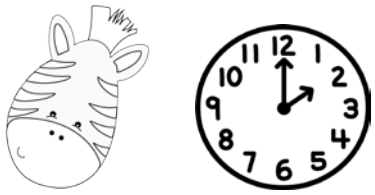 |
| giraffes 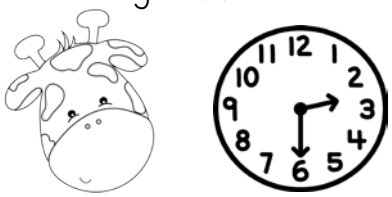 | lions 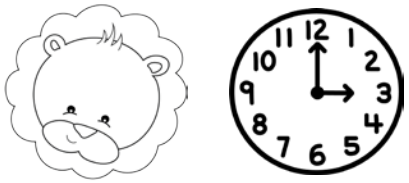 | hippos 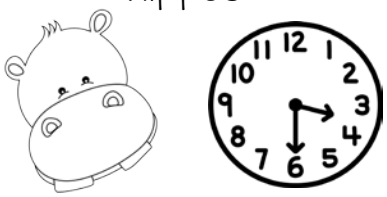 |

| | |
|---|---|
| What time were the elephants fed? | |
| Who was fed first? | |
| What time were the giraffes fed? | |
| What time were the lions fed? | |
| What time were the zebras fed? | |
| Who was fed last? | |

@ www.thecurriculumcorner.com

Name: _____

# Helping around the house!

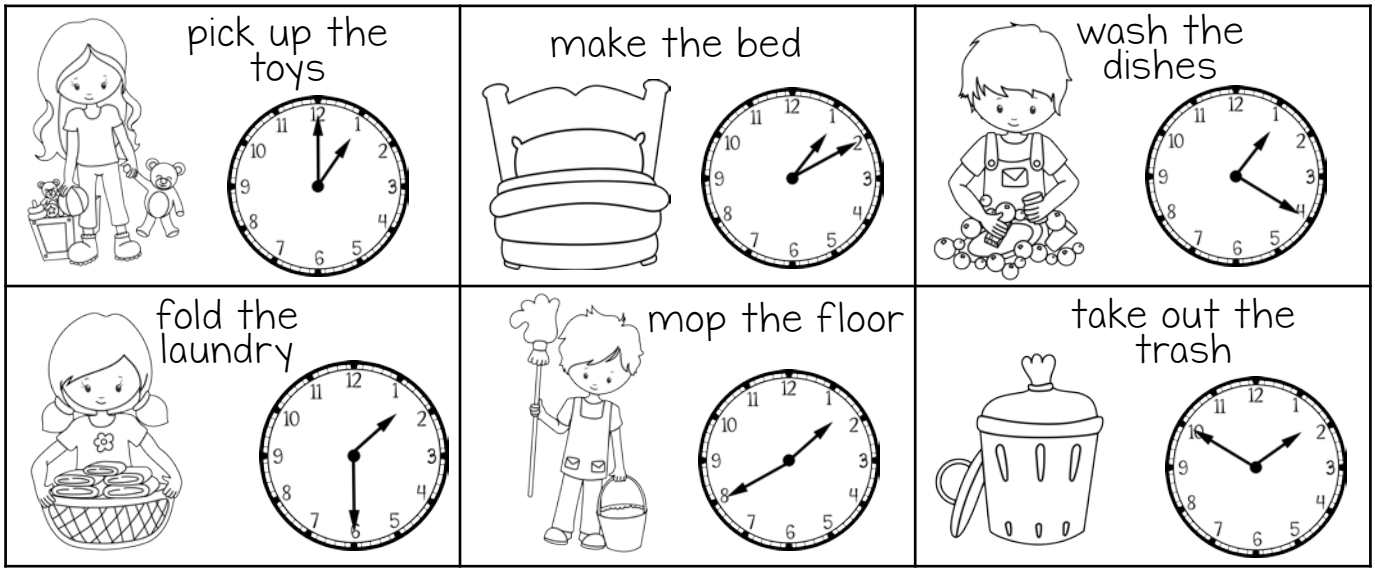


| | |
|---|---|
| What time was the bed made? | |
| What was the first chore? | |
| What time was the floor mopped? | |
| What time were the dishes washed? | |
| What was the last chore? | |
| What chore was done after the laundry was folded? | |

@ www.thecurriculumcorner.com