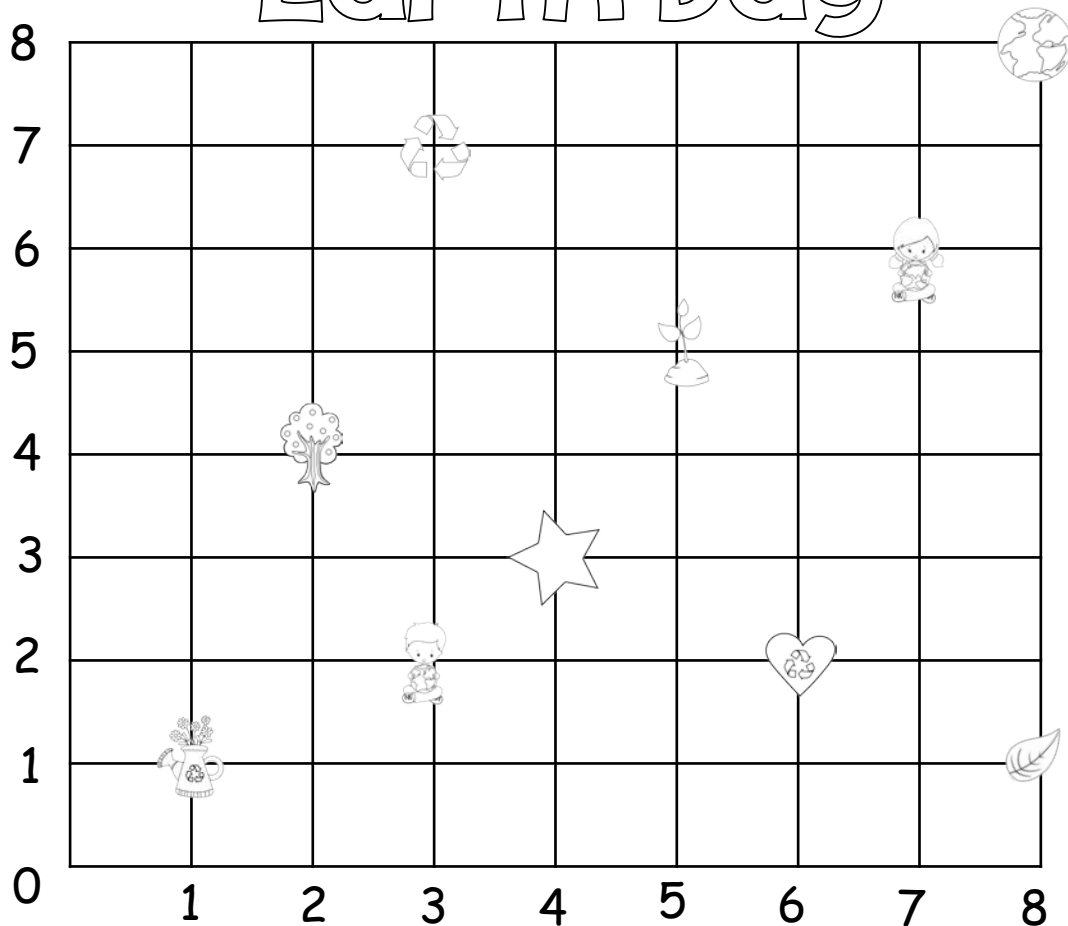




Name: _____


Ordered Pairs Earth Day





Identify the location of each picture by writing the ordered pair.


1.  = (____, ____)


2.  = (____, ____)


3.  = (____, ____)


4.  = (____, ____)


5.  = (____, ____)

6.  = (____, ____)

7.  = (____, ____)


8.  = (____, ____)

9.  = (____, ____)


10.  = (____, ____)


Name: _____


Ordered Pairs Gardening





Identify the location of each picture by writing the ordered pair.


1.  = (____, ____)


2.  = (____, ____)


3.  = (____, ____)


4.  = (____, ____)


5.  = (____, ____)

6.  = (____, ____)

7.  = (____, ____)

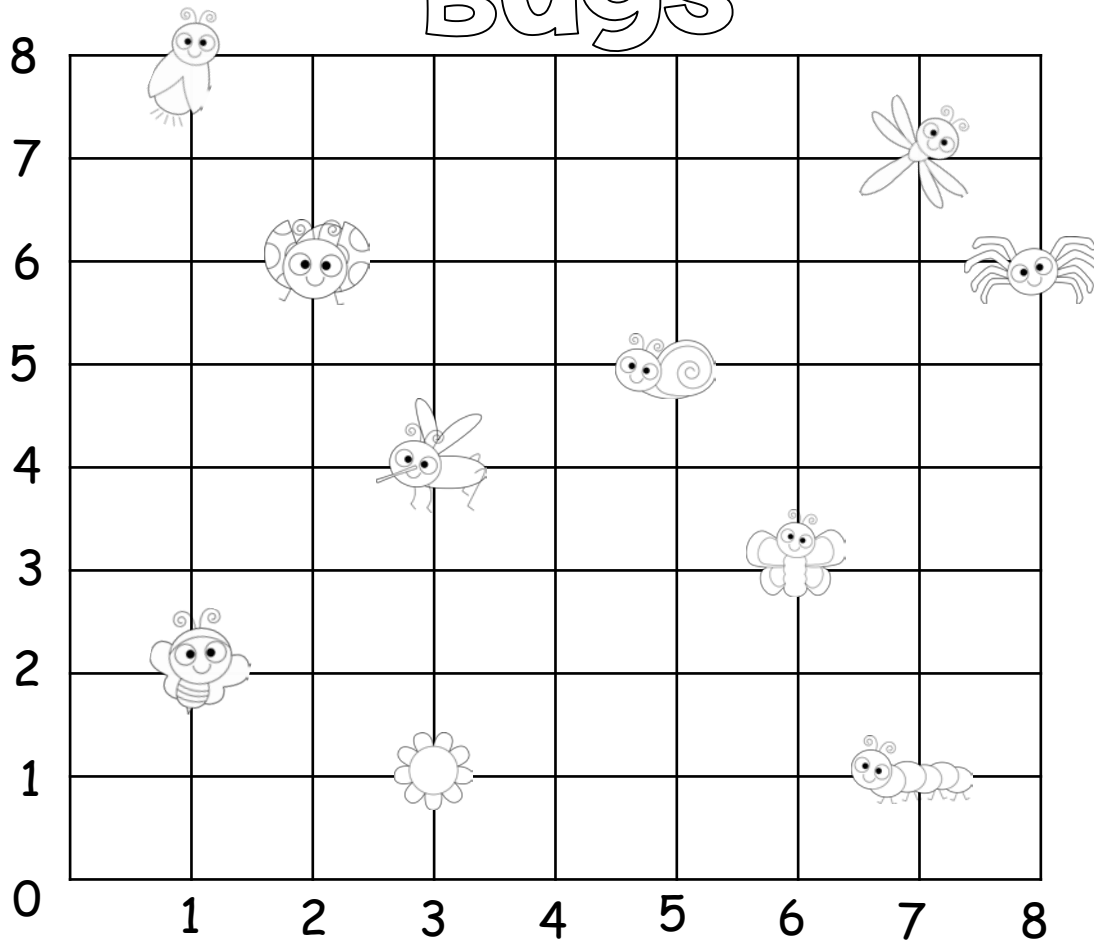
8.  = (____, ____)

9.  = (____, ____)


10.  = (____, ____)


Name: _____


Ordered Pairs BUGS





Identify the location of each picture by writing the ordered pair.


1.  = (_____, _____)


2.  = (_____, _____)


3.  = (_____, _____)


4.  = (_____, _____)


5.  = (_____, _____)

6.  = (_____, _____)

7.  = (_____, _____)

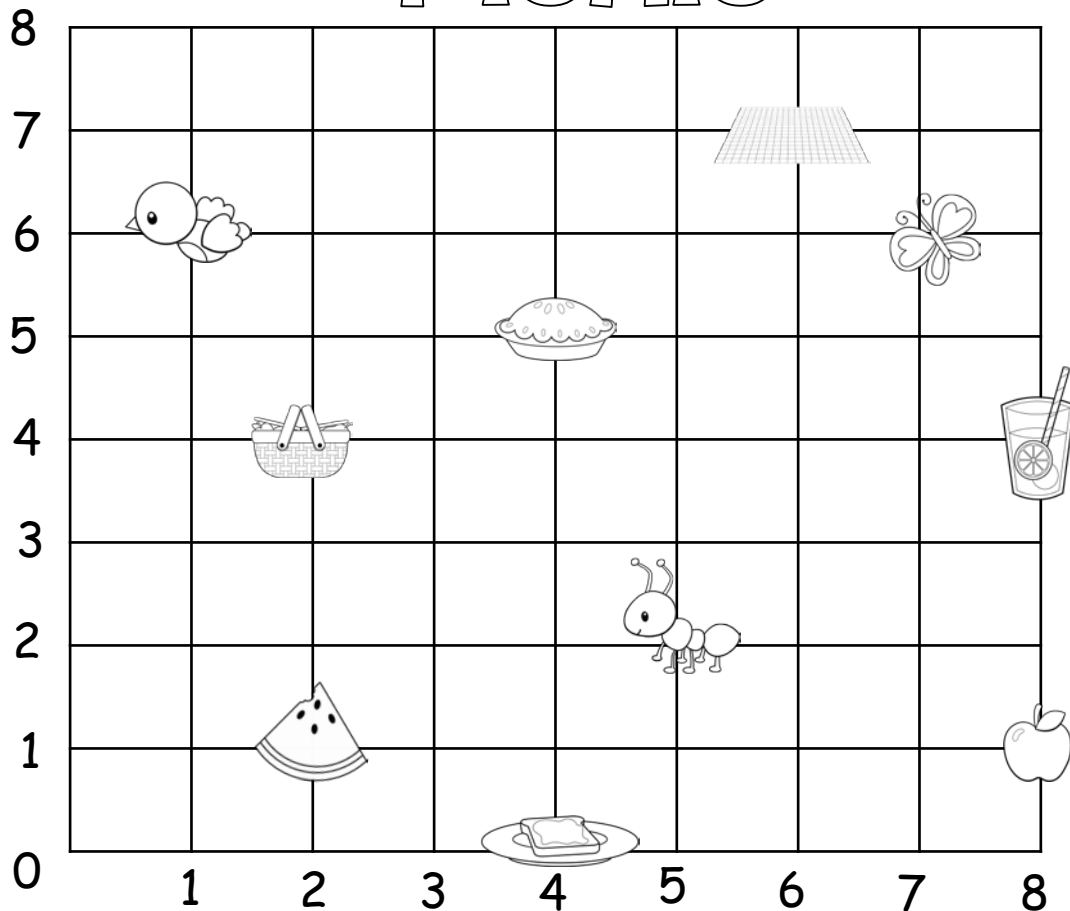
8.  = (_____, _____)

9.  = (_____, _____)


10.  = (_____, _____)


Name: _____


Ordered Pairs picnic





Identify the location of each picture by writing the ordered pair.


1.  = (____, ____)


2.  = (____, ____)


3.  = (____, ____)


4.  = (____, ____)


5.  = (____, ____)

6.  = (____, ____)

7.  = (____, ____)

8.  = (____, ____)

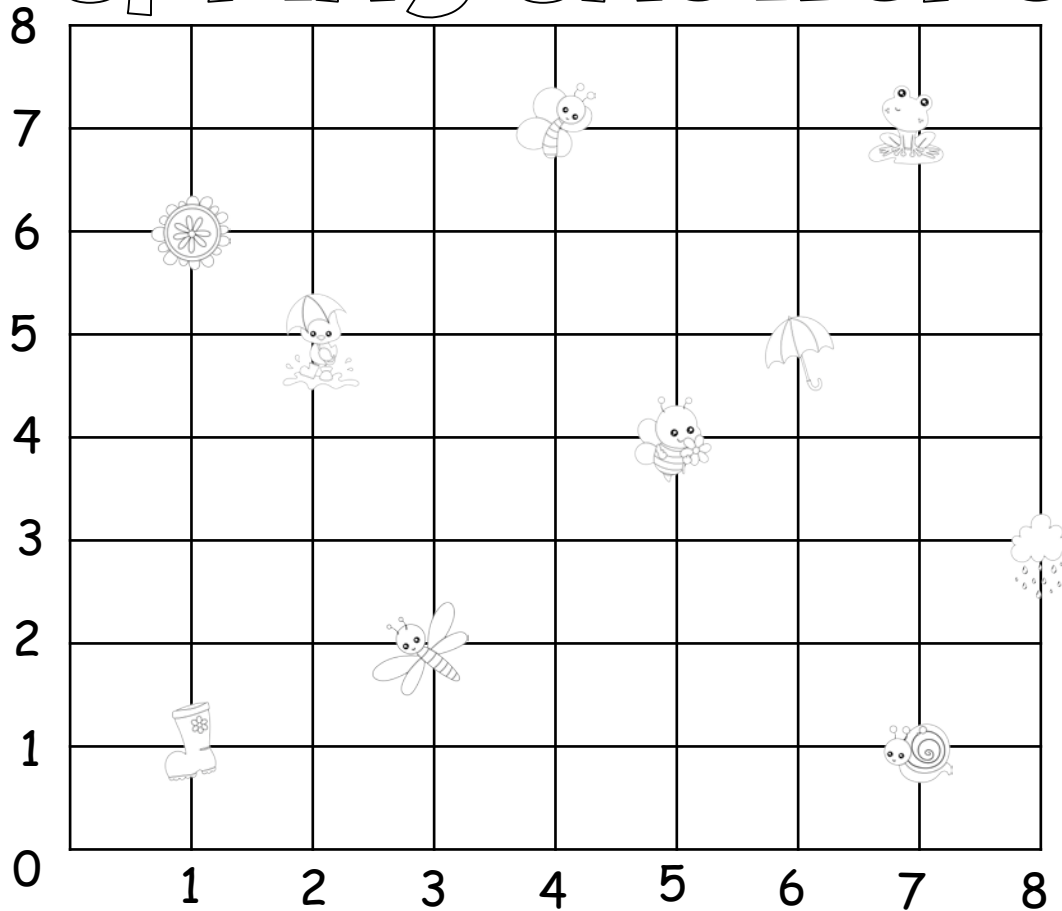
9.  = (____, ____)

10.  = (____, ____)

Name: _____

Ordered Pairs

Spring Showers



Identify the location of each picture by writing the ordered pair.

1. = (_____, _____)

2. = (_____, _____)

3. = (_____, _____)

4. = (_____, _____)

5. = (_____, _____)

6. = (_____, _____)

7. = (_____, _____)

8. = (_____, _____)

9. = (_____, _____)

10. = (_____, _____)