1. Ella went to the store to buy cupcakes for the spring carnival. Each dozen cupcakes cost $8. How much were 14 dozen?

2. We bought 9 cherry pies. We cut each pie into 8 pieces for the party. How many slices did we have?

3. We needed 84 feet of rope to make our gardening space. The rope was cut into 12 feet pieces. How many pieces did we need?

4. Raymond worked for 6 hours today. Each hour he planted 14 trees. How many trees did he plant altogether?

5. You have 104 grapes. You want to share them with your group of 8 friends. How many will you give each friend?

6. You are reading a book with 152 pages. You want to finish the book in 8 days. How many pages will you read each day?

7. There are 105 jelly beans. You are giving them to your 7 friends. How many will each friend get?

8. We had a collection of 78 pairs of gardening gloves. for our Earth Day work. We had 6 classes working in the garden at a time. How many pairs of gloves did each class have to use?

9. My family made cookies for the teachers in our school. We gave each teacher 3 cookies. We made 51 cookies. How many teachers are in our school?

10. Leo practiced his fluency by reading 8 pages out loud each evening. He did this for 14 days. How many pages did he read altogether?

11. The students in fourth grade planted 64 tulips this spring. There are 4 fourth grade classes. How many did each class plant?

12. My teacher has 104 gumdrops to share with our class. We have 26 students. If she wants each student to get an equal amount, how many gumdrops will each student get?

13. We collected 72 little trees to plant at the school, library and park. We wanted to plant an equal number at each place. How many will we plant at each place?

14. On our walk we saw 13 nests. Each nest had 6 eggs. How many eggs did we see altogether?

15. Our library ordered 395 new books. The books will be sent in 5 equal shipments. How many books will be in each shipment?

16. The festival we went to sold lemonade. They said that they had sold 452 cups of lemonade over 4 days. If they sold the same number each day, how many cups did they sell each day?

17. Reese earned $84 this weekend helping families in their gardens. She helped 7 families. If each family paid her the same amount, how much did each family pay her?

18. The entire fourth grade went on a field trip. There are 105 students. My teacher needed there to be exactly 7 students in each group. How many groups will there be?

19. At the spring party, parents wanted to give each child a treat bag with candy. The parents had 187 pieces of candy. They needed to make 23 treat bags. How many pieces of candy were left over?

20. The class was making bird feeders to sell at the festival. Each child made 6. There were 23 children in the class. How many bird feeders did they make altogether?

21. Brandy baked 26 muffins for the party . Xavier baked twice as many. How many did they bake altogether?

22. We planted seeds in the garden. There were 8 of us. We each planted 21 seeds. How many did we plant altogether?

23. We rode our bikes down the hill over and over yesterday. There were 8 kids in our group. 7 kids went down the hill 11 times. The other kid went down the hill 12 times. How many times did we ride down the hill altogether?

24. Our class baked cookies to give to helpers in our school. We made 113 cookies. If we want to give each helper exactly 6 cookies, how many helpers will we be giving cookies to? How many cookies will be left?

Name: _____

Spring Problem Solving

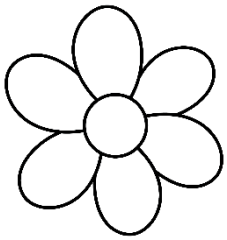

1.	2.	3.
4.	5.	6.
7.	8.	9.
10.	11.	12.

© www.thecurriculumcorner.com

Spring Problem Solving

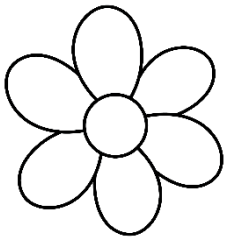

13.	14.	15.
16.	17.	18.
19.	20.	21.
22.	23.	24.

© www.thecurriculumcorner.com

ANSWER KEY

1. $112	2. 72 slices	3. 7 pieces
4. 84 trees	5. 13 grapes	6. 19 pages
7. 15 jelly beans	8. 13 pairs	9. 17 teachers
10. 112 pages	11. 78 eggs	12. 4 gumdrops

© www.thecurriculumcorner.com

ANSWER KEY

13. 24 trees	14. 78 eggs	15. 79 books
16. 113 cups	17. $12	18. 15 groups
19. 3 pieces left	20. 138 bird feeders	21. 78 muffins
22. 168 seeds	23. 89 times	24. 5 cookies

© www.thecurriculumcorner.com