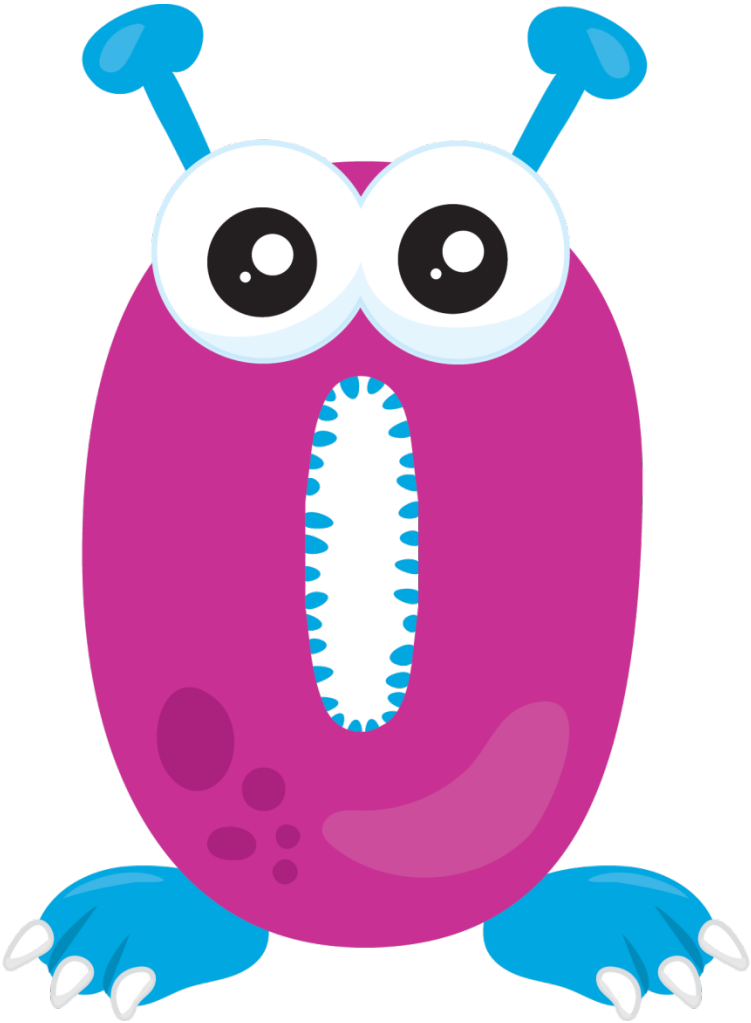

zero	

© www.thecurriculumcorner.com

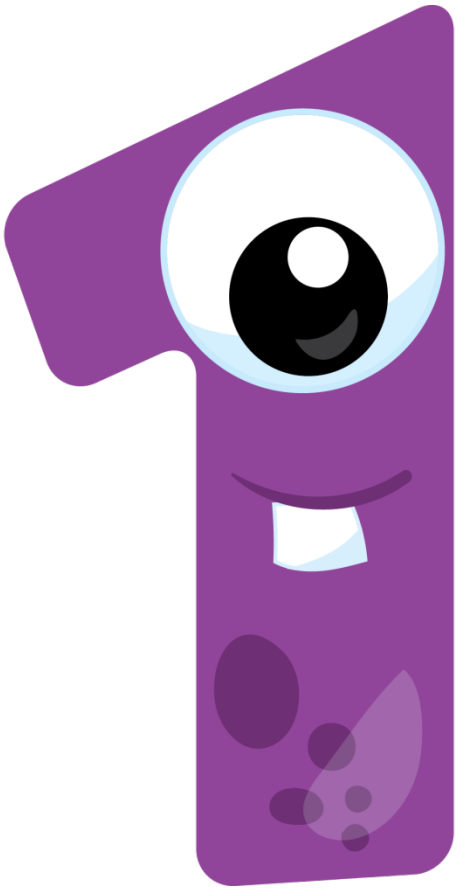

one	•

© www.thecurriculumcorner.com

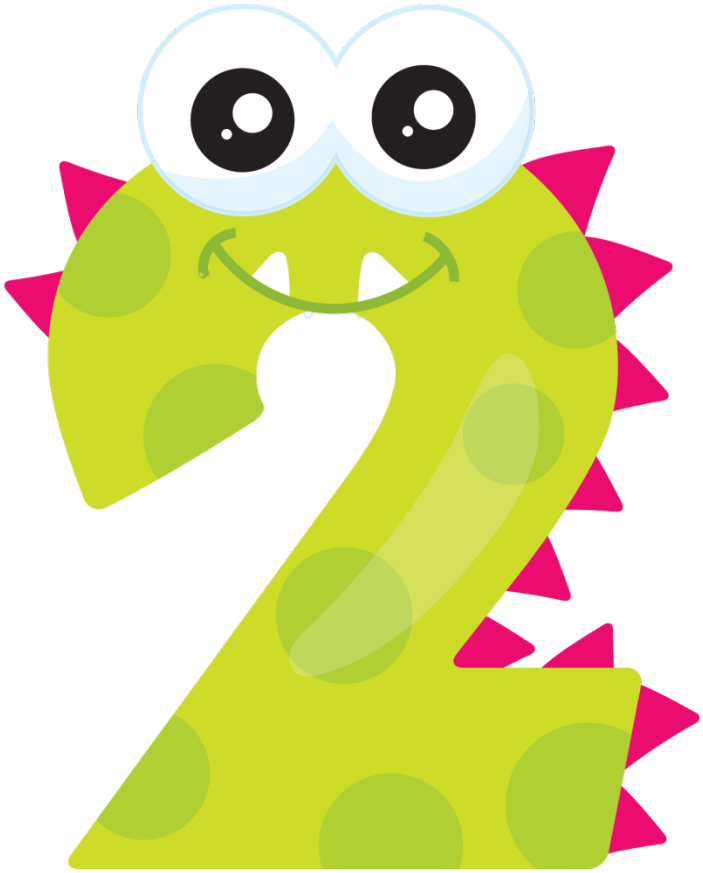

two	

© www.thecurriculumcorner.com

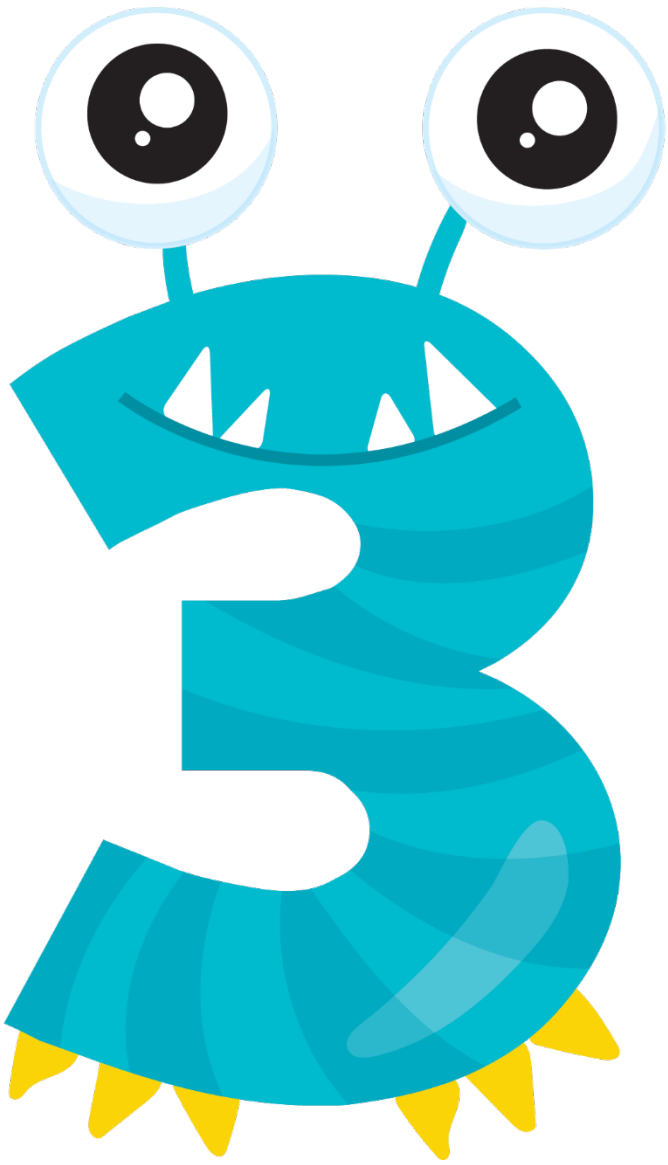

three

© www.thecurriculumcorner.com

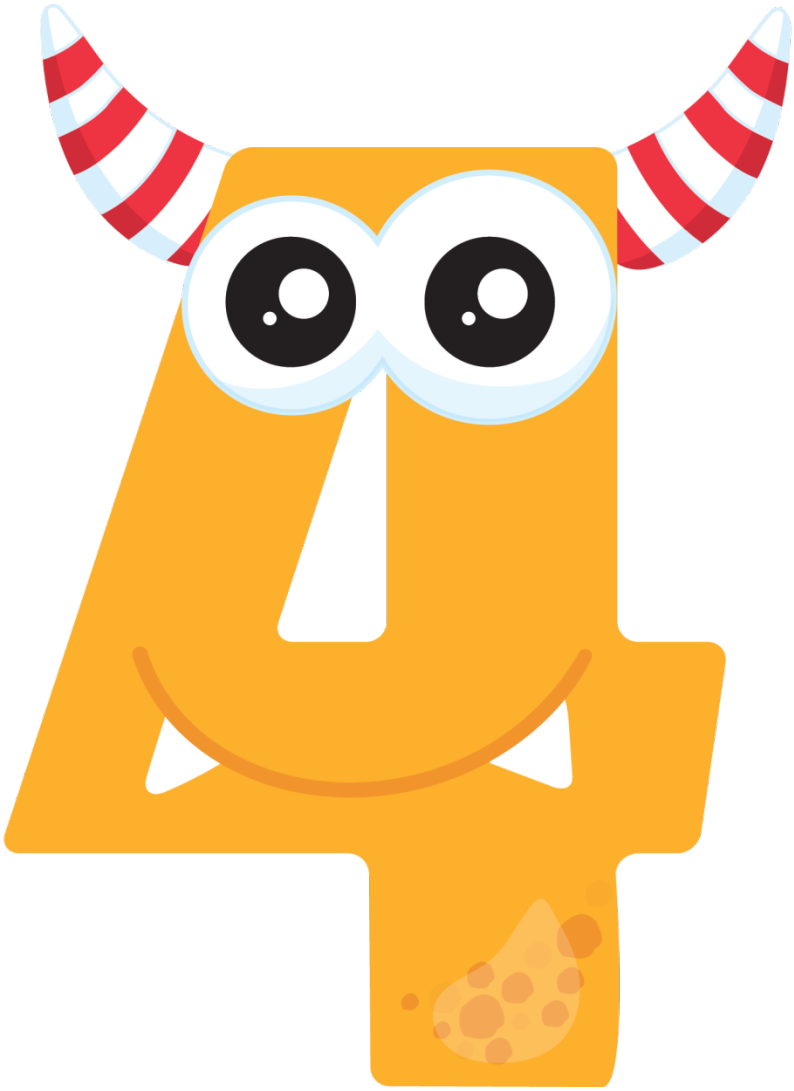

four	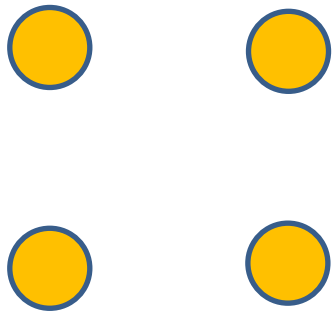

© www.thecurriculumcorner.com

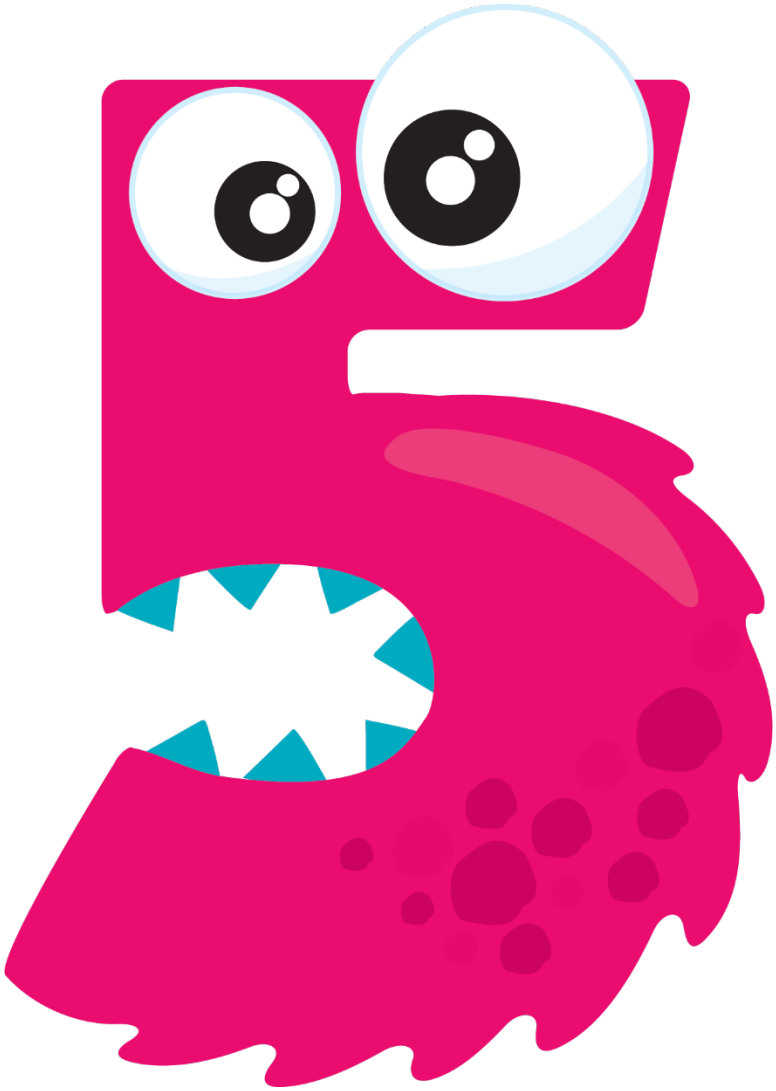

five

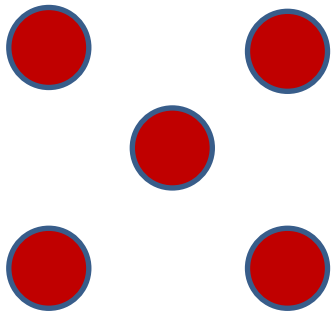

© www.thecurriculumcorner.com

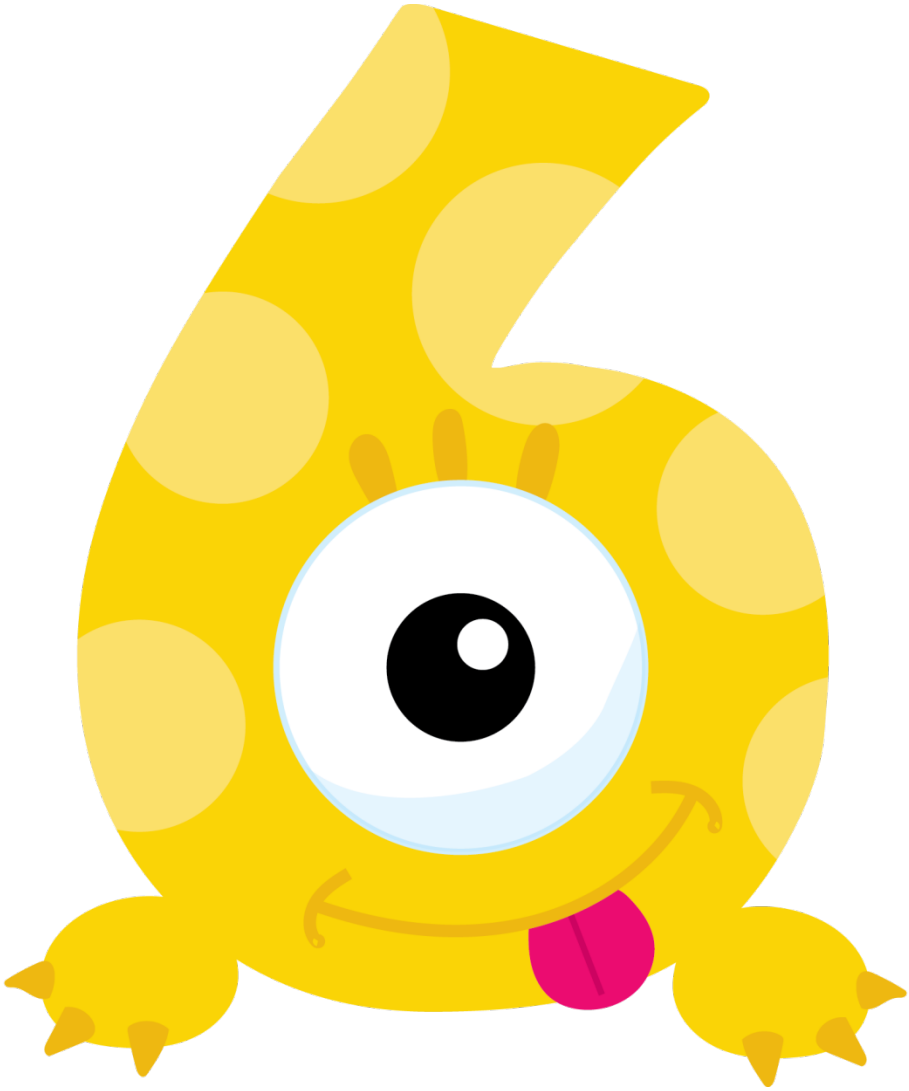

six

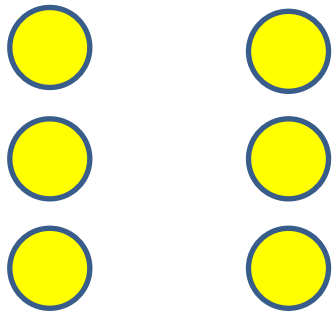

© www.thecurriculumcorner.com

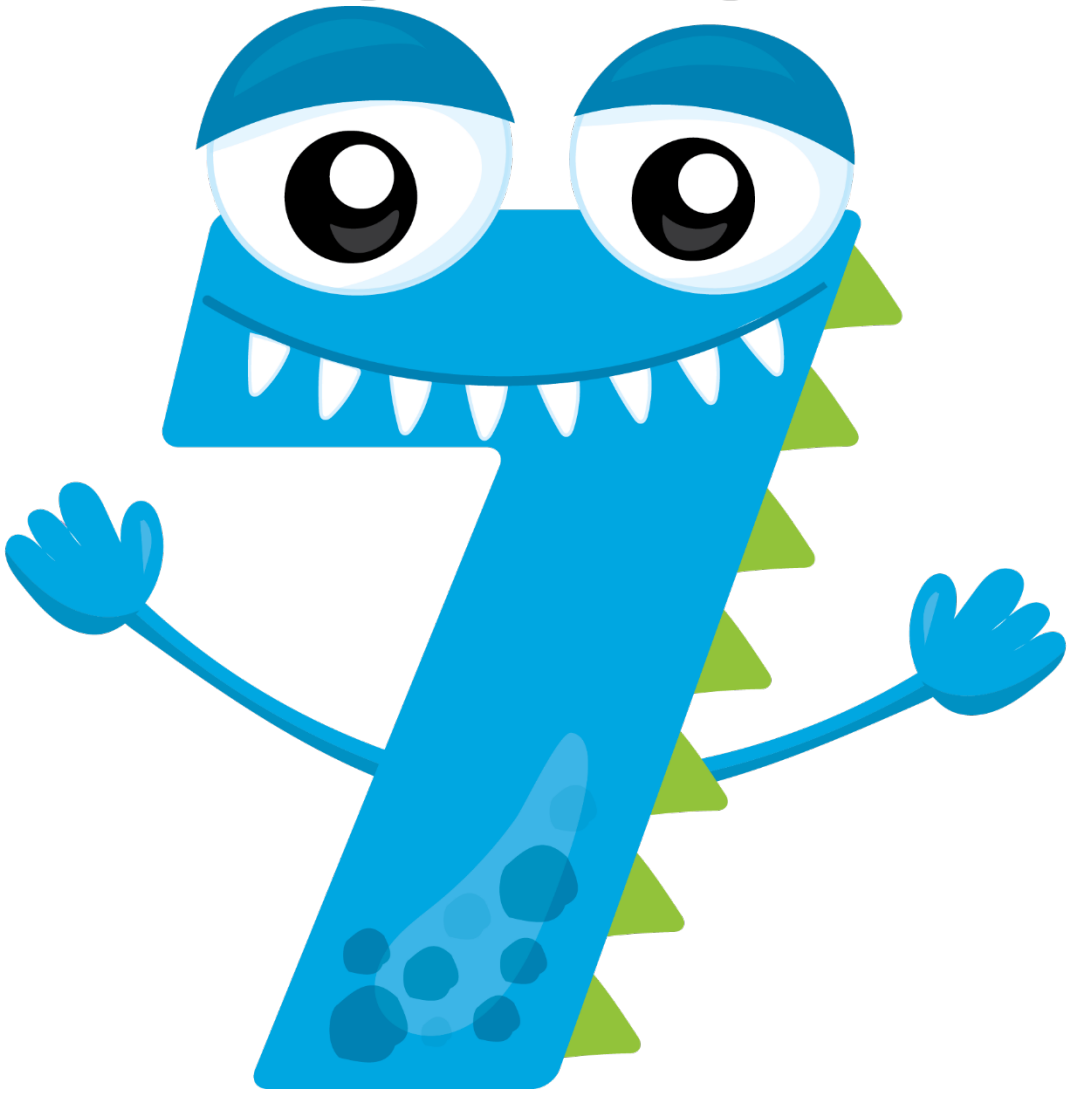

seven	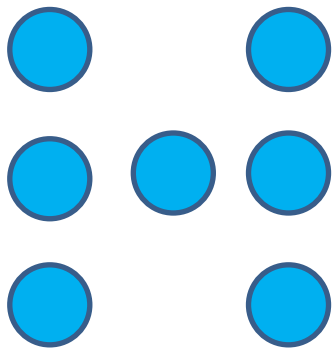

© www.thecurriculumcorner.com

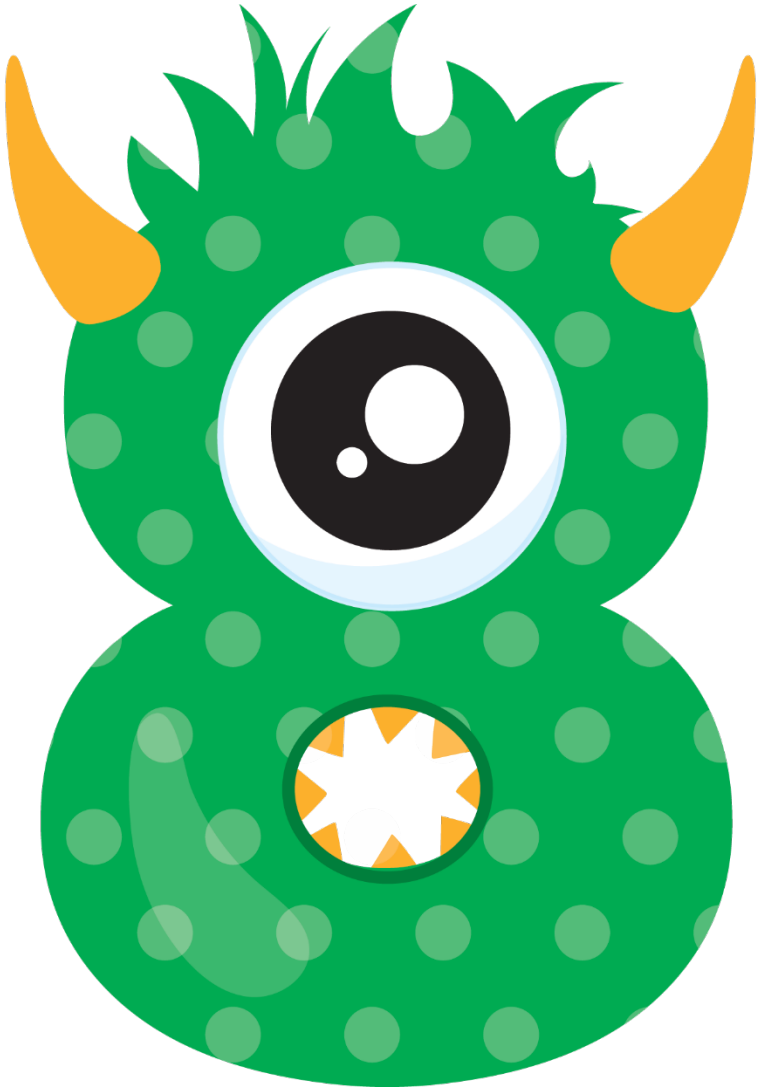

eight	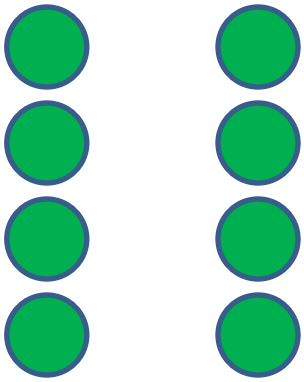

© www.thecurriculumcorner.com

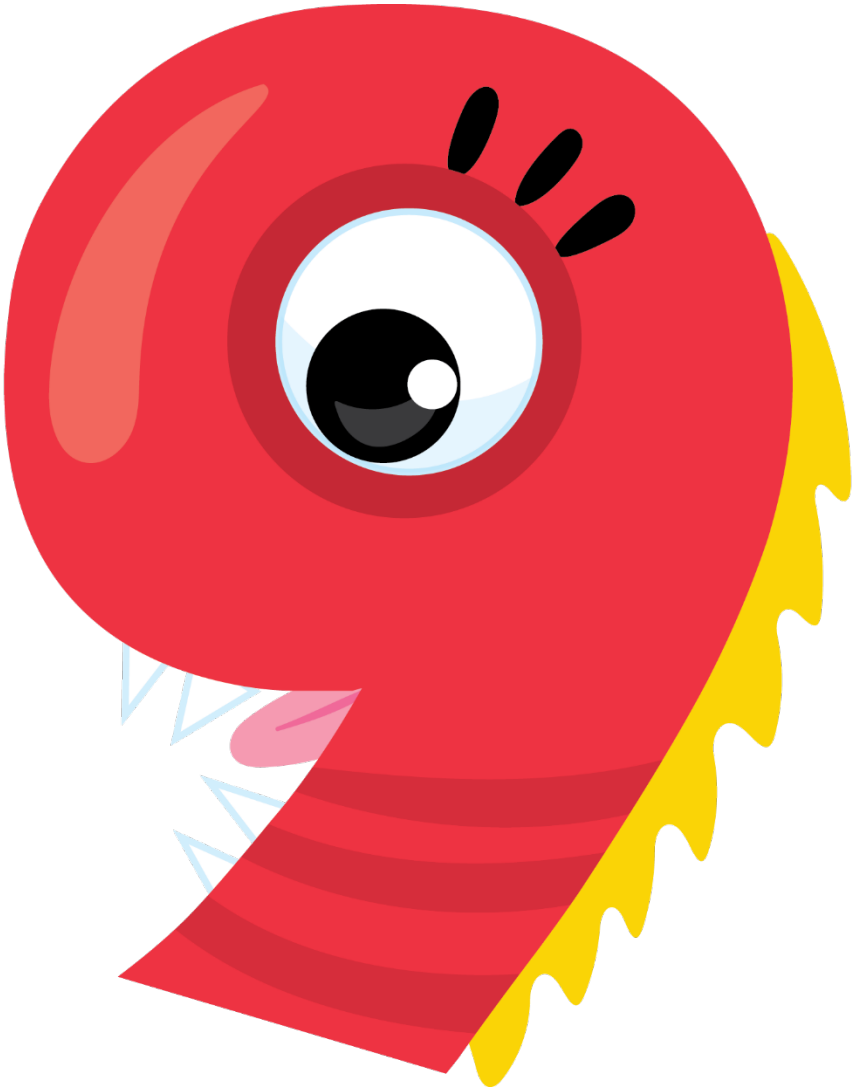

nine	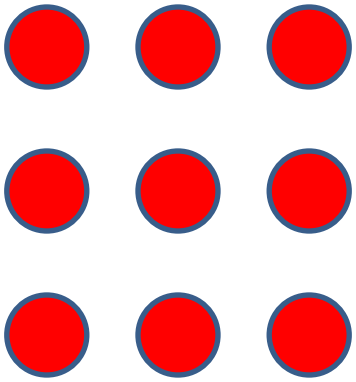

© www.thecurriculumcorner.com

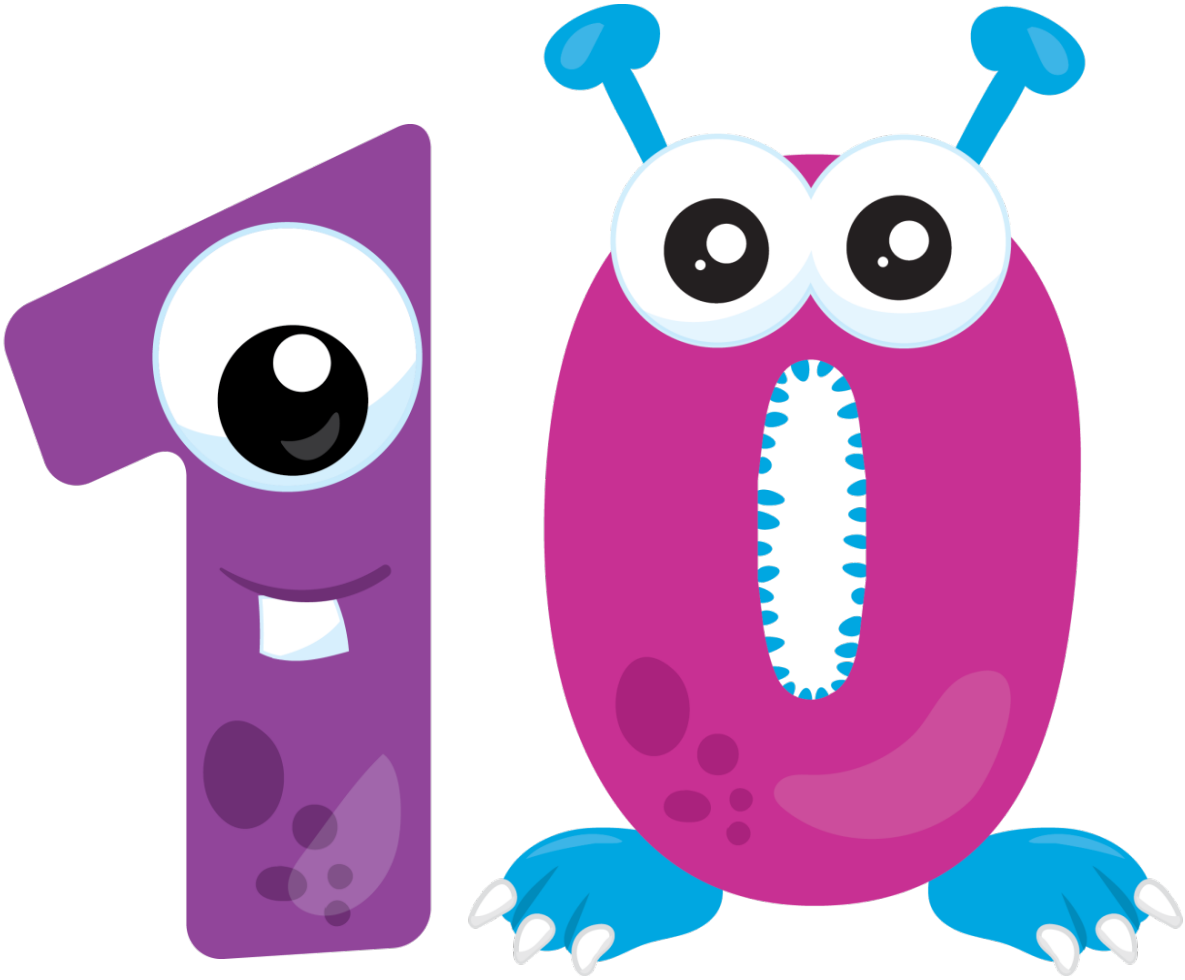

ten	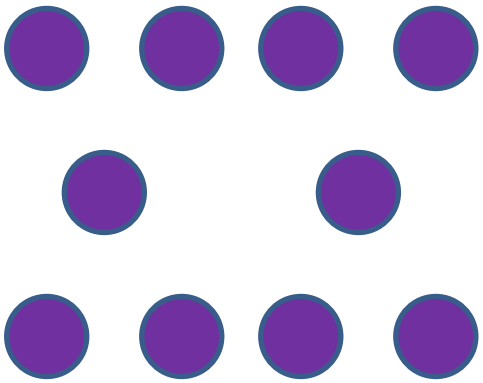

© www.thecurriculumcorner.com

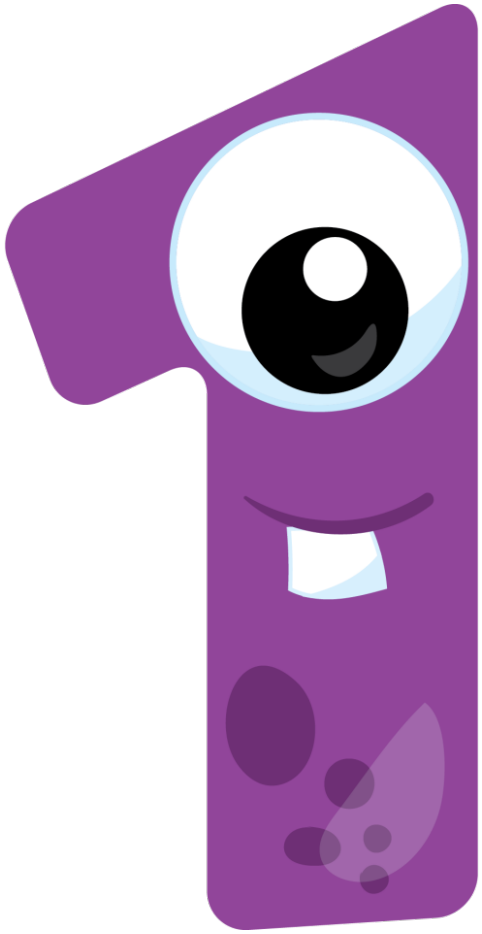

© www.thecurriculumcorner.com

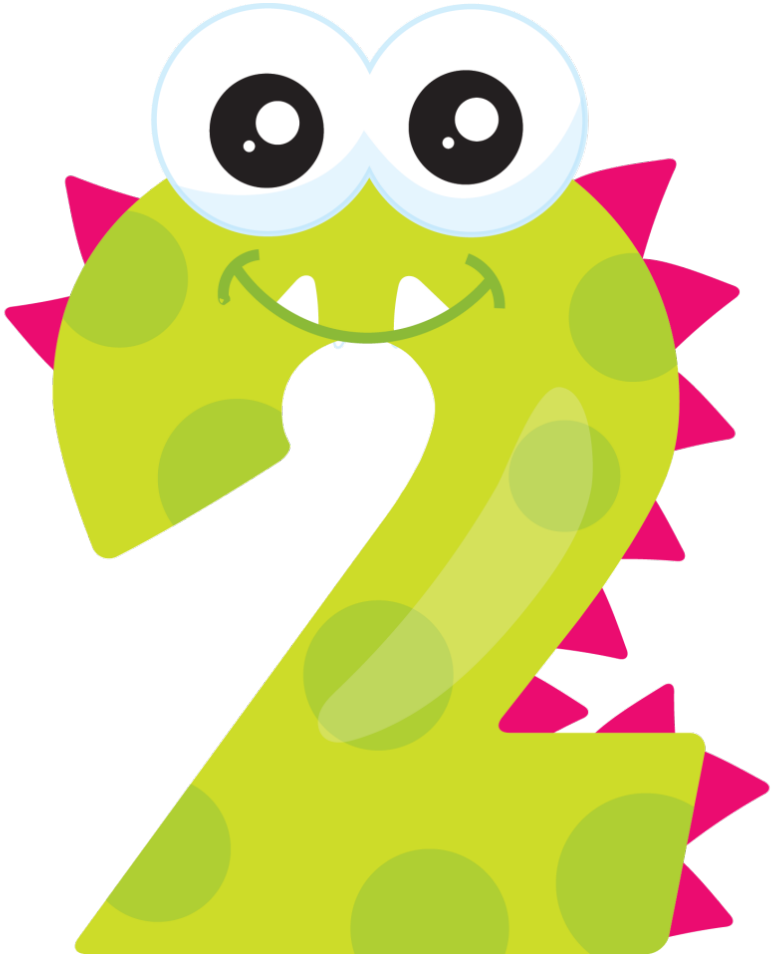

© www.thecurriculumcorner.com

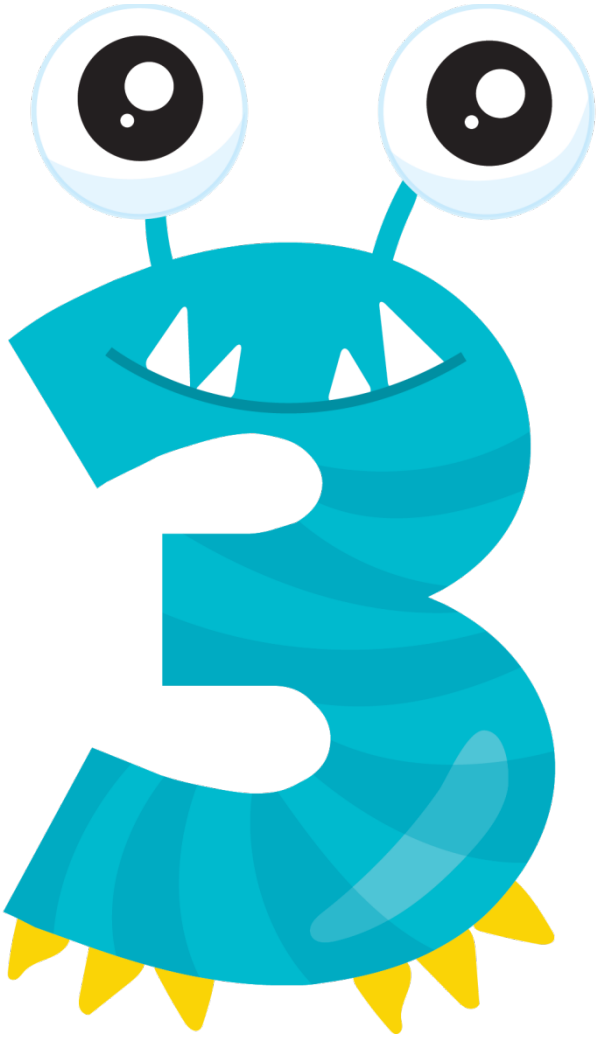

© www.thecurriculumcorner.com

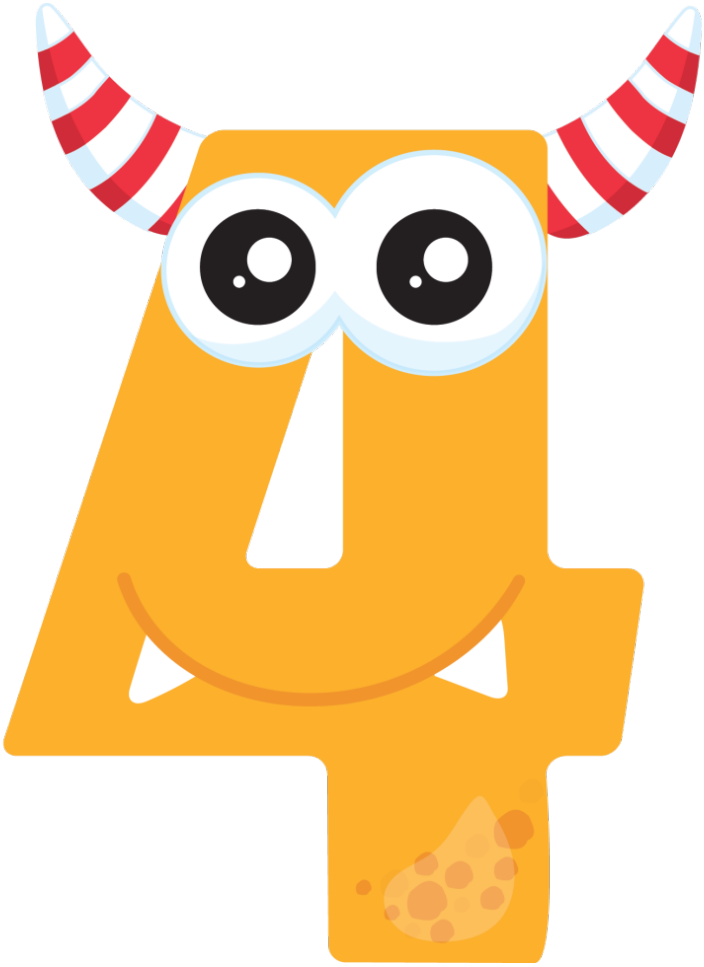

© www.thecurriculumcorner.com

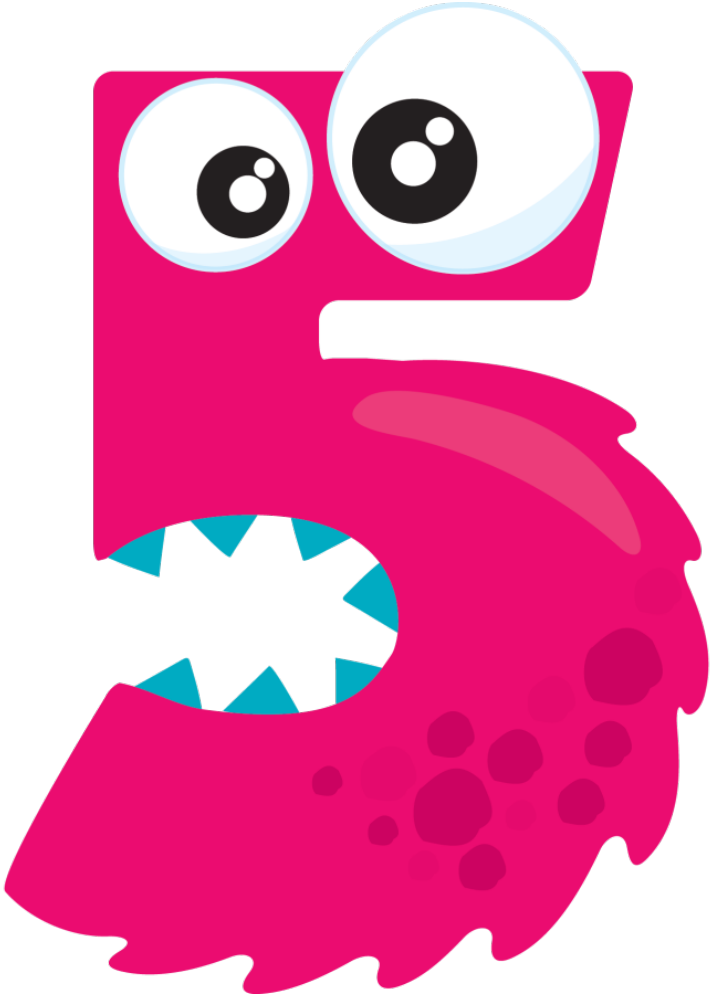

© www.thecurriculumcorner.com

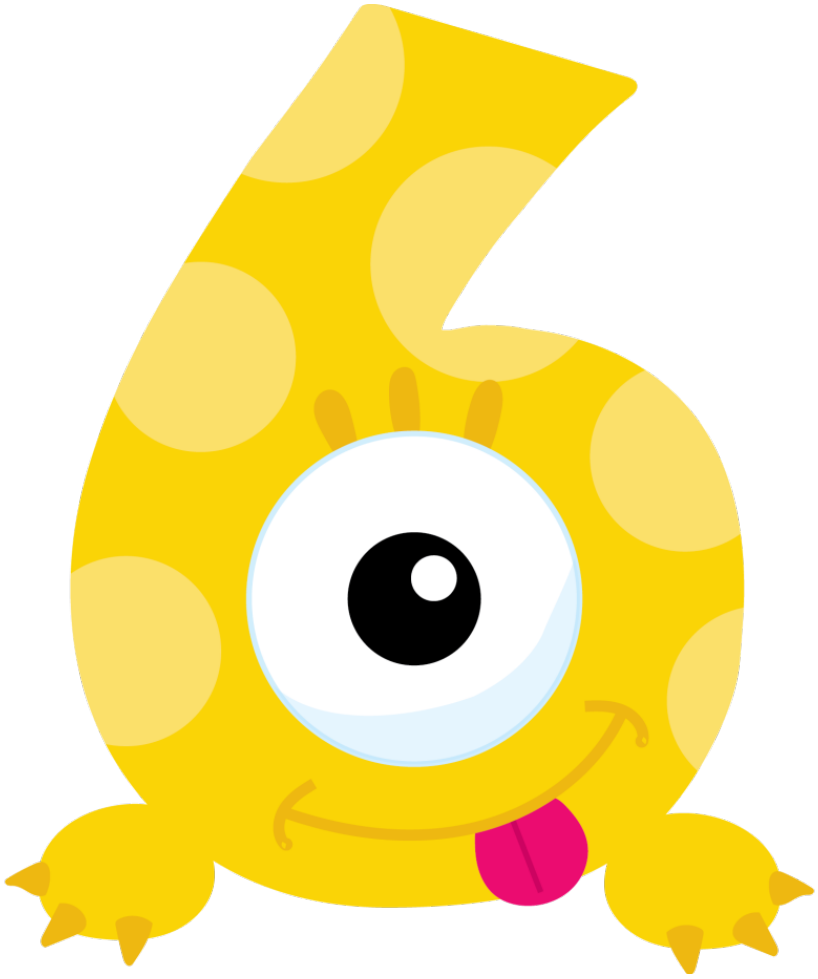

© www.thecurriculumcorner.com

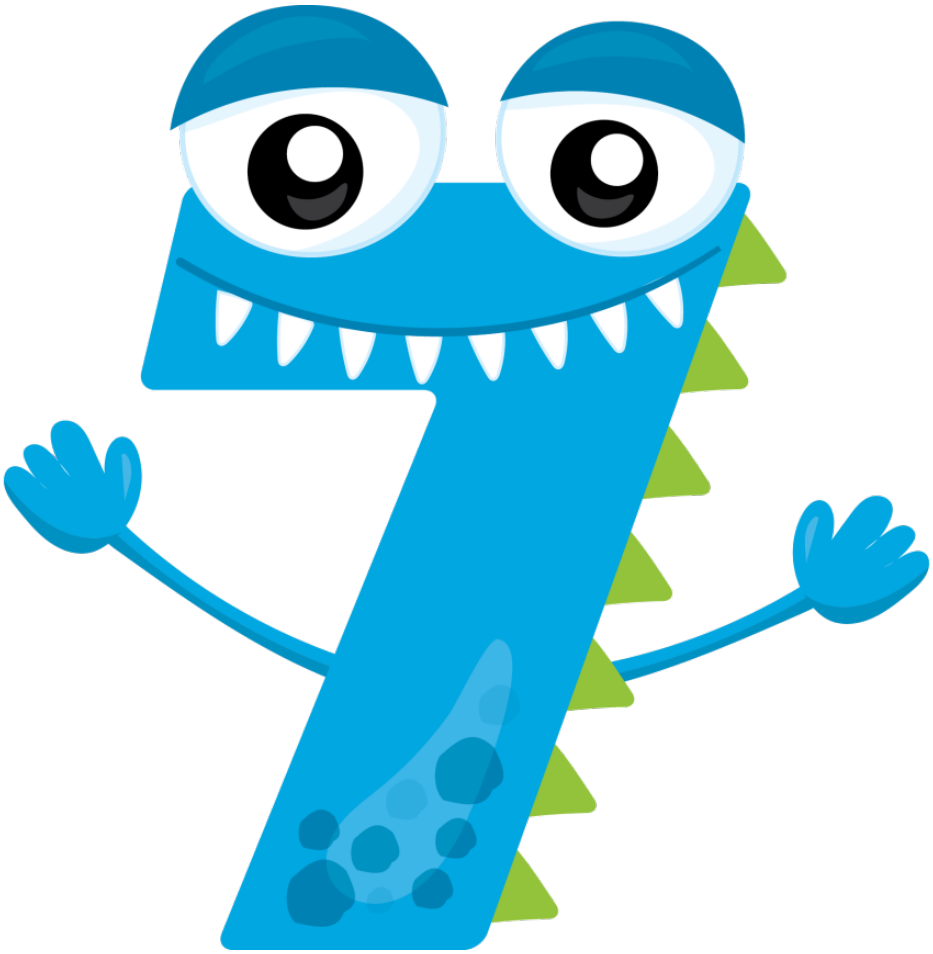

© www.thecurriculumcorner.com

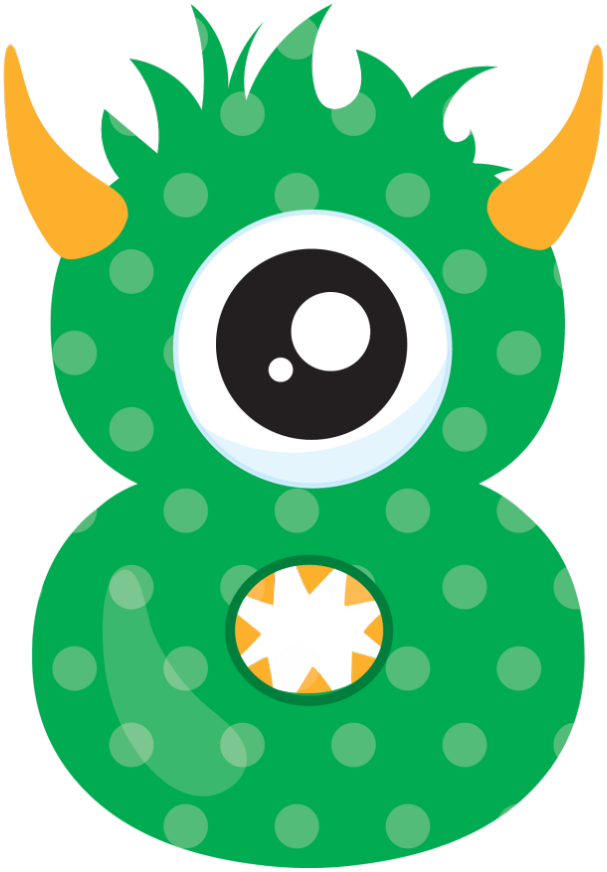

© www.thecurriculumcorner.com

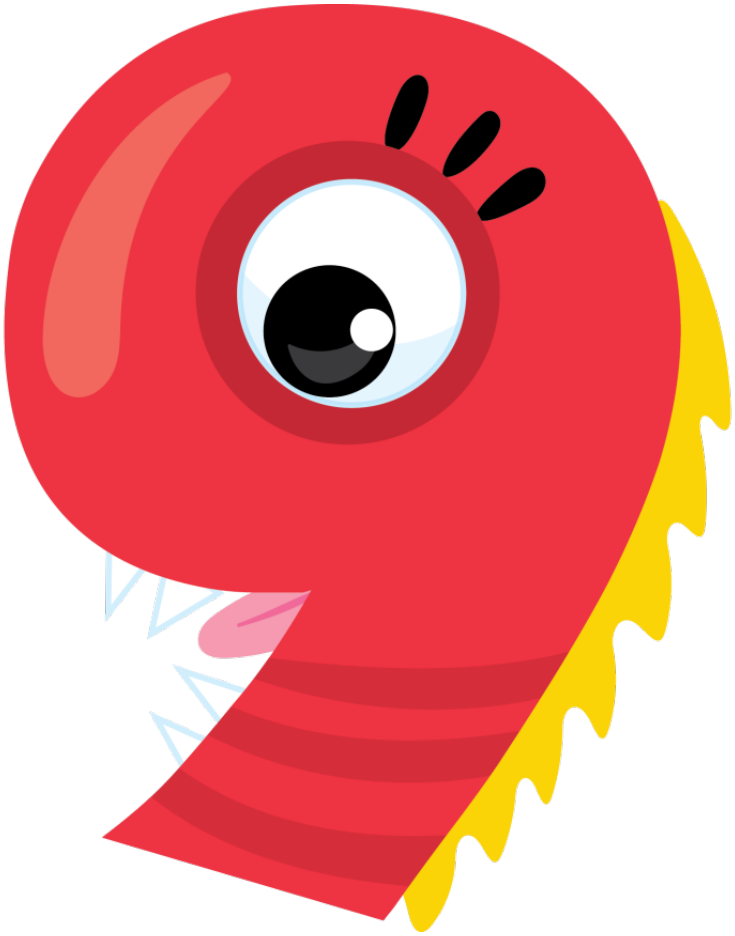

© www.thecurriculumcorner.com

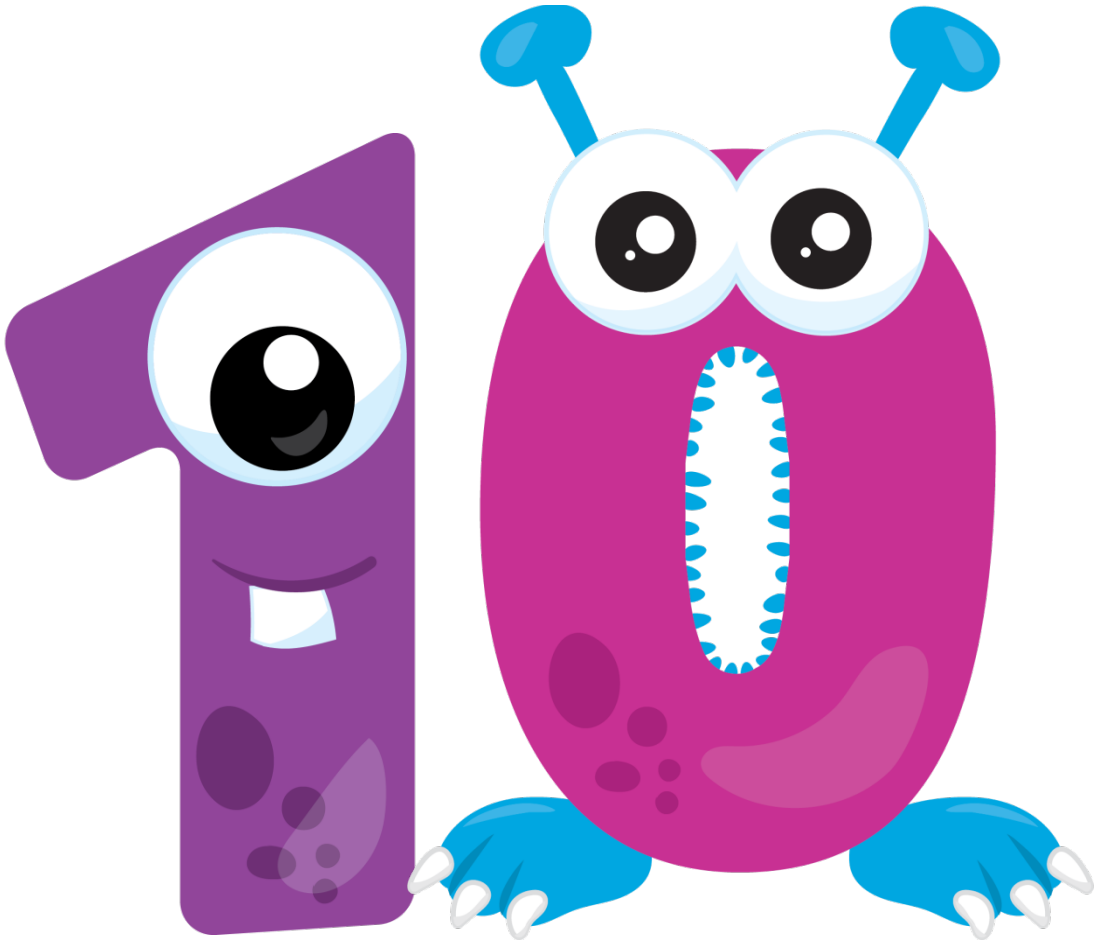

© www.thecurriculumcorner.com

© www.thecurriculumcorner.com

© www.thecurriculumcorner.com

© www.thecurriculumcorner.com

© www.thecurriculumcorner.com

Today's number is:

It looks like

© www.thecurriculumcorner.com

Today's number is:

It looks like

© www.thecurriculumcorner.com

I rolled a:

Show it

I need __ more to make 10.

© www.thecurriculumcorner.com

I rolled a:

Show it

I need __ more to make 10.

© www.thecurriculumcorner.com

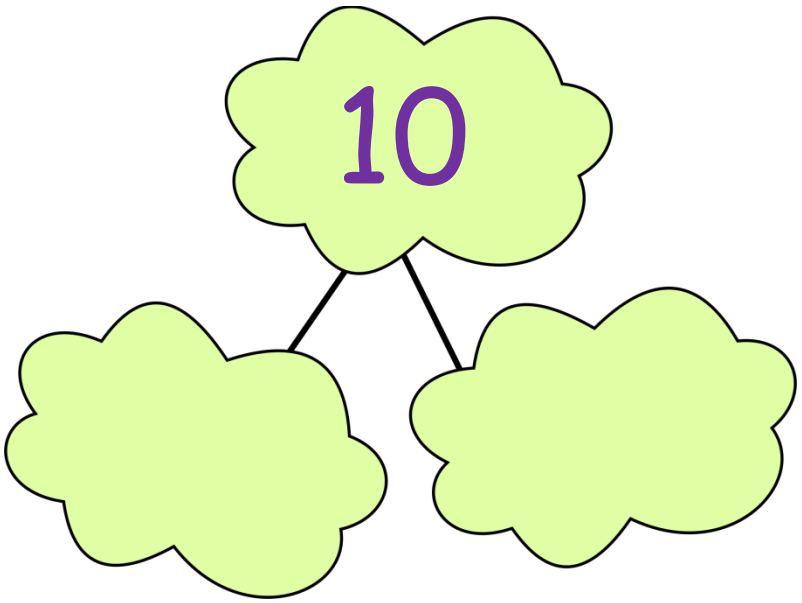

I rolled a:

Show it

I need ___ more to make 10.

Show how you made 10.

© www.thecurriculumcorner.com

Name: _____

Today's number is:

Color the blocks to show the number.

Show the number in the ten frame.

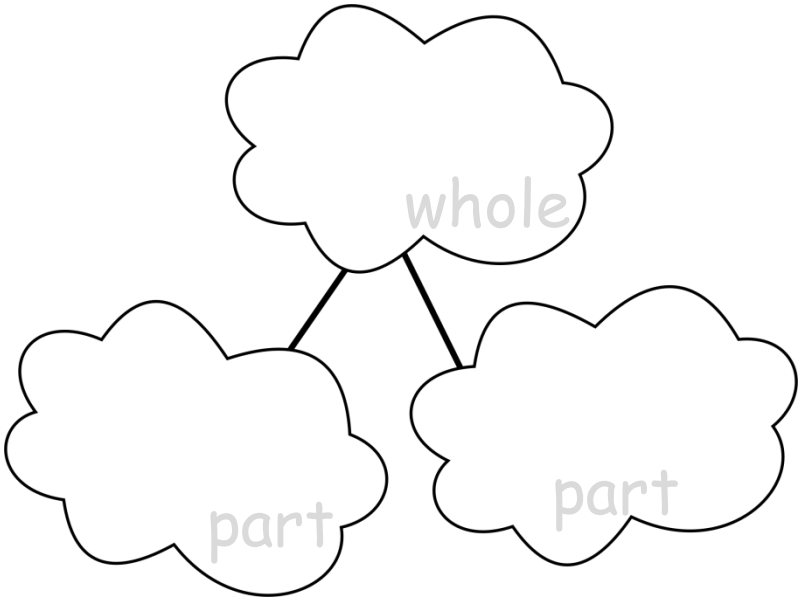

It can be made like this

© www.thecurriculumcorner.com

one

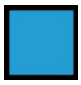

two

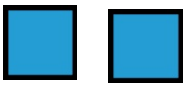

three

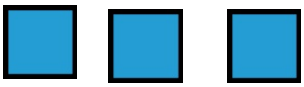

four

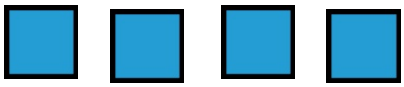

© www.thecurriculumcorner.com

five

six

seven

eight

© www.thecurriculumcorner.com

nine

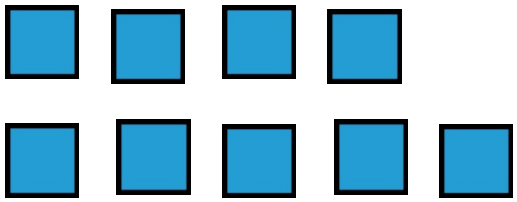

ten

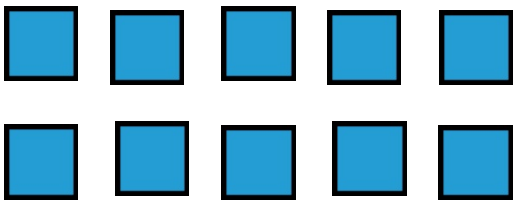

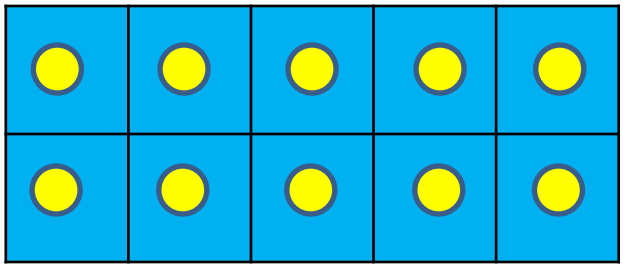

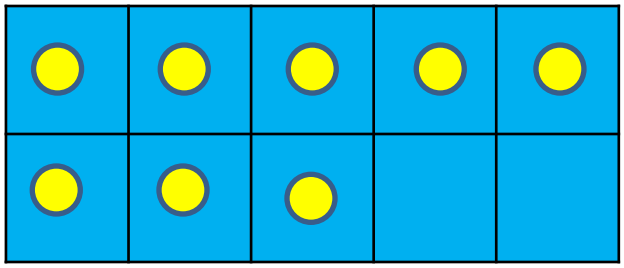

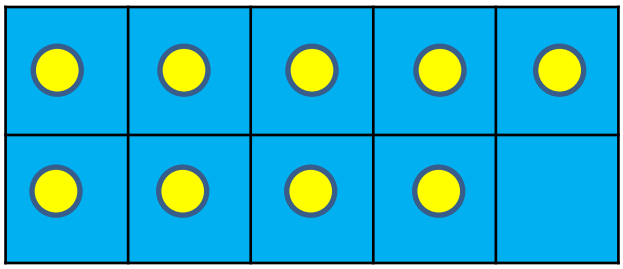

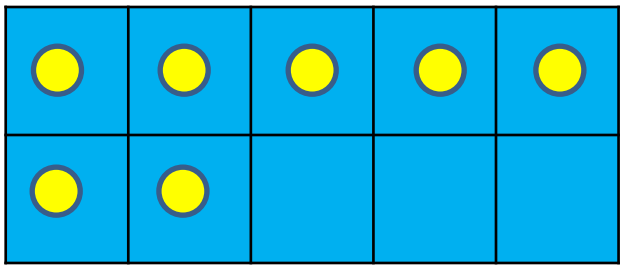

© www.thecurriculumcorner.com

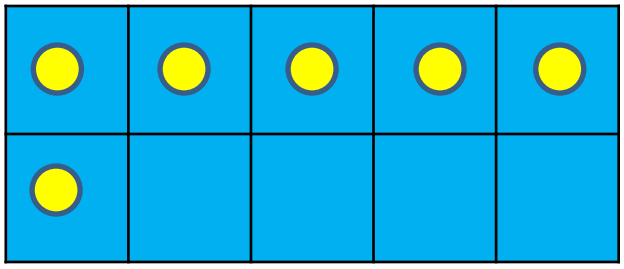

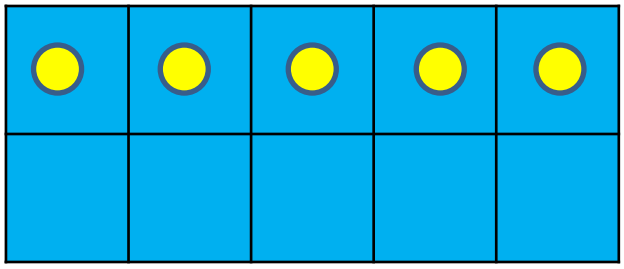

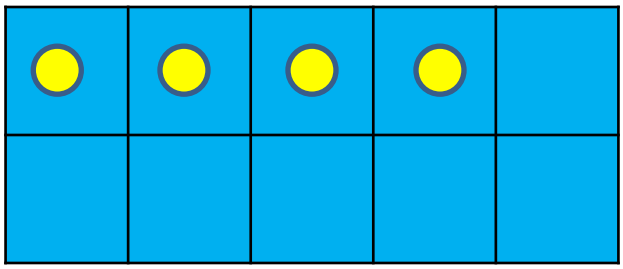

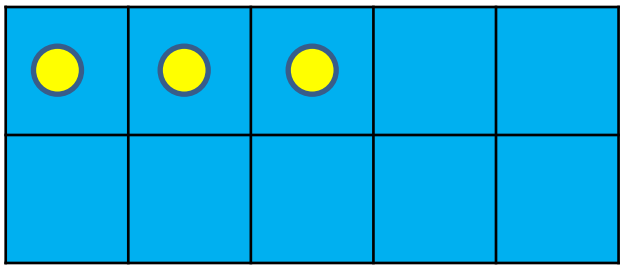

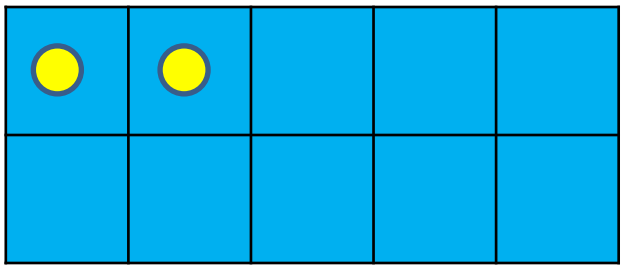

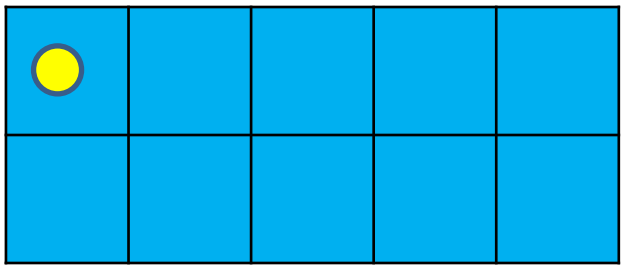

© www.thecurriculumcorner.com

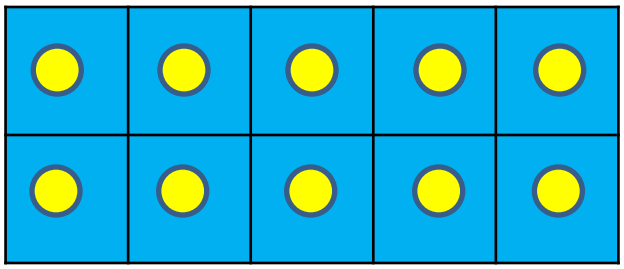

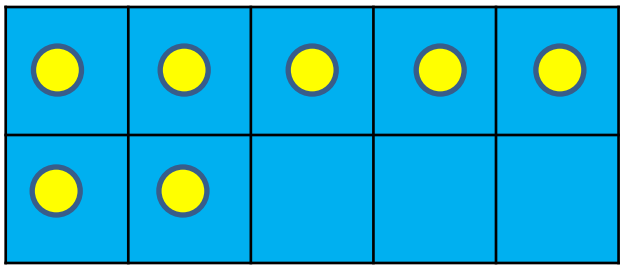

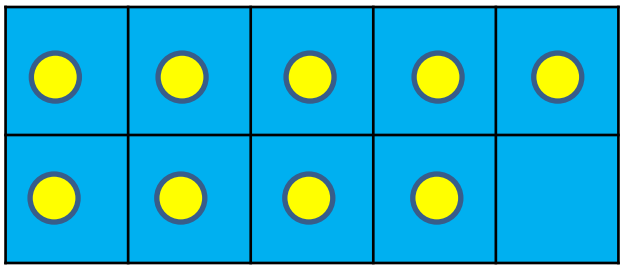

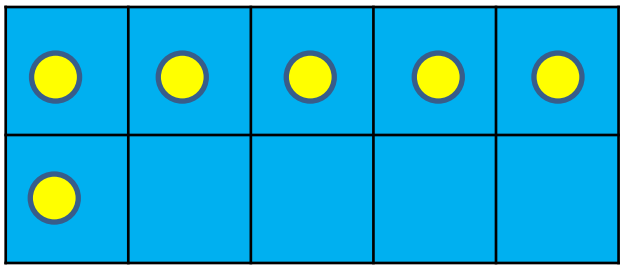

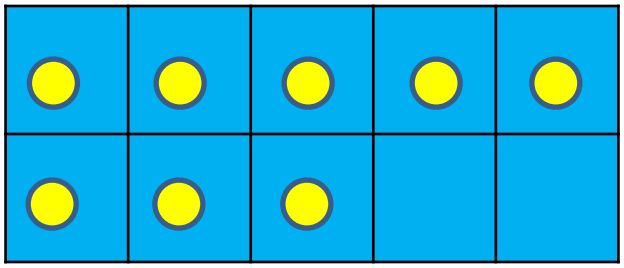

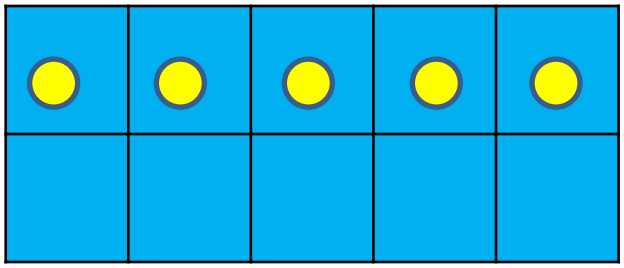

© www.thecurriculumcorner.com

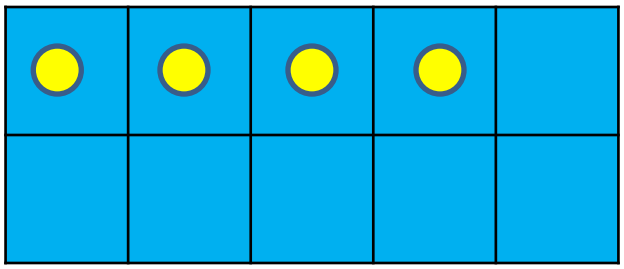

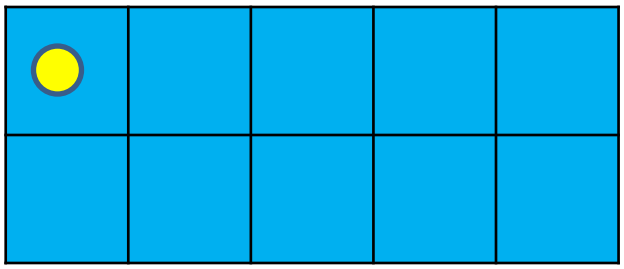

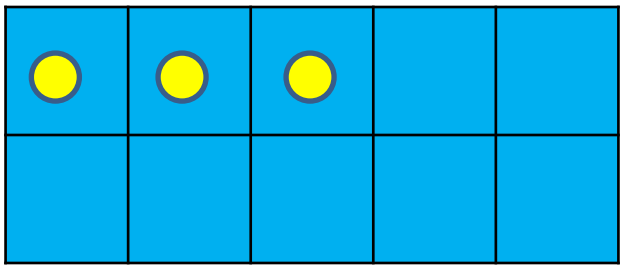

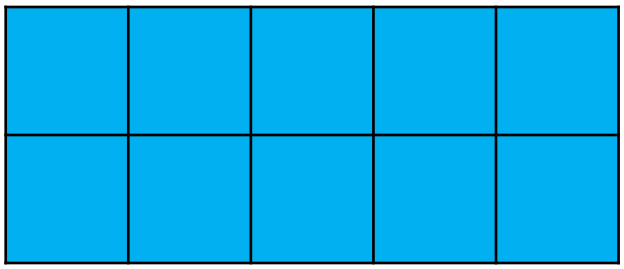

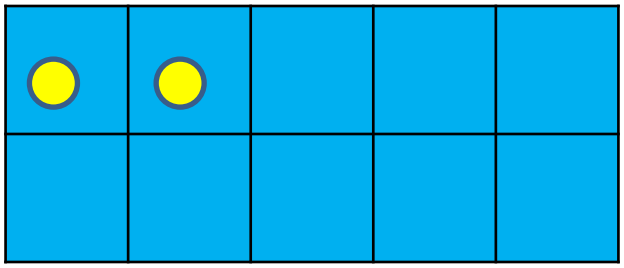

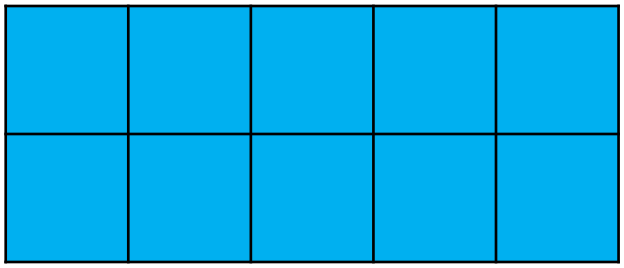

© www.thecurriculumcorner.com

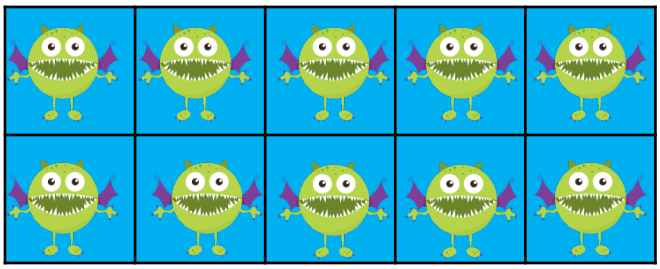

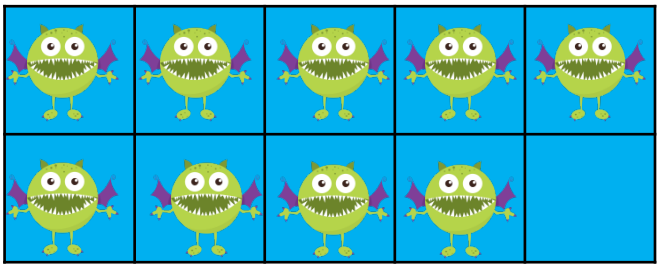

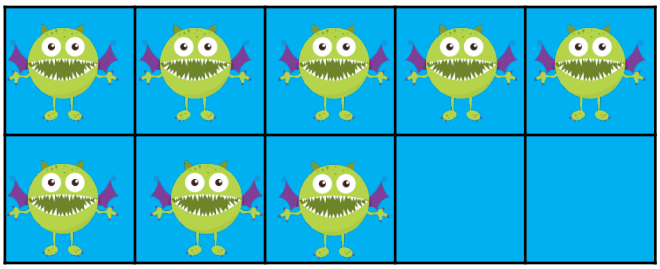

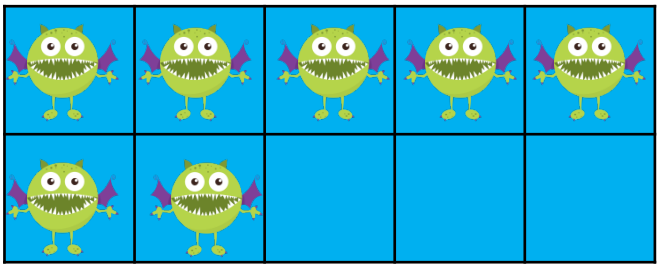

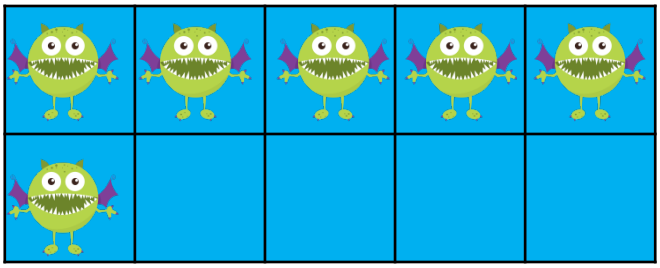

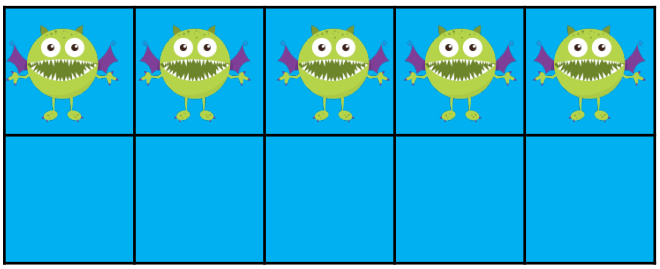

© www.thecurriculumcorner.com

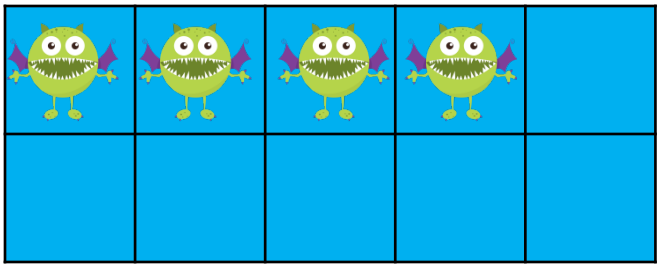

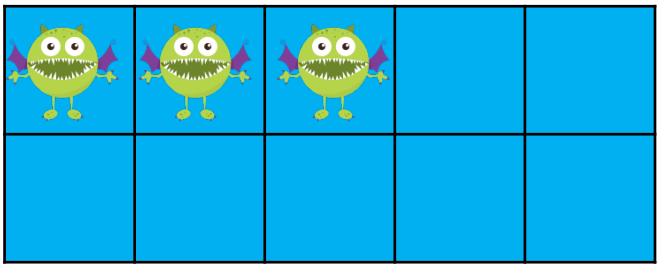

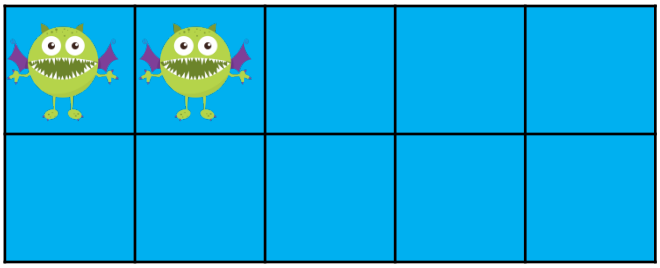

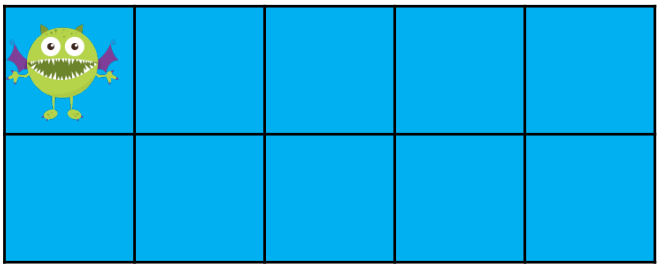

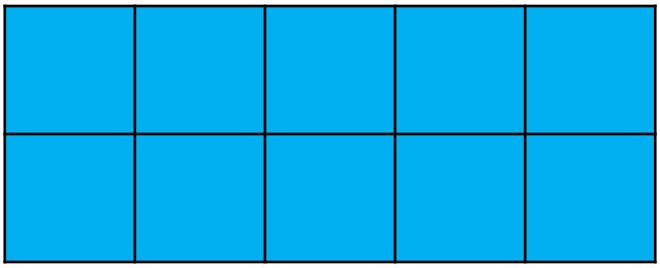

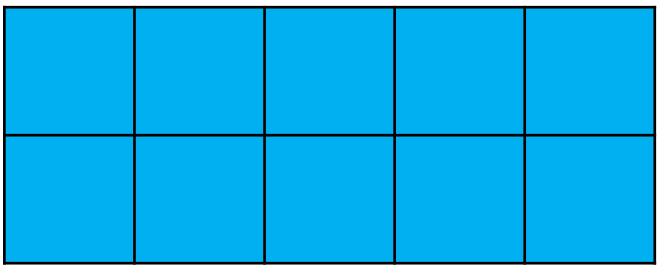

© www.thecurriculumcorner.com

I need 1 more to make a 10.

I need 4 more to make a 10.

I need 2 more to make a 10.

I need 5 more to make a 10.

I need 3 more to make a 10.

I need 6 more to make a 10.

© www.thecurriculumcorner.com

I need 7 more to make a 10.

I need 8 more to make a 10.

I need 9 more to make a 10.

I need 10 more to make a 10.

I need 0 more to make a 10.

© www.thecurriculumcorner.com

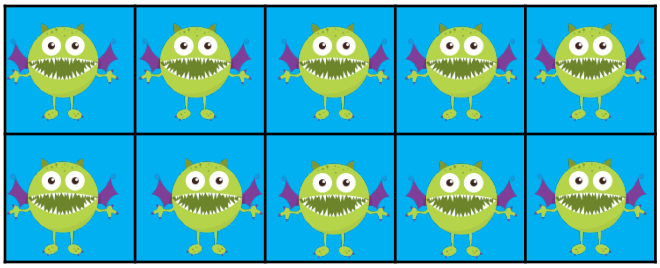

10 + _____ = 10

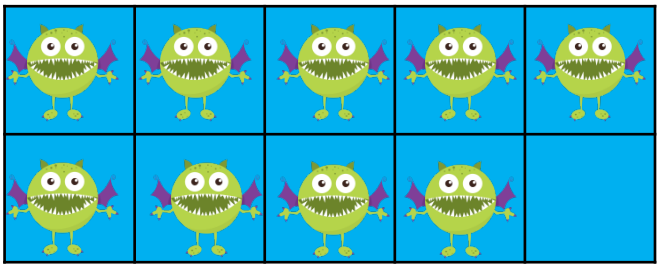

9 + _____ = 10

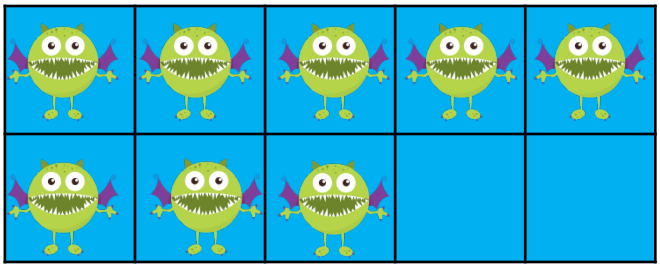

8 + _____ = 10

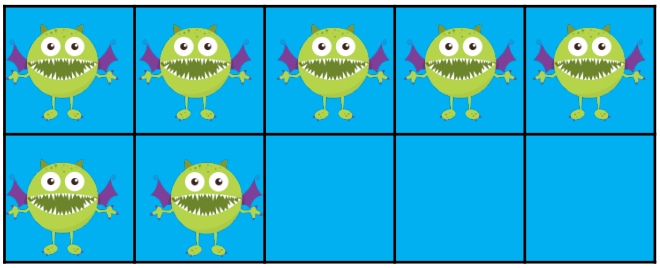

7 + _____ = 10

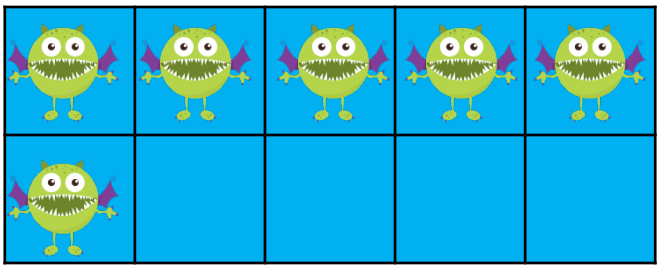

6 + _____ = 10

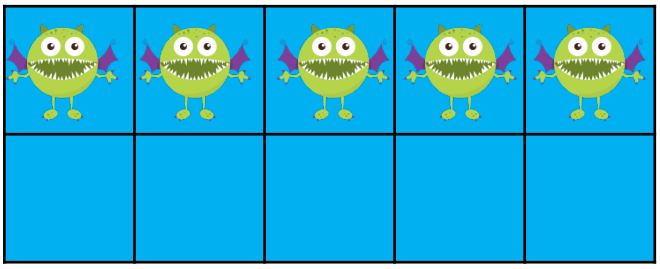

5 + _____ = 10

© www.thecurriculumcorner.com

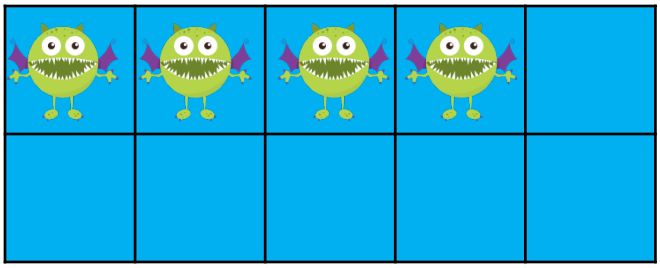

4 + _____ = 10

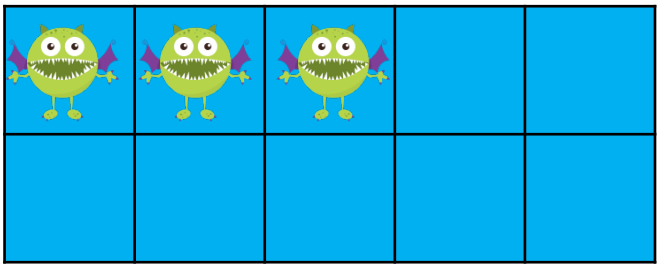

3 + _____ = 10

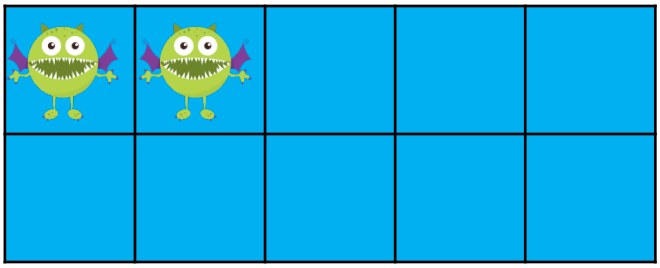

2 + _____ = 10

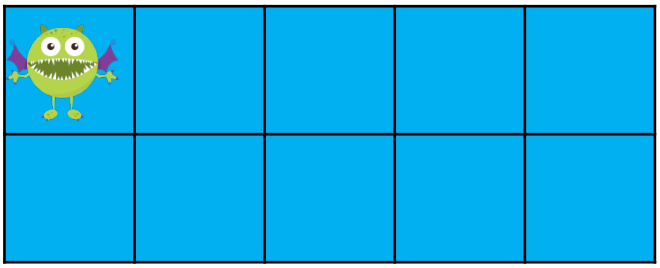

1 + _____ = 10

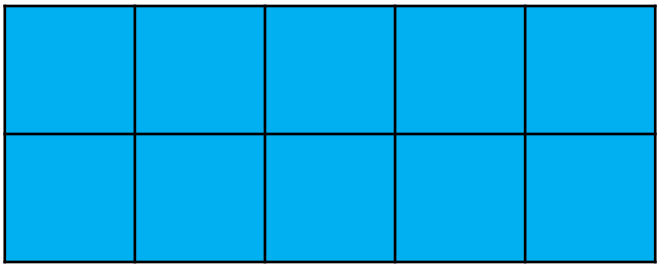

0 + _____ = 10

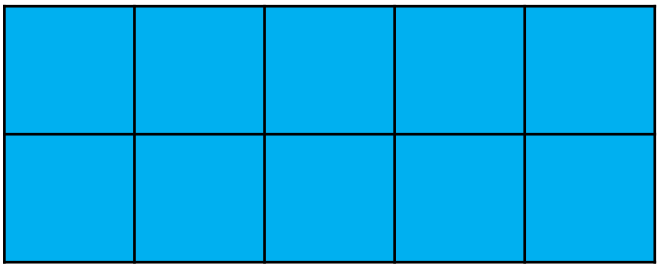

© www.thecurriculumcorner.com

Name: _____

Complete the ten frame to make ten.
Write a number sentence to show each ten frame.

1.

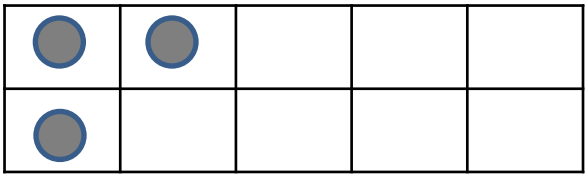

_____ + _____ = _____

2.

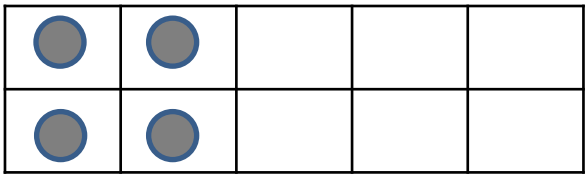

_____ + _____ = _____

3.

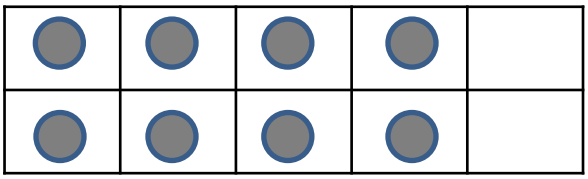

_____ + _____ = _____

4.

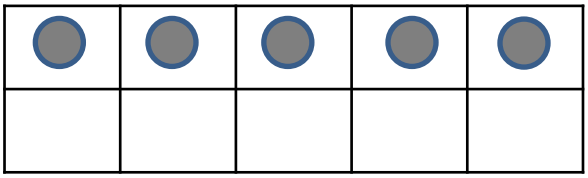

_____ + _____ = _____

5.

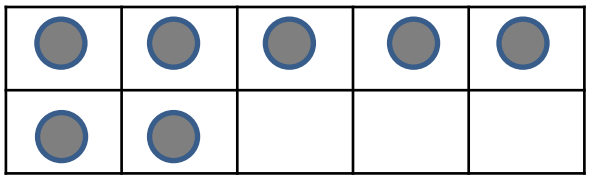

_____ + _____ = _____

6.

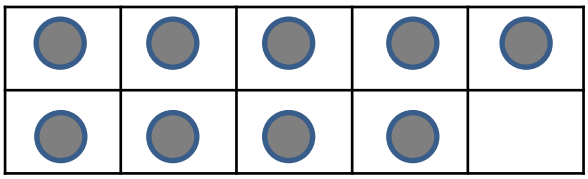

_____ + _____ = _____

©www.thecurriculumcorner.com

Name _____

Monster Hunt

Directions: Find each monster around the room.

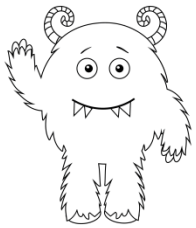	This monster has _____ . He needs _____ more to make 10. _____ + _____ = _____
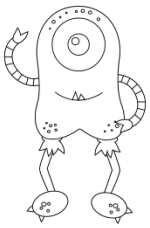	This monster has _____. He needs _____ more to make 10. _____ + _____ = _____
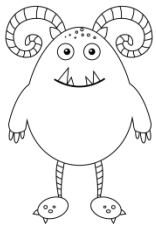	This monster has _____. He needs _____ more to make 10. _____ + _____ = _____
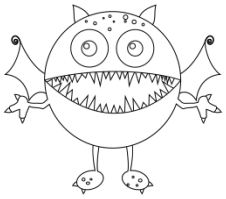	This monster has _____. He needs _____ more to make 10. _____ + _____ = _____
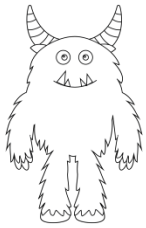	This monster has _____. He needs _____ more to make 10. _____ + _____ = _____

© www.thecurriculumcorner.com

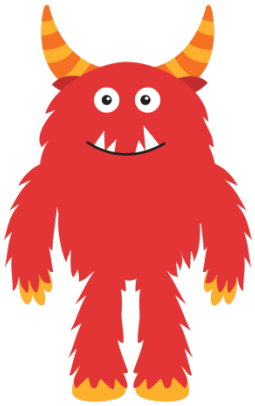

I have 1.

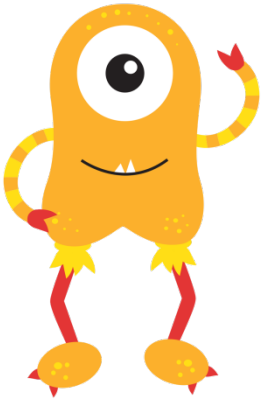

I have 2.

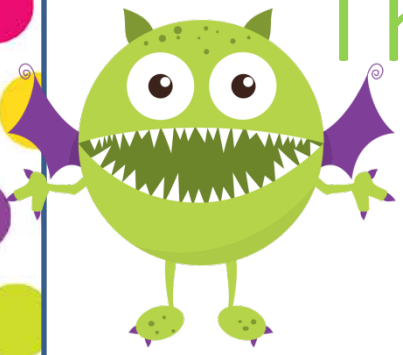

I have 3.

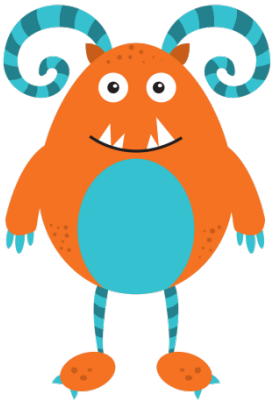

I have 4.

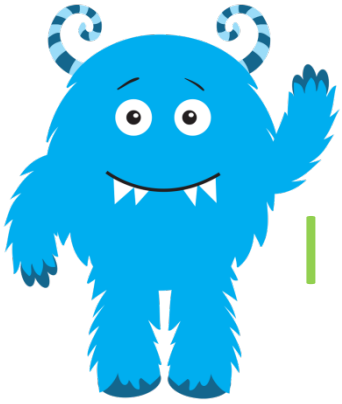

I have 5.

© www.thecurriculumcorner.com

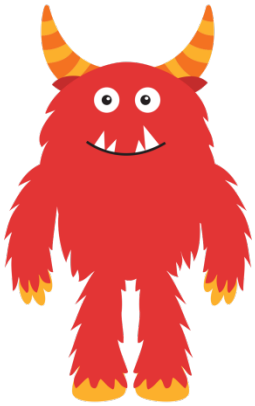

I have 6.

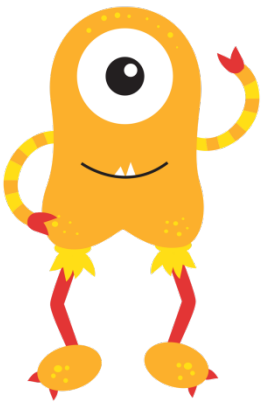

I have 7.

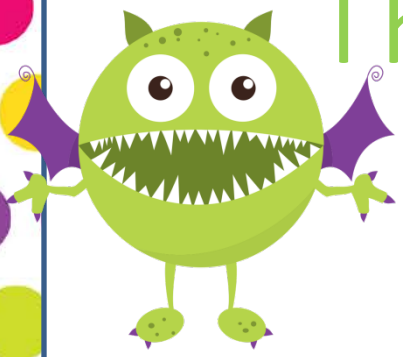

I have 8.

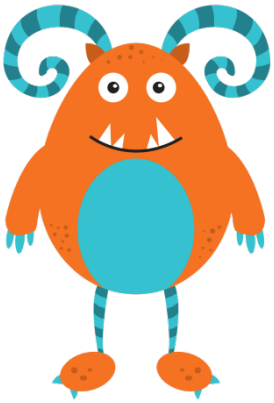

I have 9.

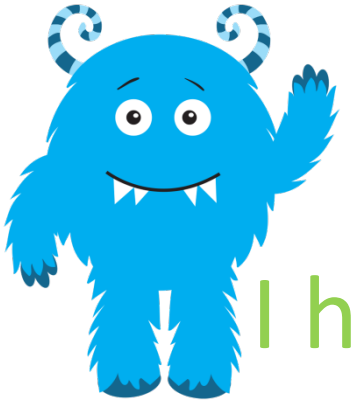

I have 10.

© www.thecurriculumcorner.com

Name _____

Monster Hunt

Directions: Find each monster around the room.

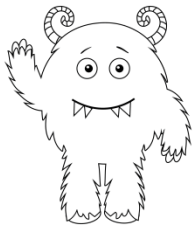	This monster has _____ dots. He needs _____ more to make 10. _____ + _____ = _____
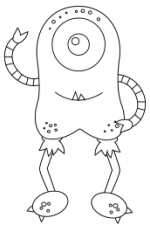	This monster has _____ dots. He needs _____ more to make 10. _____ + _____ = _____
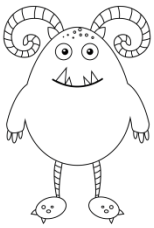	This monster has _____ dots. He needs _____ more to make 10. _____ + _____ = _____
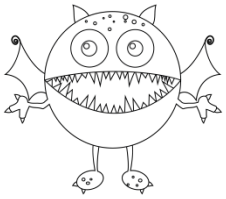	This monster has _____ dots. He needs _____ more to make 10. _____ + _____ = _____
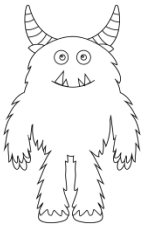	This monster has _____ dots. He needs _____ more to make 10. _____ + _____ = _____

© www.thecurriculumcorner.com

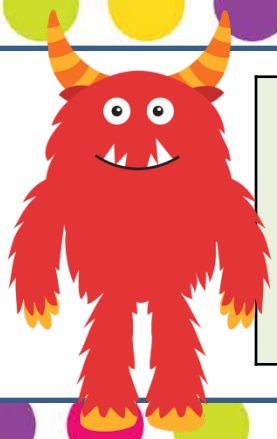

1

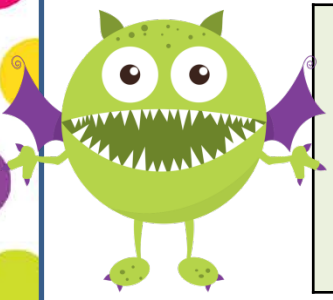

2

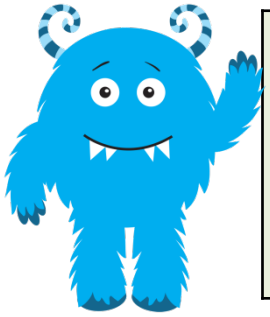

3

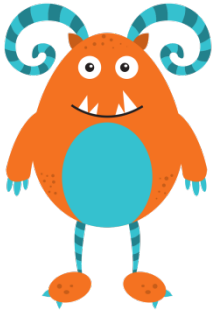

4

© www.thecurriculumcorner.com

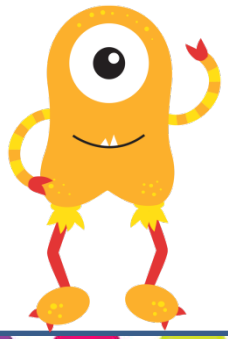

5

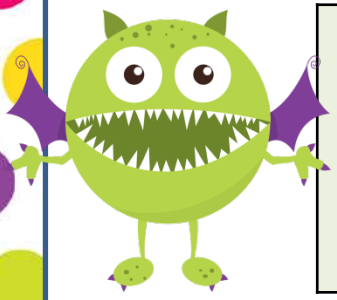

6

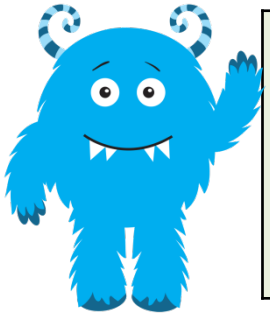

7

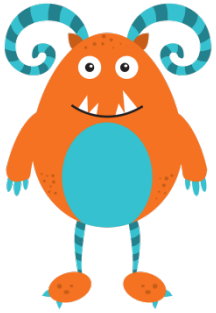

8

© www.thecurriculumcorner.com

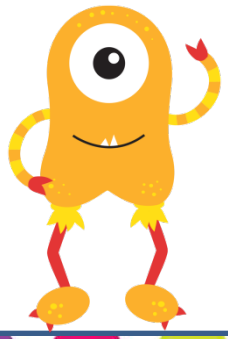

9					

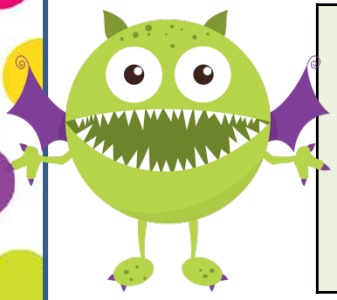

10					

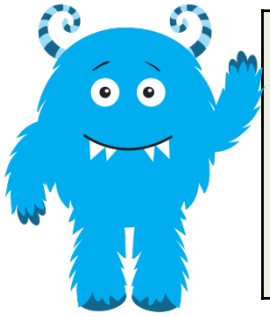

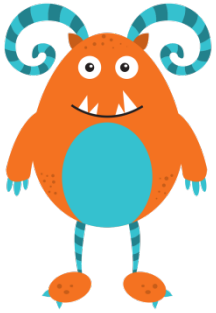

© www.thecurriculumcorner.com

I can make 10s.

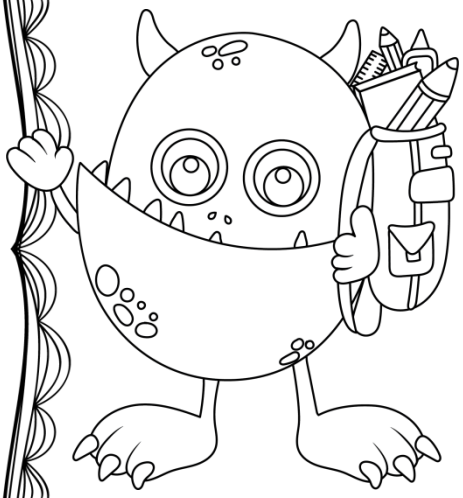

Name _____

I have 1 monster.

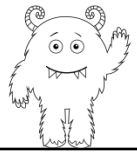				

I need ___ more to make 10.

© www.thecurriculumcorner.com

I have 2 monsters.

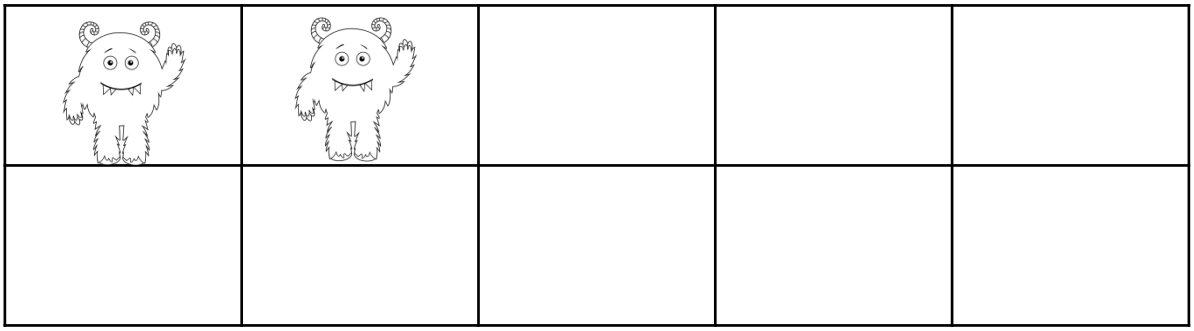

I need ___ more to make 10.

I have 3 monsters.

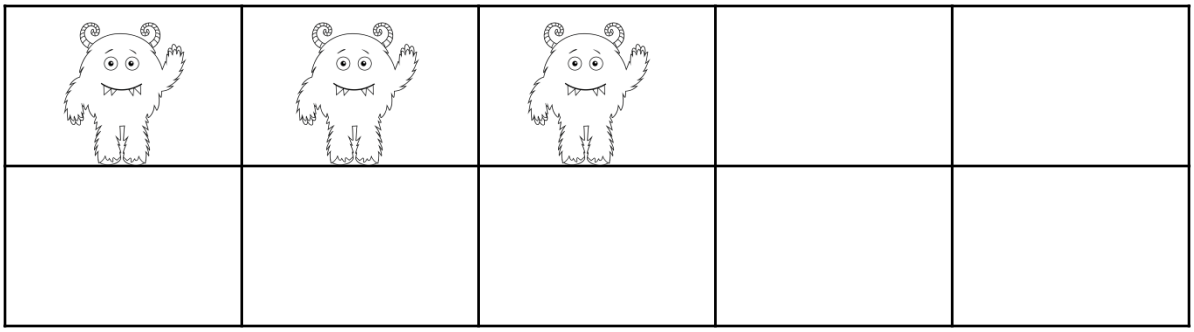

I need ___ more to make 10.

© www.thecurriculumcorner.com

I have 4 monsters.

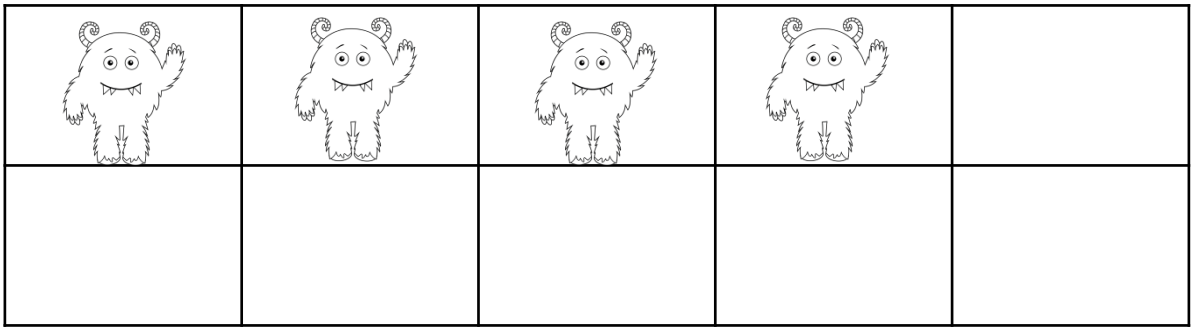

I need ___ more to make 10.

I have 5 monsters.

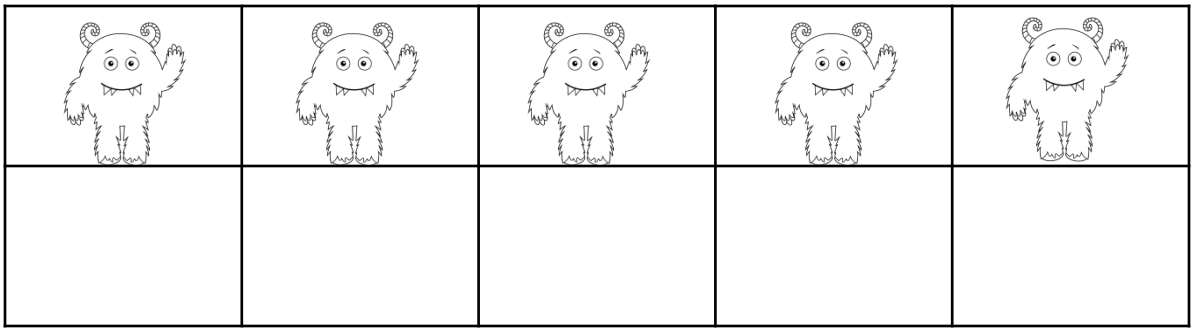

I need ___ more to make 10.

© www.thecurriculumcorner.com

I have 6 monsters.

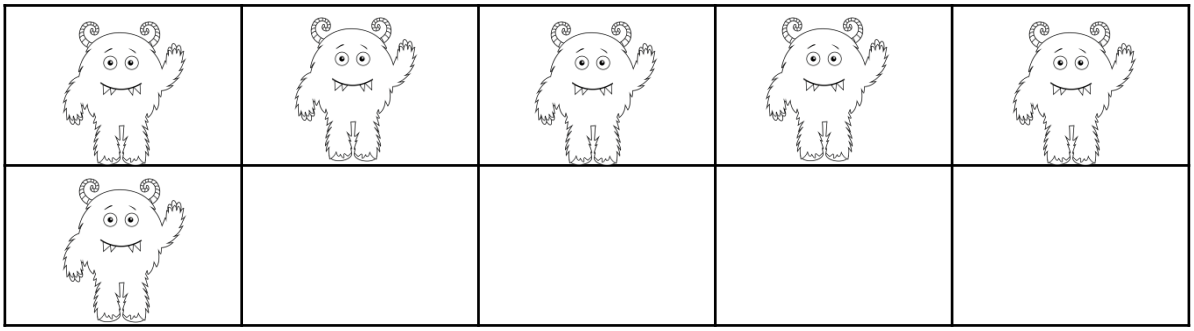

I need ___ more to make 10.

I have 7 monsters.

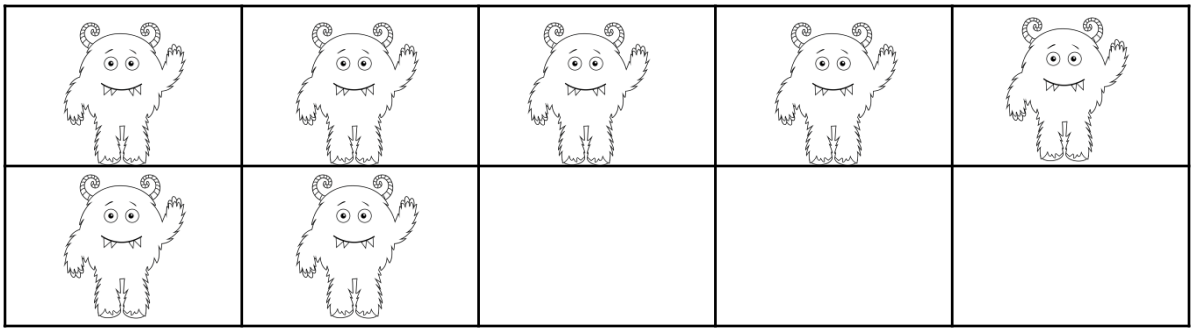

I need ___ more to make 10.

© www.thecurriculumcorner.com

I have 8 monsters.

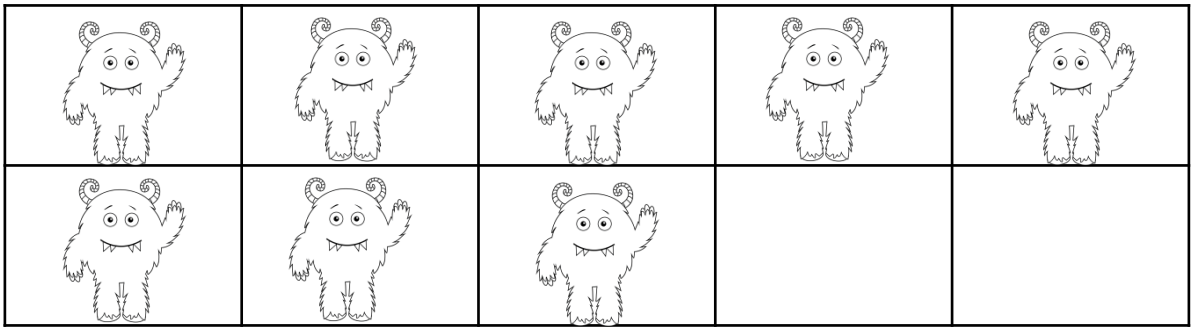

I need ___ more to make 10.

I have 9 monsters.

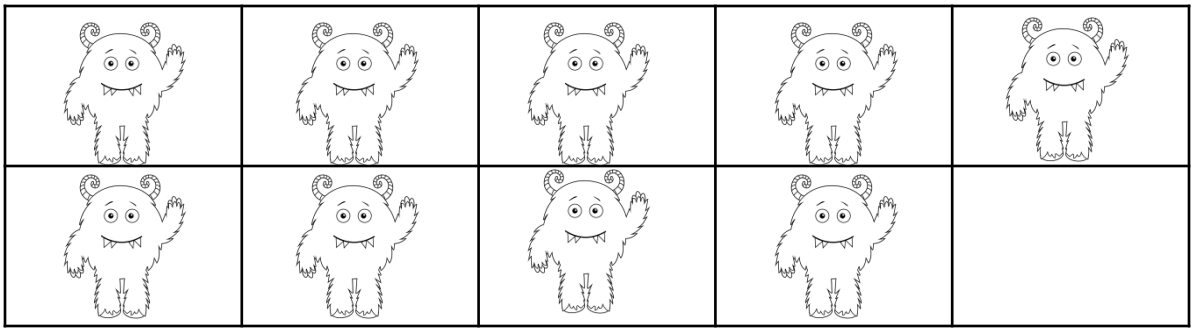

I need ___ more to make 10.

© www.thecurriculumcorner.com

I have 10 monsters.

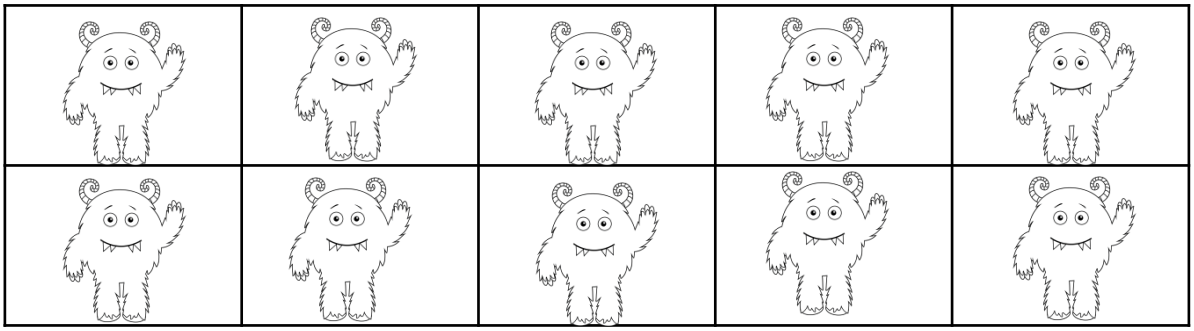

I need ____ more to make 10.

I have ___ monsters.

I need ____ more to make 10.

© www.thecurriculumcorner.com

I have _____.

I need _____ to make 10.

I have _____.

I need _____ to make 10.

© www.thecurriculumcorner.com

I have _____.

I need _____ to make 10.

_____ + _____ = _____

I have _____.

I need _____ to make 10.

_____ + _____ = _____

© www.thecurriculumcorner.com