Name: _____

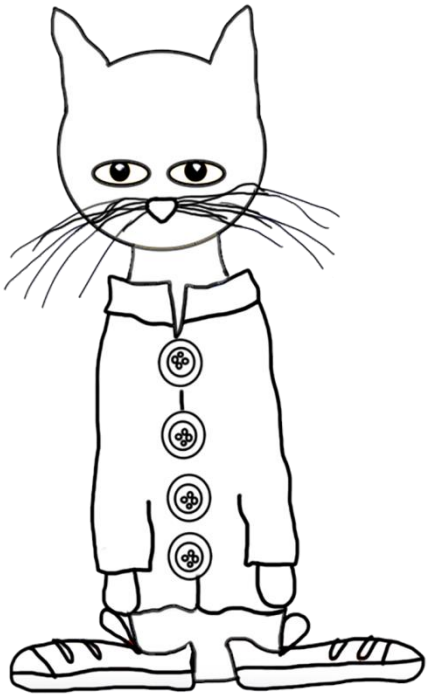

The cat had 4 buttons. 2 fell off. How many are left?

Use words, numbers and pictures to show the subtraction problem.

©www.thecurriculumcorner.com

Name: _____

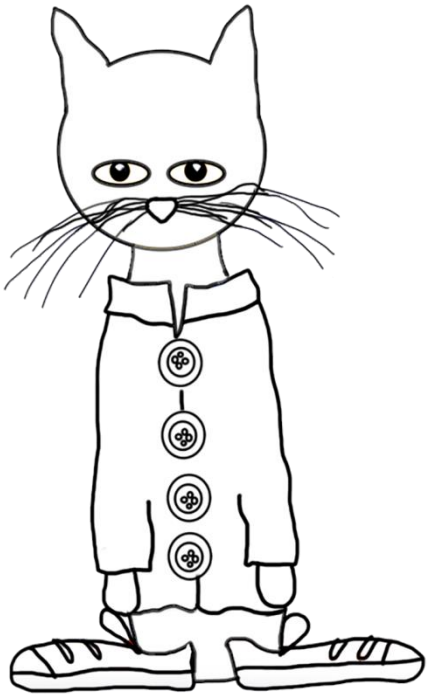

The cat had 4 buttons. 2 fell off. How many are left?

Use words, numbers and pictures to show the subtraction problem.

©www.thecurriculumcorner.com

Name: _____

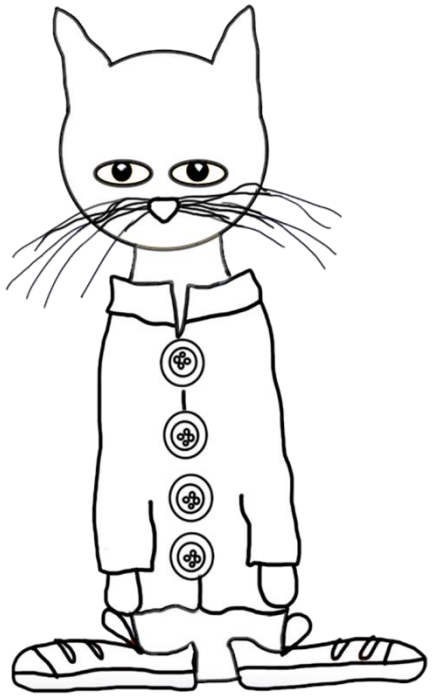

The cat had 4 buttons. 3 fell off. How many are left?

Use words, numbers and pictures to show the subtraction problem.

©www.thecurriculumcorner.com

Name:

The cat had 4 buttons. 4 fell off. How many are left?

Use words, numbers and pictures to show the subtraction problem.

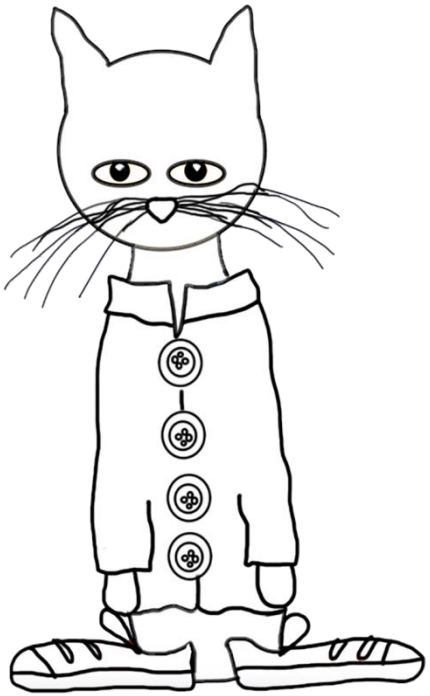

©www.thecurriculumcorner.com

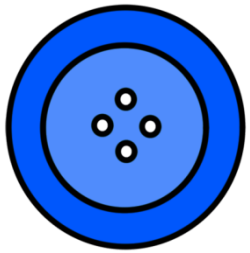

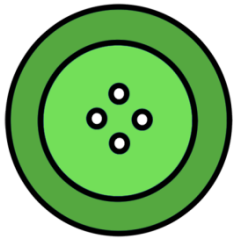

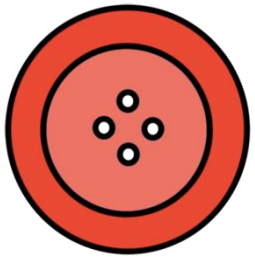

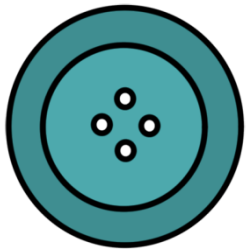

©www.thecurriculumcorner.com

4 - 4

4 - 3

4 - 2

4 - 1

©www.thecurriculumcorner.com

Name:

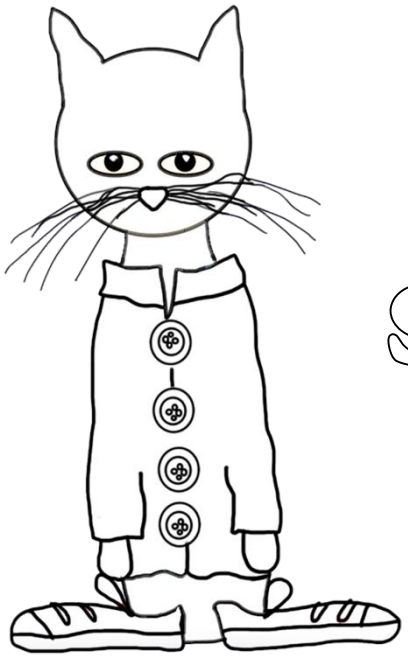

My Groovy Subtraction Book

©www.thecurriculumcorner.com

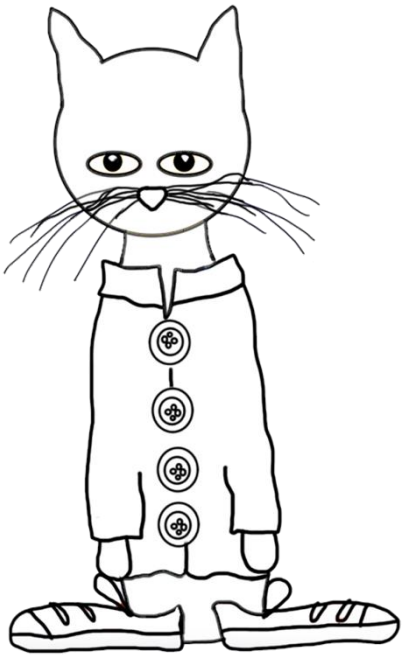

Pete the Cat
had 4 buttons
he lost 1.

write a subtraction sentence

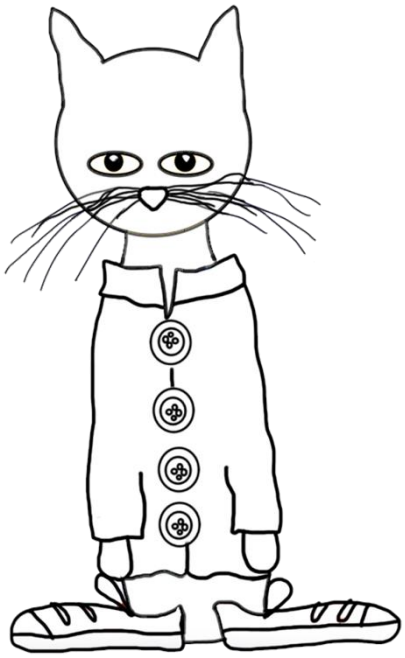

Pete the Cat
had 4 buttons
he lost 2.

write a subtraction sentence

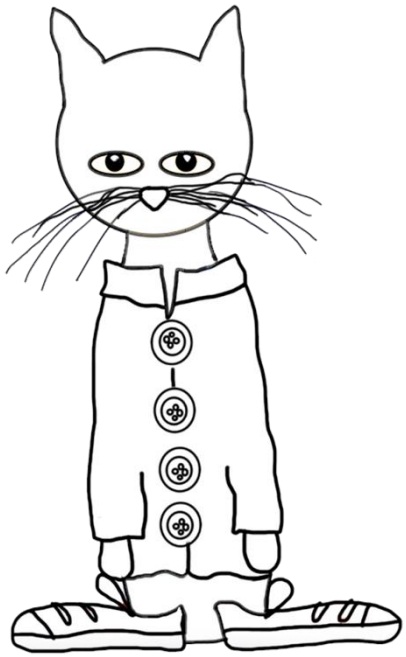

Pete the Cat
had 4 buttons
he lost 3.

write a subtraction sentence

©www.thecurriculumcorner.com

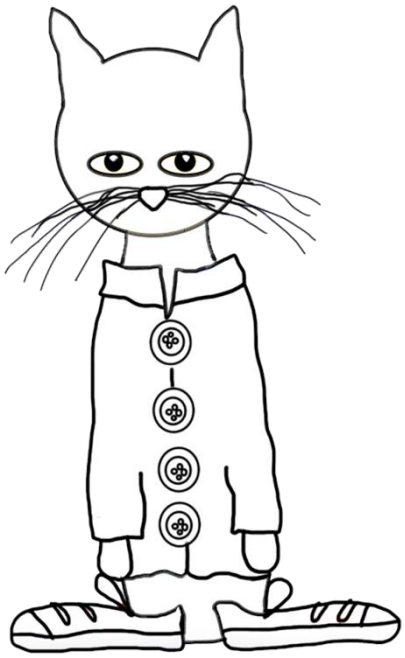

Pete the Cat
had 4 buttons
he lost 4.

write a subtraction sentence

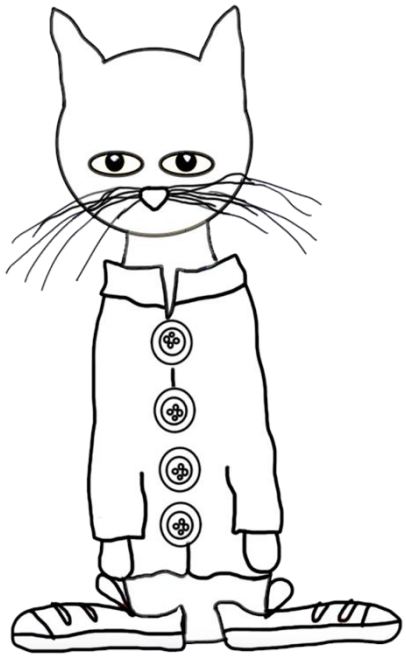

Pete the Cat
had ___ buttons
he lost ___.

write a subtraction sentence

©www.thecurriculumcorner.com